Determina el área con bloques

Nombre:

Encuentra el área de cada sección sombreada. Cada bloque tiene 1 unidad cuadrada (u^2)

1)

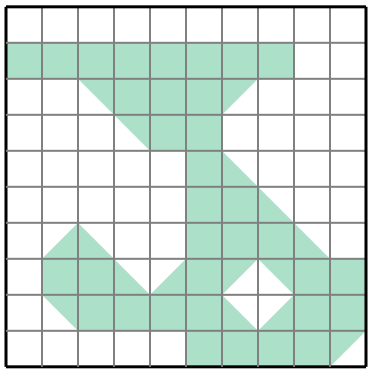

2)

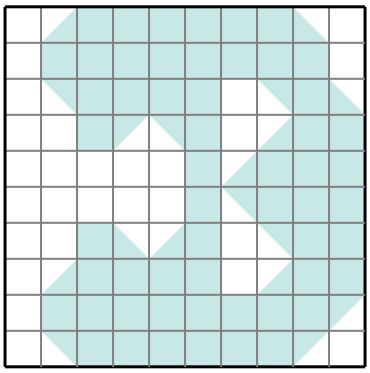

3)

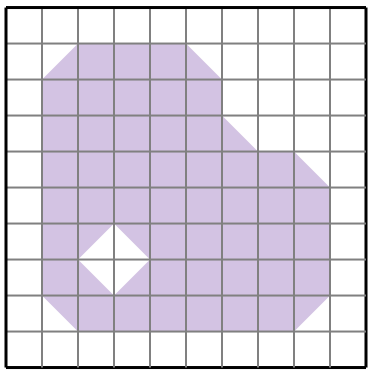

4)

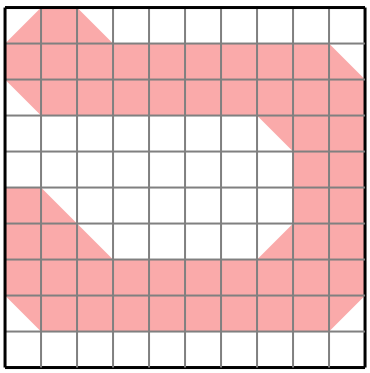

5)

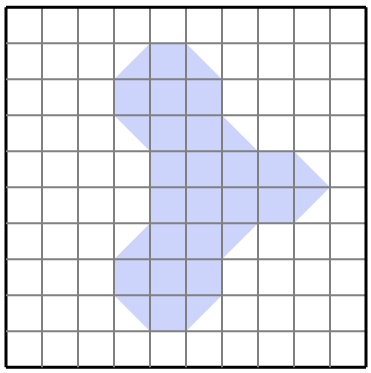

6)

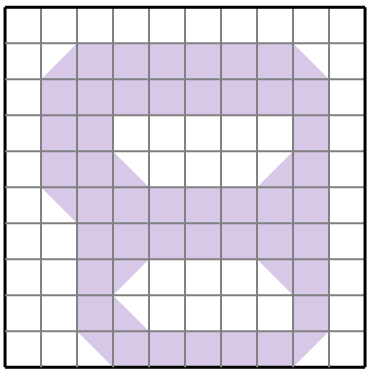

7)

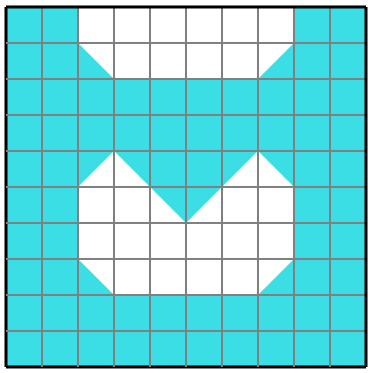

8)

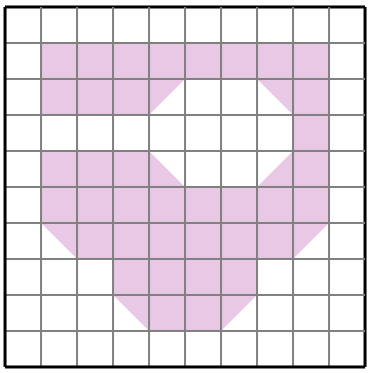

Respuestas

1. _____
2. _____
3. _____
4. _____
5. _____
6. _____
7. _____
8. _____

1-8	88	75	63	50	38	25	13	0

Determina el área con bloques

Nombre: **Clave De Respuestas**

Encuentra el área de cada sección sombreada. Cada bloque tiene 1 unidad cuadrada (u^2)

1)

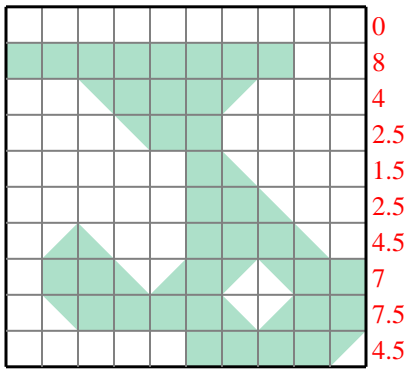

0
8
4
2.5
1.5
2.5
4.5
7
7.5
4.5

2)

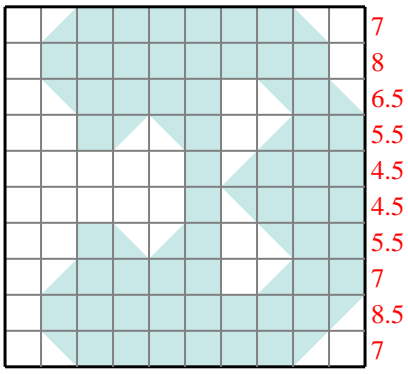

7
8
6.5
5.5
4.5
4.5
5.5
7
8.5
7

3)

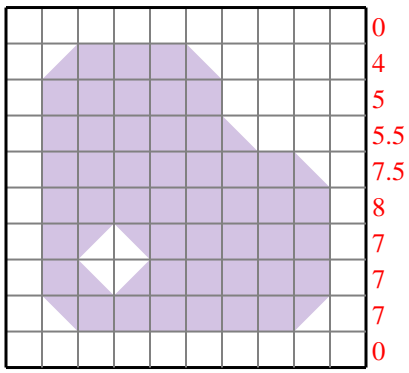

0
4
5
5.5
7.5
8
7
7
7
0

4)

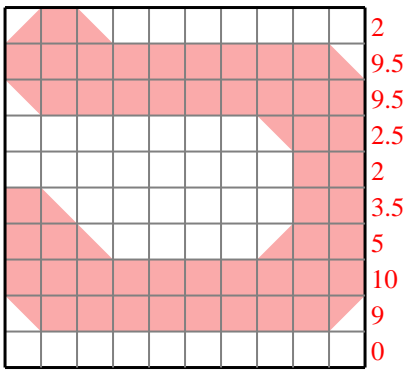

2
9.5
9.5
2.5
2
3.5
5
10
9
0

5)

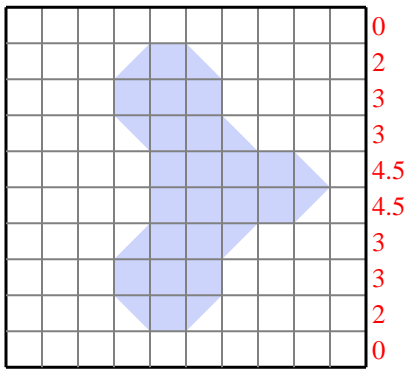

0
2
3
3
4.5
4.5
3
3
2
0

6)

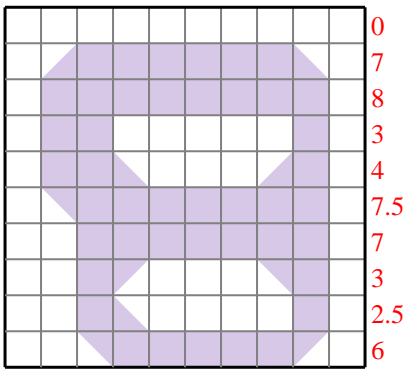

0
7
8
3
4
7.5
7
3
2.5
6

7)

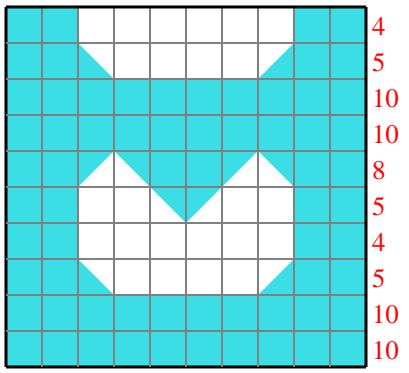

4
5
10
10
8
5
4
5
10
10

8)

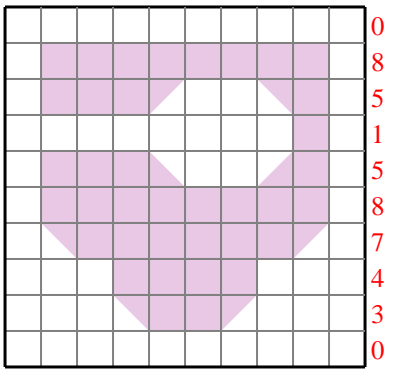

0
8
5
1
5
8
7
4
3
0

Respuestas

1. **42 u^2**
2. **64 u^2**
3. **51 u^2**
4. **53 u^2**
5. **25 u^2**
6. **48 u^2**
7. **71 u^2**
8. **41 u^2**

1-8	88	75	63	50	38	25	13	0