Determina el área con bloques

Nombre:

Encuentra el área de cada sección sombreada. Cada bloque tiene 1 unidad cuadrada (u^2)

1)

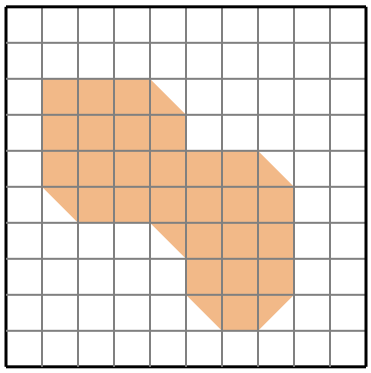

2)

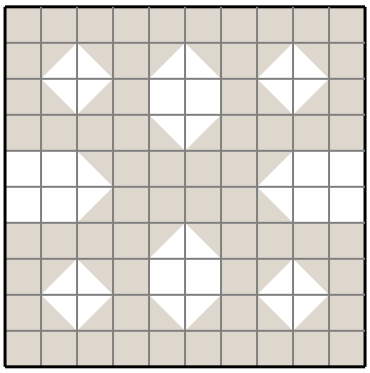

3)

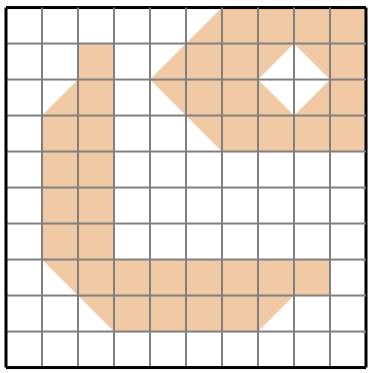

4)

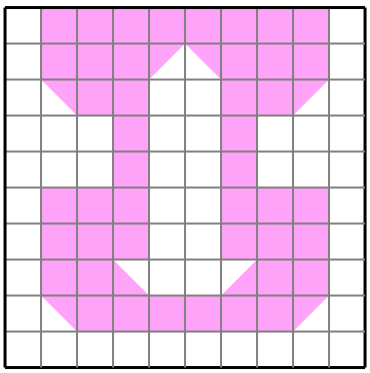

5)

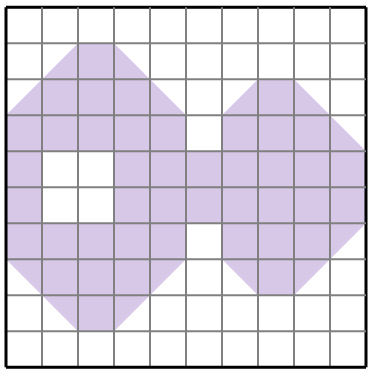

6)

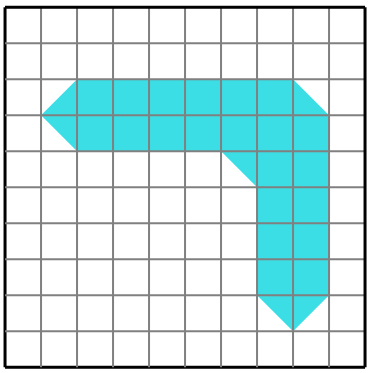

7)

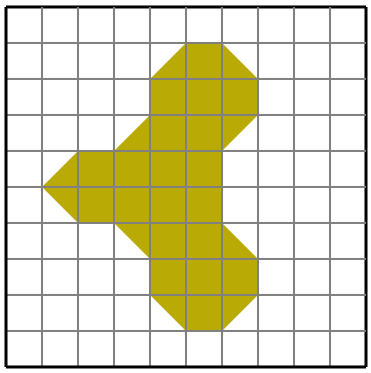

8)

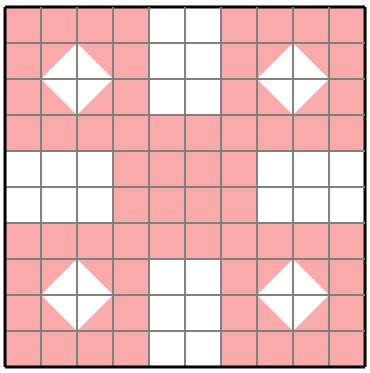

Respuestas

1. _____
2. _____
3. _____
4. _____
5. _____
6. _____
7. _____
8. _____

1-8	88	75	63	50	38	25	13	0

Determina el área con bloques

Nombre: **Clave De Respuestas**

Encuentra el área de cada sección sombreada. Cada bloque tiene 1 unidad cuadrada (u^2)

1)

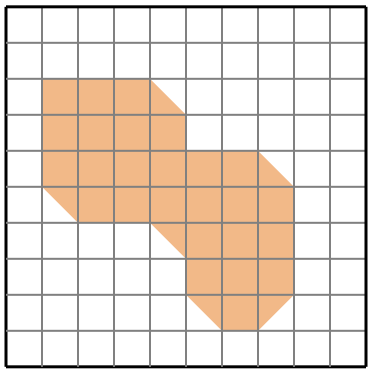

0
0
3.5
4
6.5
6.5
3.5
3
2
0

2)

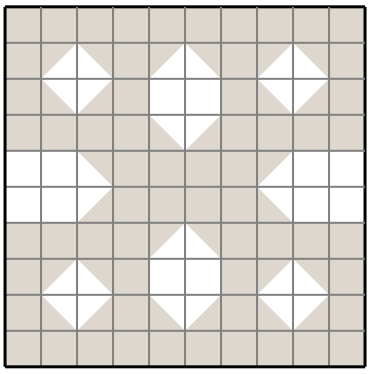

10
7
6
9
5
5
9
6
7
10

3)

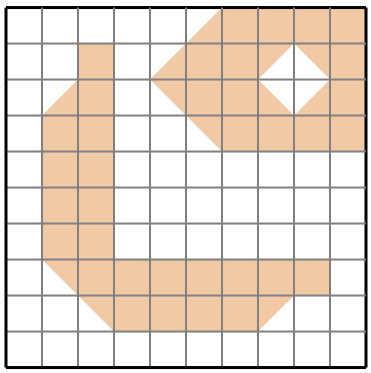

4.5
5.5
6
6.5
2
2
2
7.5
5
0

4)

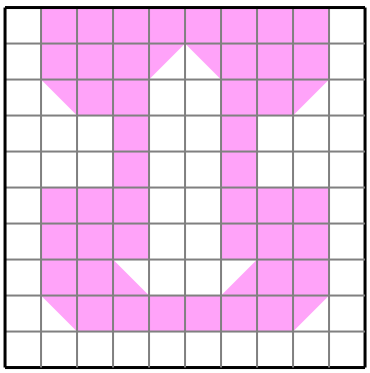

8
7
5
2
2
6
6
5
7
0

5)

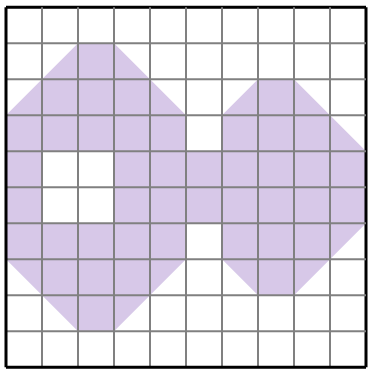

0
2
6
8.5
8
8
8.5
6
2
0

6)

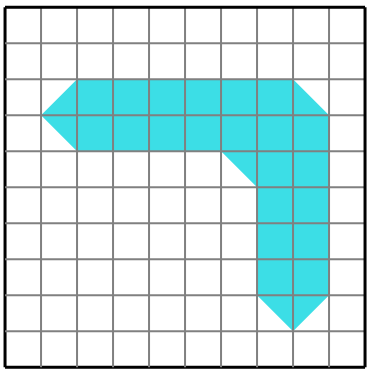

0
0
7
7.5
2.5
2
2
2
1
0

7)

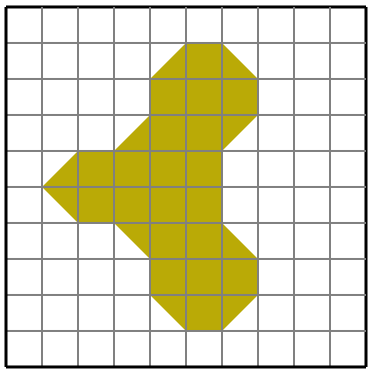

0
2
3
3
4.5
4.5
3
3
2
0

8)

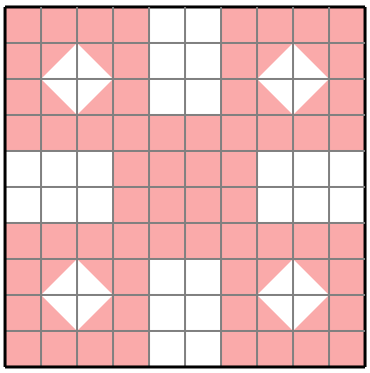

8
6
6
10
4
4
10
6
6
8

Respuestas

1. **29 u^2**
2. **74 u^2**
3. **41 u^2**
4. **48 u^2**
5. **49 u^2**
6. **24 u^2**
7. **25 u^2**
8. **68 u^2**

1-8	88	75	63	50	38	25	13	0