Contar formas

Nombre:

Cuente el número de formas que se muestran.

1)

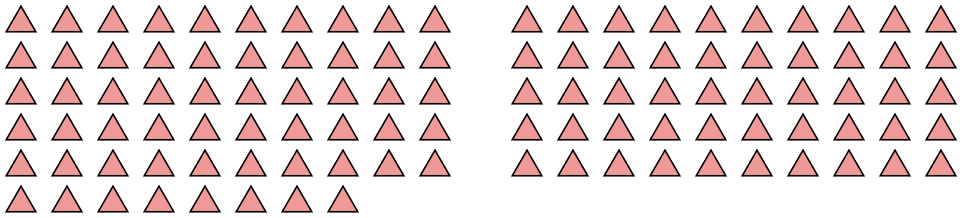

2)

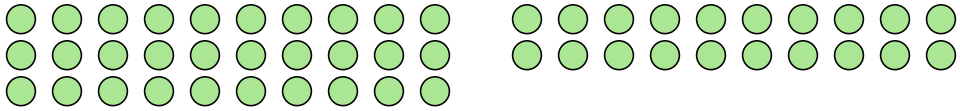

3)

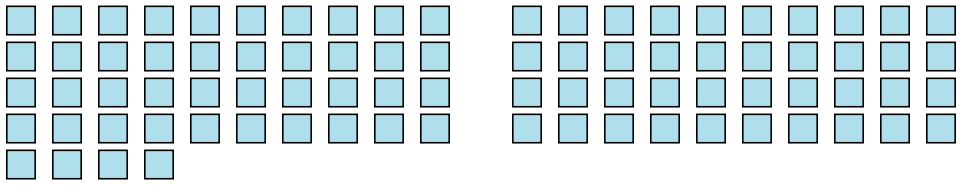

4)

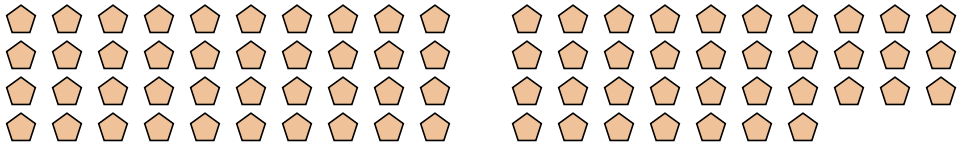

5)

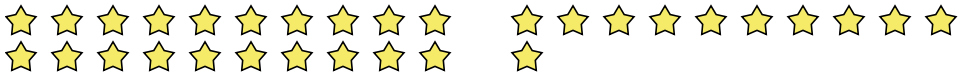

Respuestas

1. _____
2. _____
3. _____
4. _____
5. _____

1-5	80	60	40	20	0

Nombre: **Clave De Respuestas**

Cuente el número de formas que se muestran.

1) 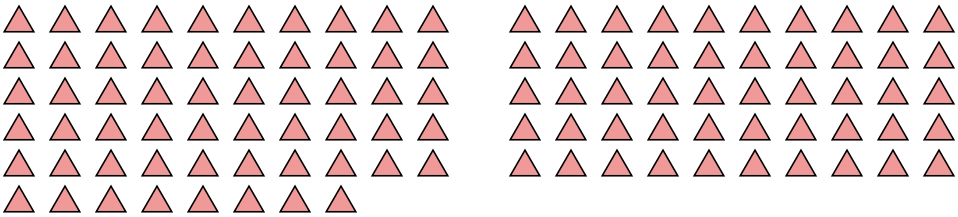

2) 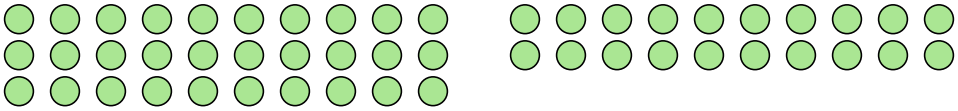

3) 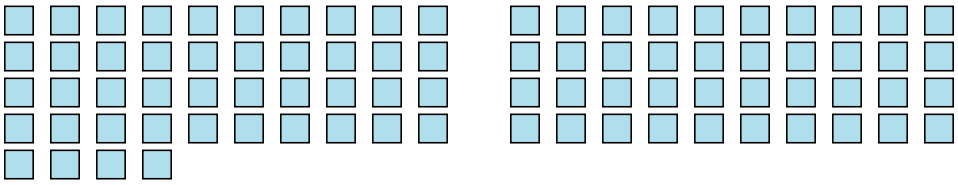

4) 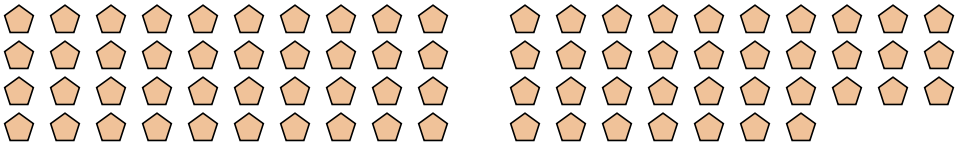

5) 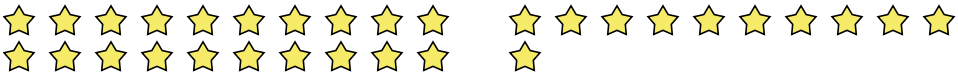

Respuestas

1. **108**
2. **50**
3. **84**
4. **77**
5. **31**

1-5	80	60	40	20	0