Igualando la Suma

Nombre:

Exprese el problema visual como una ecuación con respuesta.

1) 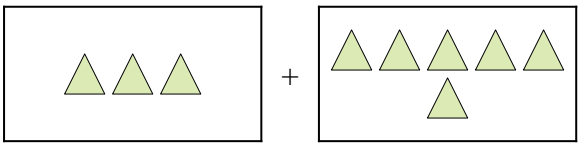

2) 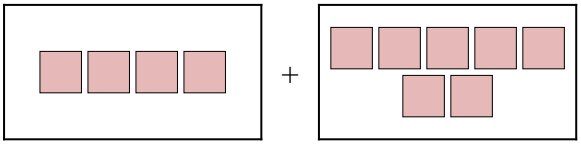

3) 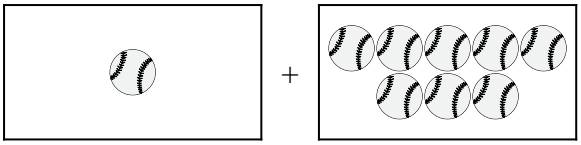

4) 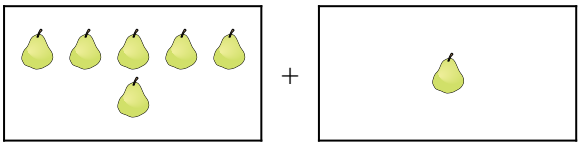

5) 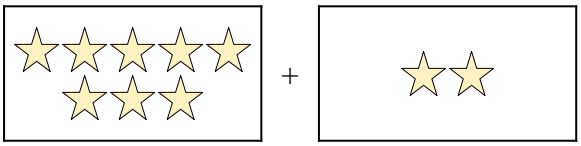

6) 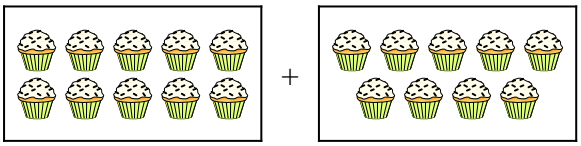

7) 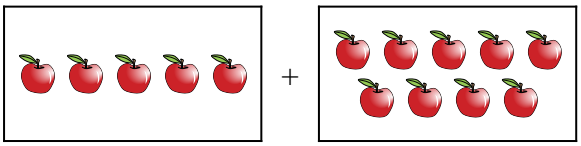

8) 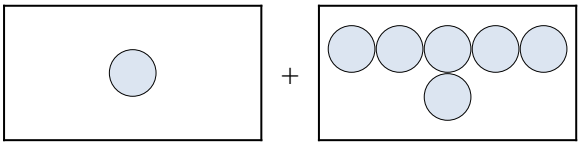

9) 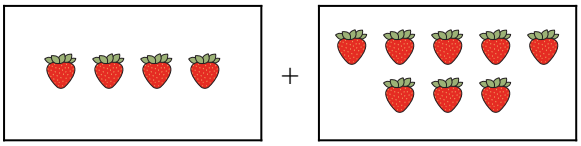

10) 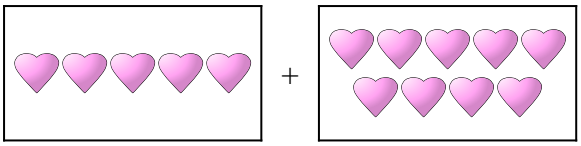

Respuestas

1. _____
2. _____
3. _____
4. _____
5. _____
6. _____
7. _____
8. _____
9. _____
10. _____

1-10	90	80	70	60	50	40	30	20	10	0

Igualando la Suma

Nombre: **Clave De Respuestas**

Exprese el problema visual como una ecuación con respuesta.

1) 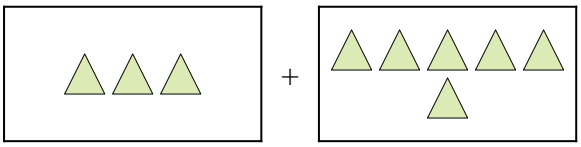

2) 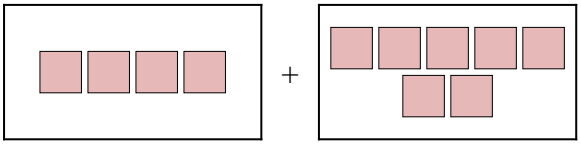

3) 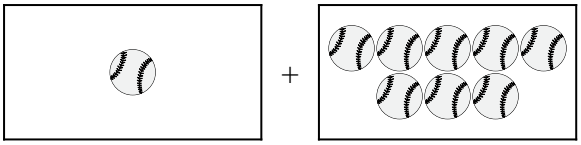

4) 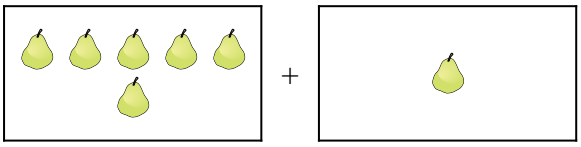

5) 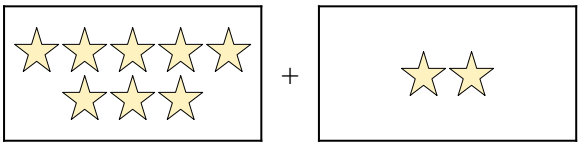

6) 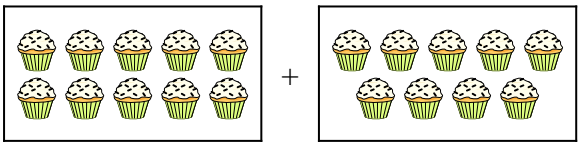

7) 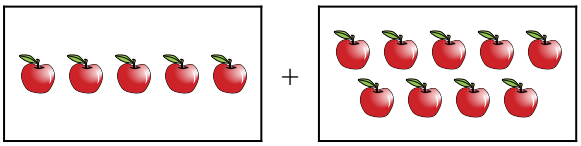

8) 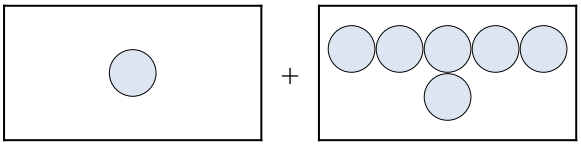

9) 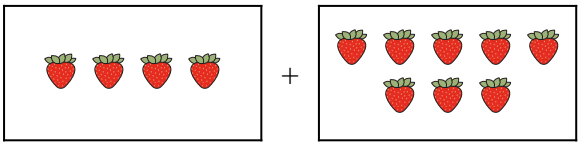

10) 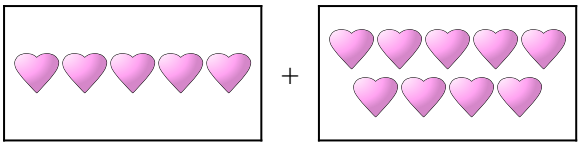

Respuestas

1. **3 + 6 = 9**
2. **4 + 7 = 11**
3. **1 + 8 = 9**
4. **6 + 1 = 7**
5. **8 + 2 = 10**
6. **10 + 9 = 19**
7. **5 + 9 = 14**
8. **1 + 6 = 7**
9. **4 + 8 = 12**
10. **5 + 9 = 14**

1-10	90	80	70	60	50	40	30	20	10	0