Igualando la Suma

Nombre:

Exprese el problema visual como una ecuación con respuesta.

1)

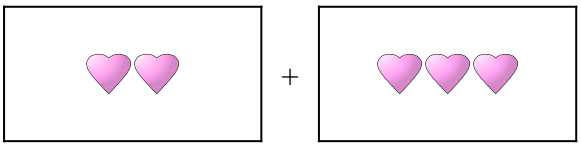

2)

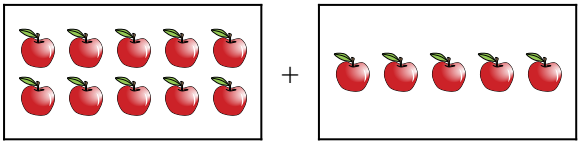

3)

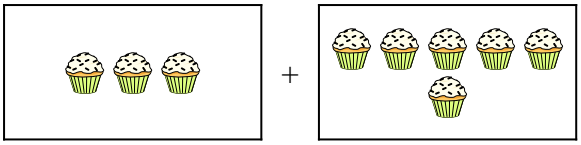

4)

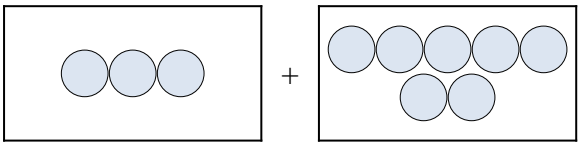

5)

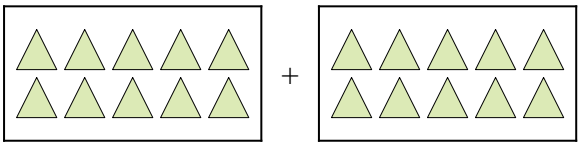

6)

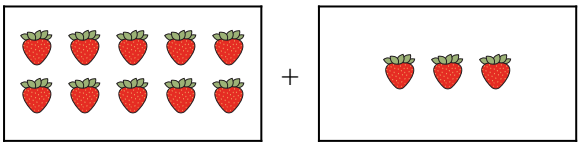

7)

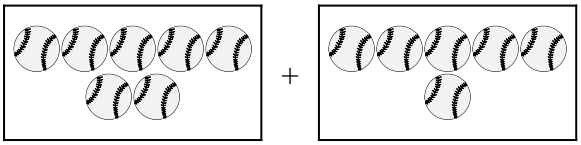

8)

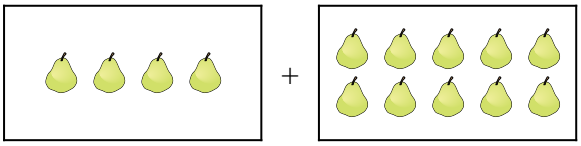

9)

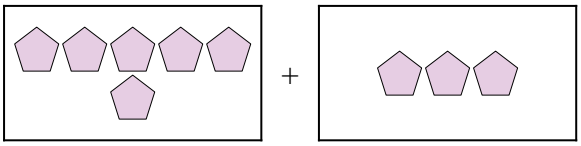

10)

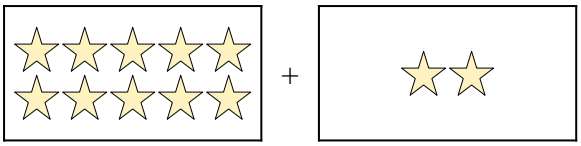

Respuestas

1. _____
2. _____
3. _____
4. _____
5. _____
6. _____
7. _____
8. _____
9. _____
10. _____

1-10	90	80	70	60	50	40	30	20	10	0

Igualando la Suma

Nombre: **Clave De Respuestas**

Exprese el problema visual como una ecuación con respuesta.

1)

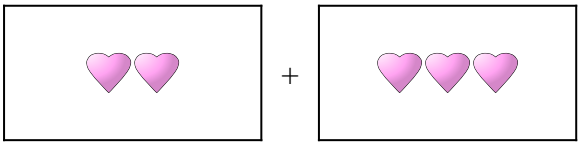

2)

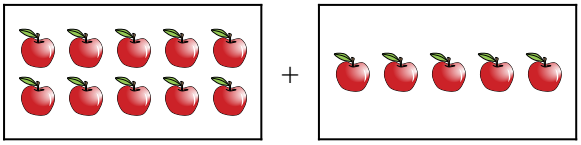

3)

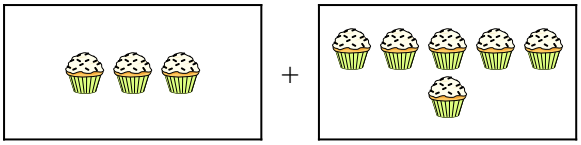

4)

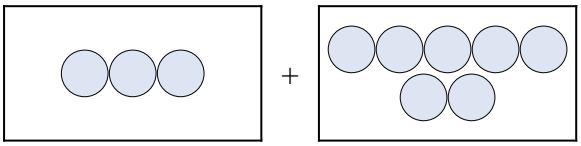

5)

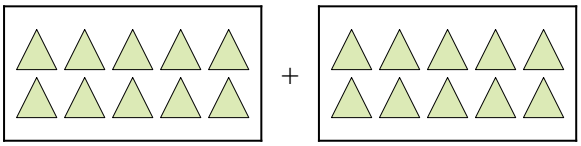

6)

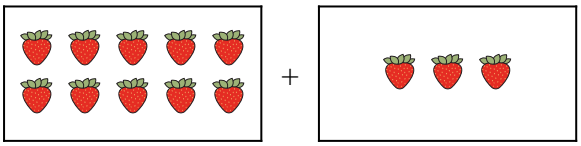

7)

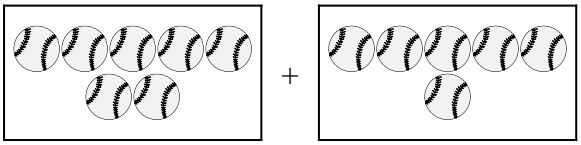

8)

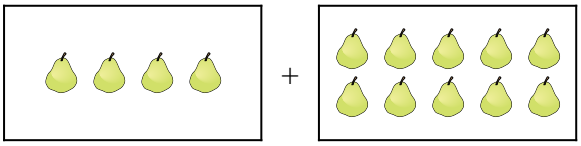

9)

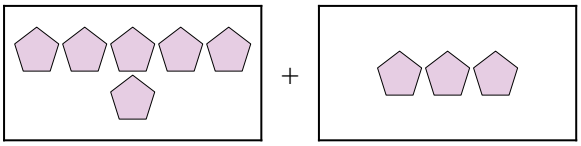

10)

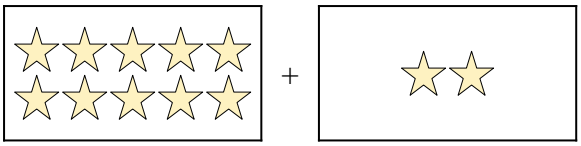

Respuestas

1. **2 + 3 = 5**
2. **10 + 5 = 15**
3. **3 + 6 = 9**
4. **3 + 7 = 10**
5. **10 + 10 = 20**
6. **10 + 3 = 13**
7. **7 + 6 = 13**
8. **4 + 10 = 14**
9. **6 + 3 = 9**
10. **10 + 2 = 12**

1-10	90	80	70	60	50	40	30	20	10	0