Expresar fracciones numéricamente

Nombre:

Escribe la cantidad sombreada como una fracción.

Ej)

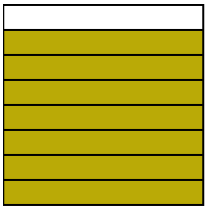

1)

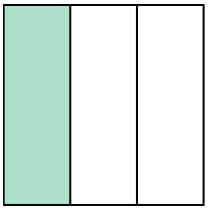

2)

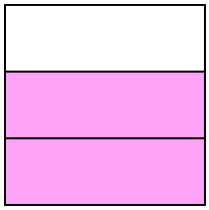

3)

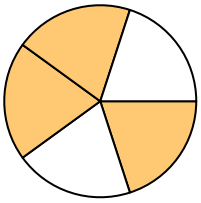

4)

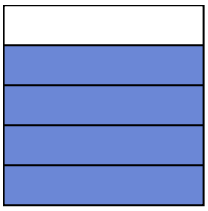

5)

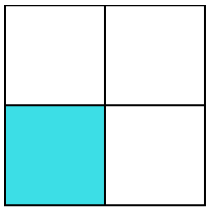

6)

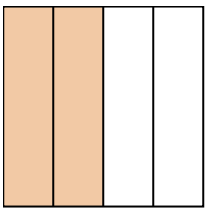

7)

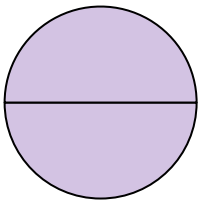

8)

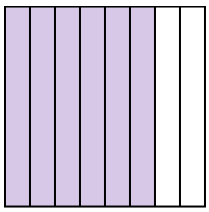

9)

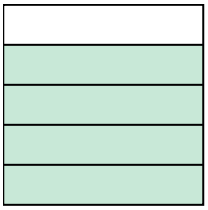

10)

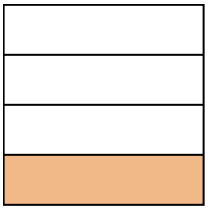

11)

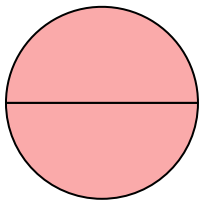

12)

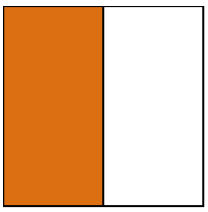

13)

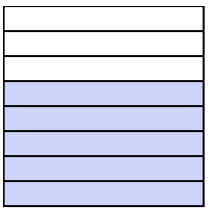

14)

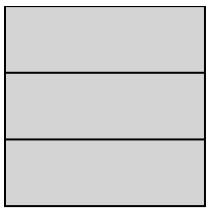

Respuestas

Ej. $^{7}/_{8}$

1. _____
2. _____
3. _____
4. _____
5. _____
6. _____
7. _____
8. _____
9. _____
10. _____
11. _____
12. _____
13. _____
14. _____

1-10	93	86	79	71	64	57	50	43	36	29
11-14	21	14	7	0						

Escribe la cantidad sombreada como una fracción.

Ej)
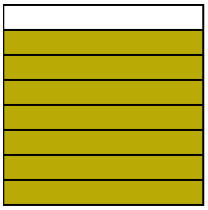

1)
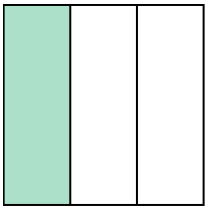

2)
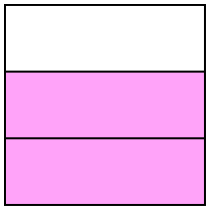

3)
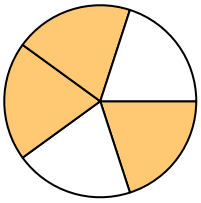

4)
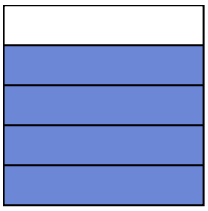

5)
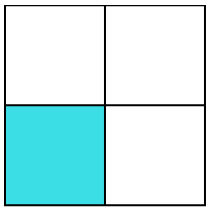

6)
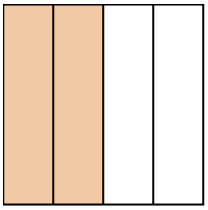

7)
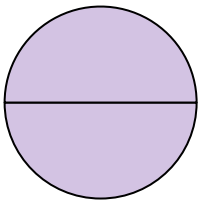

8)
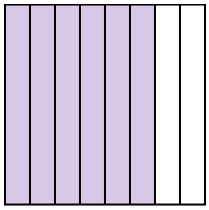

9)
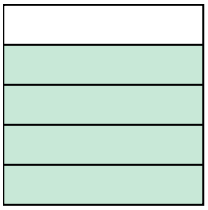

10)
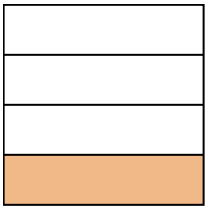

11)
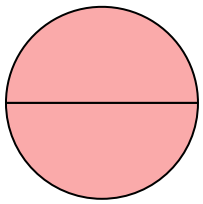

12)
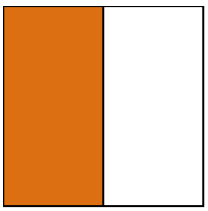

13)
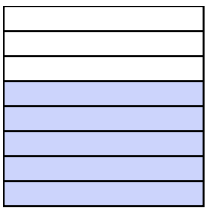

14)
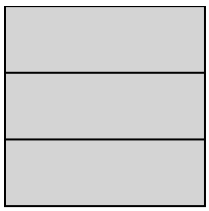

Respuestas

Ej.	$^{7}/_{8}$
1.	$^{1}/_{3}$
2.	$^{2}/_{3}$
3.	$^{3}/_{5}$
4.	$^{4}/_{5}$
5.	$^{1}/_{4}$
6.	$^{2}/_{4}$
7.	$^{2}/_{2}$
8.	$^{6}/_{8}$
9.	$^{4}/_{5}$
10.	$^{1}/_{4}$
11.	$^{2}/_{2}$
12.	$^{1}/_{2}$
13.	$^{5}/_{8}$
14.	$^{3}/_{3}$

1-10	93	86	79	71	64	57	50	43	36	29
11-14	21	14	7	0						