Expresar fracciones en forma escrita

Nombre:

Escriba la cantidad sombreada en forma escrita.

Ej)

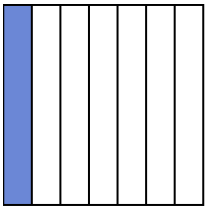

1)

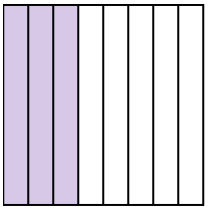

2)

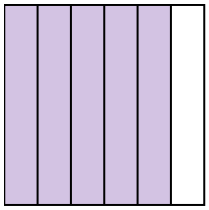

3)

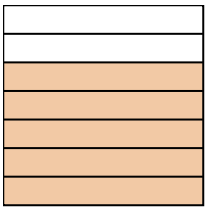

4)

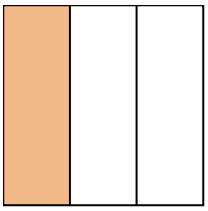

5)

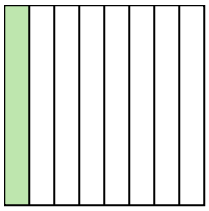

6)

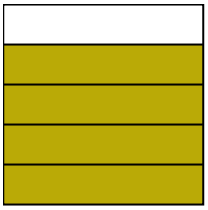

7)

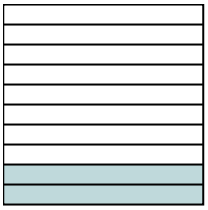

8)

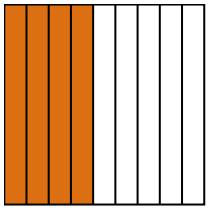

9)

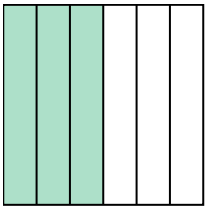

10)

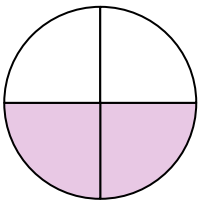

11)

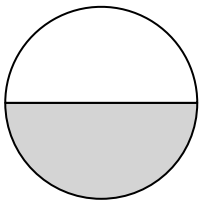

12)

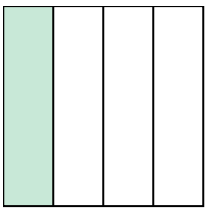

13)

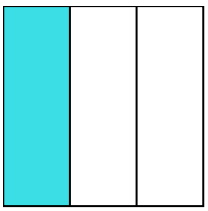

14)

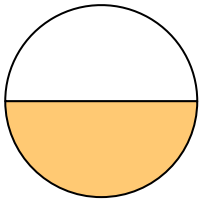

Respuestas

Ej. un septimo

1. _____
2. _____
3. _____
4. _____
5. _____
6. _____
7. _____
8. _____
9. _____
10. _____
11. _____
12. _____
13. _____
14. _____

1-10	93	86	79	71	64	57	50	43	36	29
11-14	21	14	7	0						

Expresar fracciones en forma escrita

Nombre: **Clave De Respuestas**

Escriba la cantidad sombreada en forma escrita.

Ej)

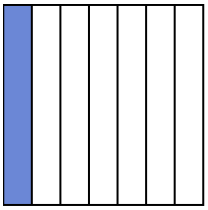

1)

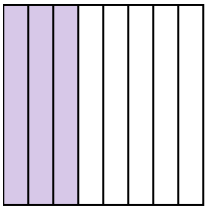

2)

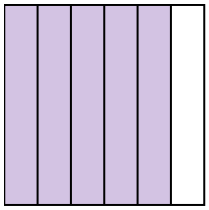

3)

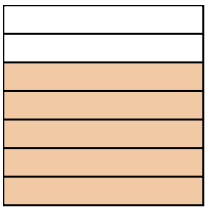

4)

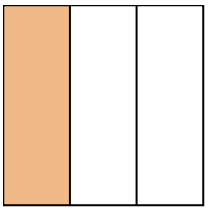

5)

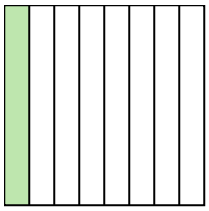

6)

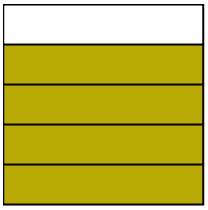

7)

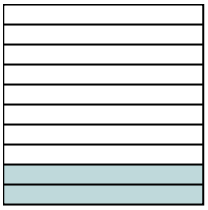

8)

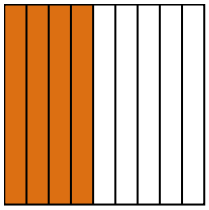

9)

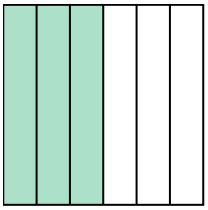

10)

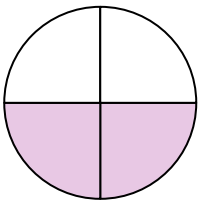

11)

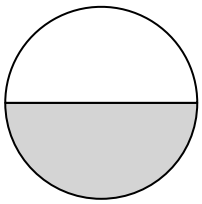

12)

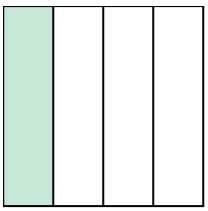

13)

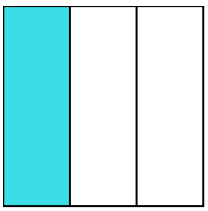

14)

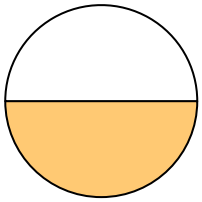

Respuestas

Ej. **un septimo**

1. **tres octavos**
2. **cinco sextos**
3. **cinco séptimos**
4. **un tercio**
5. **uno ocho**
6. **cuatro quintos**
7. **dos décimas**
8. **cuatro novenos**
9. **tres sextos**
10. **dos cuartos**
11. **una mitad**
12. **un cuarto**
13. **un tercio**
14. **una mitad**

1-10	93	86	79	71	64	57	50	43	36	29
11-14	21	14	7	0						