Dividiendo con una recta numérica Nombre:

Usa la recta numérica para resolver cada problema. El primero ya está marcado como ejemplo.

1)

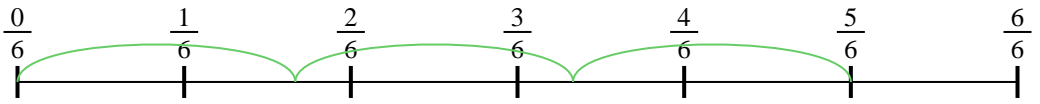

$\frac{5}{6} \div 3$

2)

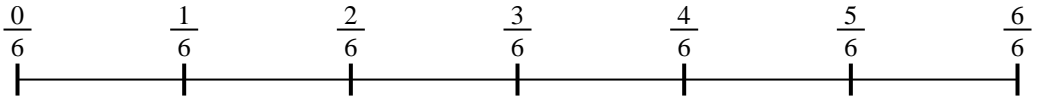

$\frac{5}{6} \div 6$

3)

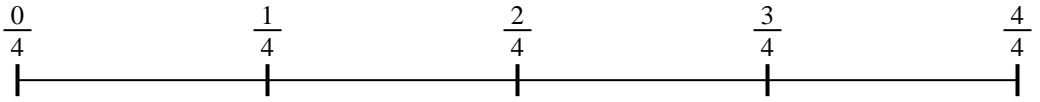

$\frac{3}{4} \div 5$

4)

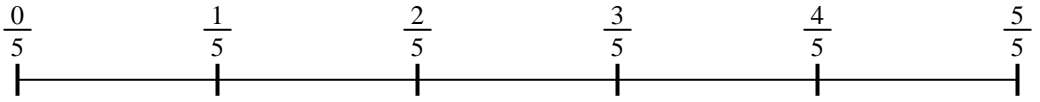

$\frac{4}{5} \div 2$

5)

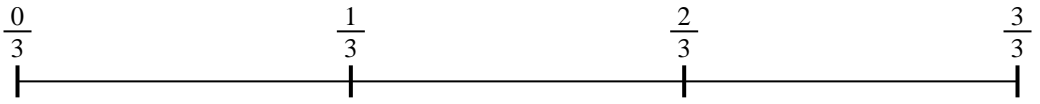

$\frac{2}{3} \div 5$

6)

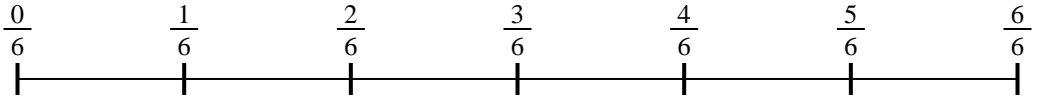

$\frac{5}{6} \div 5$

7)

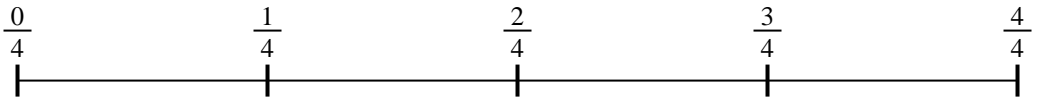

$\frac{3}{4} \div 3$

8)

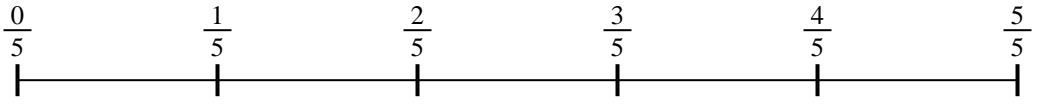

$\frac{3}{5} \div 4$

9)

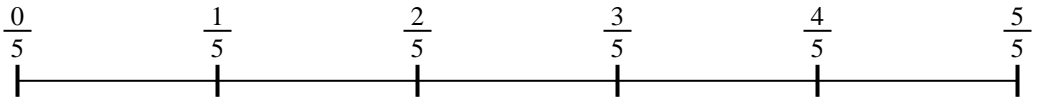

$\frac{4}{5} \div 3$

Respuestas

1. _____
2. _____
3. _____
4. _____
5. _____
6. _____
7. _____
8. _____
9. _____

1-9	89	78	67	56	44	33	22	11	0

Dividiendo con una recta numérica

Nombre: **Clave De Respuestas**

Usa la recta numérica para resolver cada problema. El primero ya está marcado como ejemplo.

1)

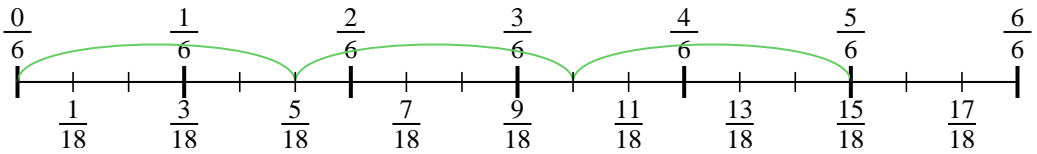

$\frac{5}{6} \div 3$

2)

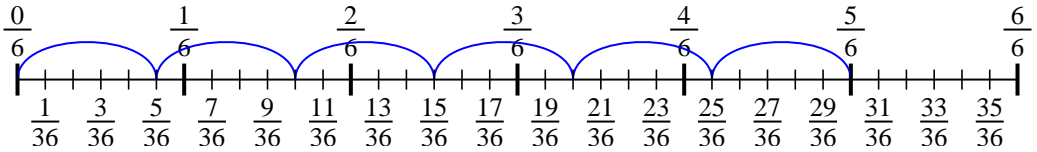

$\frac{5}{6} \div 6$

3)

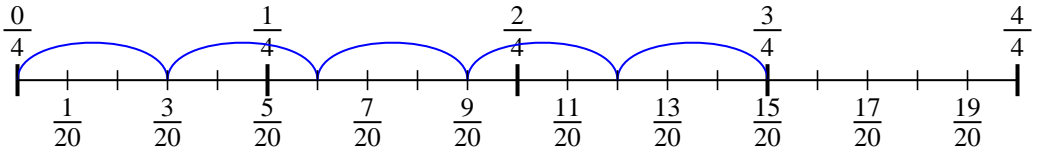

$\frac{3}{4} \div 5$

4)

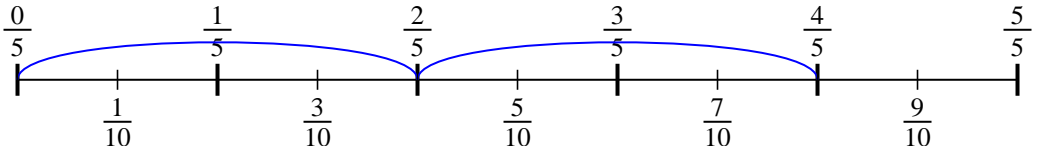

$\frac{4}{5} \div 2$

5)

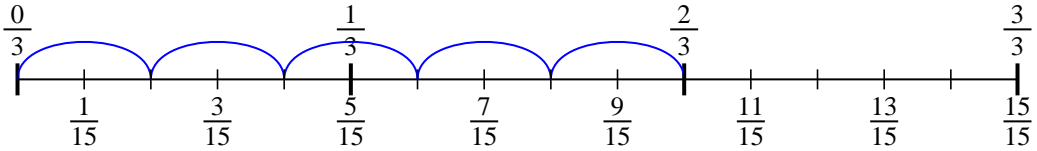

$\frac{2}{3} \div 5$

6)

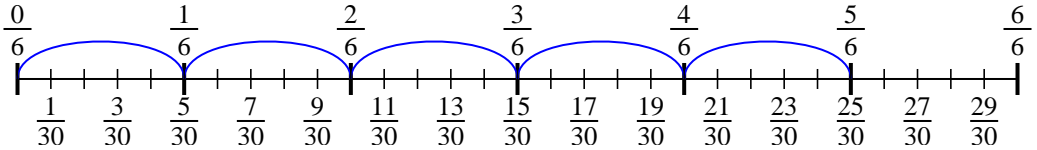

$\frac{5}{6} \div 5$

7)

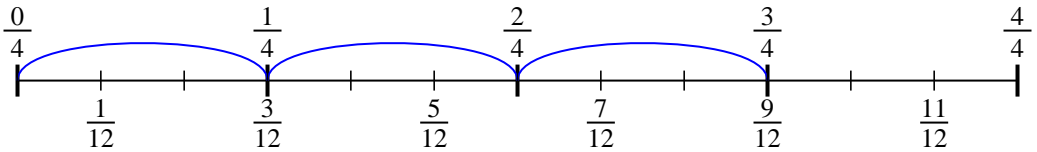

$\frac{3}{4} \div 3$

8)

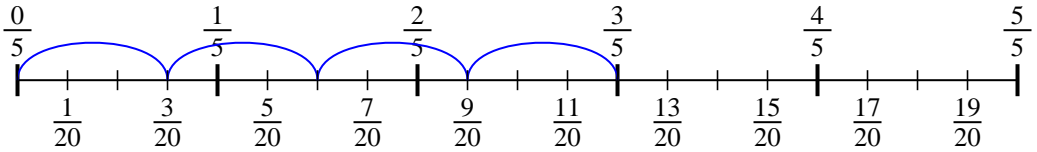

$\frac{3}{5} \div 4$

9)

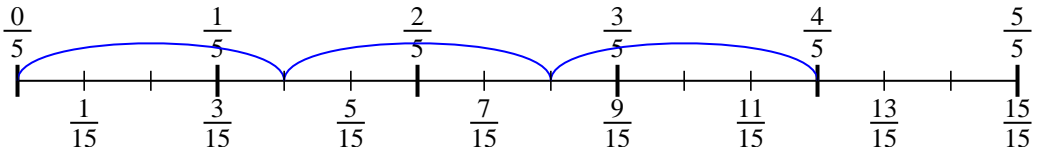

$\frac{4}{5} \div 3$

Respuestas

1. $\frac{5}{18}$
2. $\frac{5}{36}$
3. $\frac{3}{20}$
4. $\frac{4}{10}$
5. $\frac{2}{15}$
6. $\frac{5}{30}$
7. $\frac{3}{12}$
8. $\frac{3}{20}$
9. $\frac{4}{15}$

1-9	89	78	67	56	44	33	22	11	0

Dividiendo con una recta numérica Nombre:

Usa la recta numérica para resolver cada problema. El primero ya está marcado como ejemplo.

$^{3}/_{20}$	$^{4}/_{15}$	$^{4}/_{10}$	$^{5}/_{18}$
$^{5}/_{30}$	$^{3}/_{12}$	$^{5}/_{36}$	$^{3}/_{20}$
$^{2}/_{15}$			

Respuestas

1. _____
2. _____
3. _____
4. _____
5. _____
6. _____
7. _____
8. _____
9. _____

1)

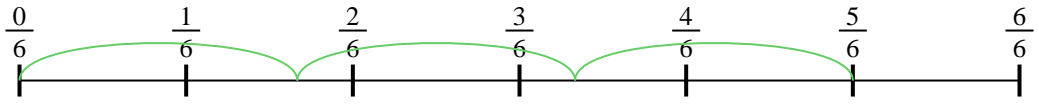

$^{5}/_{6} \div 3$

2)

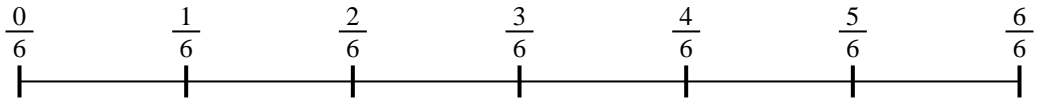

$^{5}/_{6} \div 6$

3)

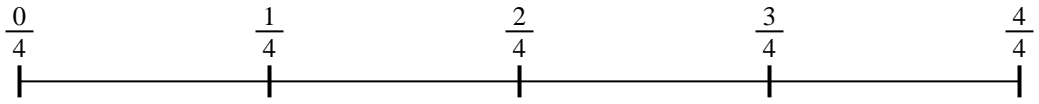

$^{3}/_{4} \div 5$

4)

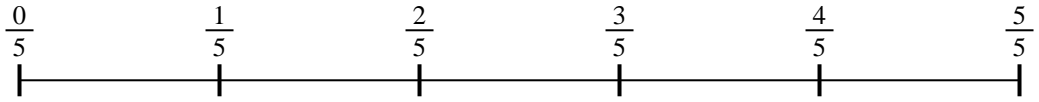

$^{4}/_{5} \div 2$

5)

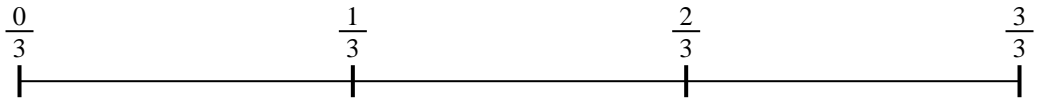

$^{2}/_{3} \div 5$

6)

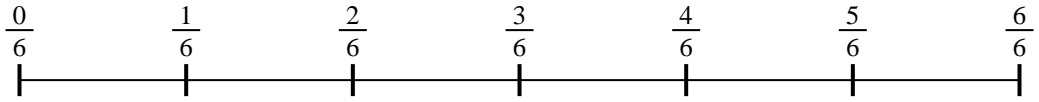

$^{5}/_{6} \div 5$

7)

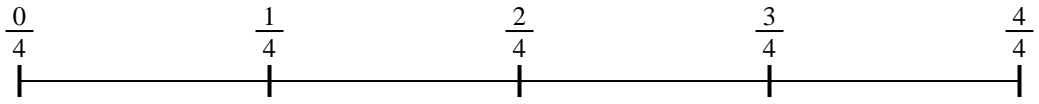

$^{3}/_{4} \div 3$

8)

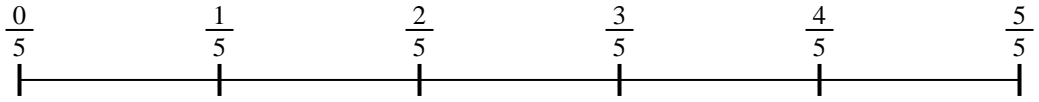

$^{3}/_{5} \div 4$

9)

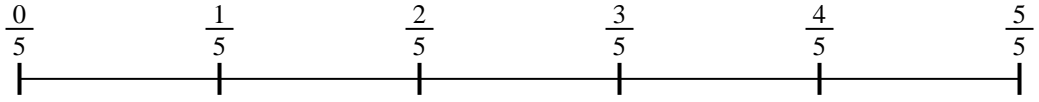

$^{4}/_{5} \div 3$

1-9	89	78	67	56	44	33	22	11	0