Dividiendo con una recta numérica Nombre:

Usa la recta numérica para resolver cada problema. El primero ya está marcado como ejemplo.

1)

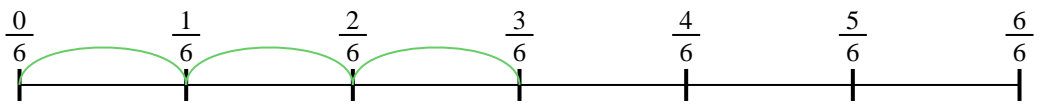

$\frac{3}{6} \div 3$

2)

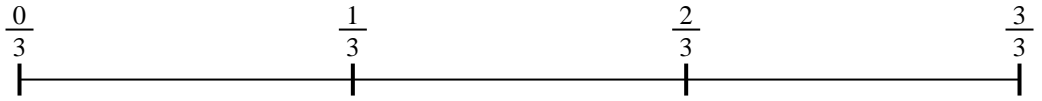

$\frac{2}{3} \div 6$

3)

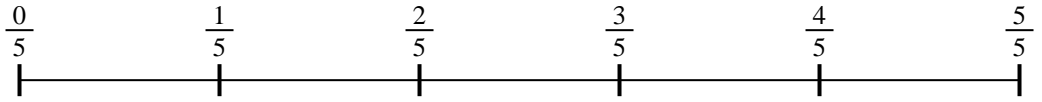

$\frac{4}{5} \div 6$

4)

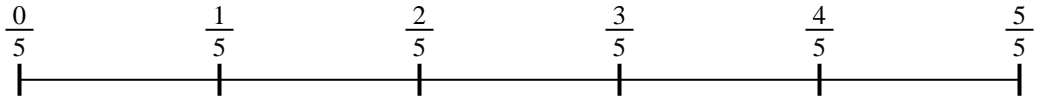

$\frac{2}{5} \div 2$

5)

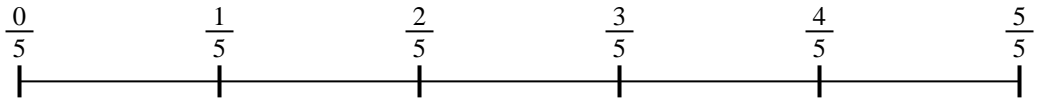

$\frac{3}{5} \div 5$

6)

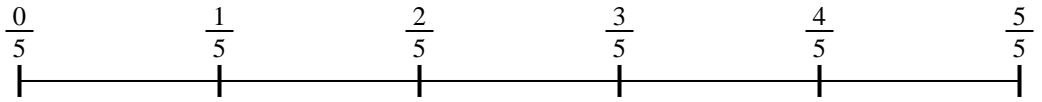

$\frac{4}{5} \div 4$

7)

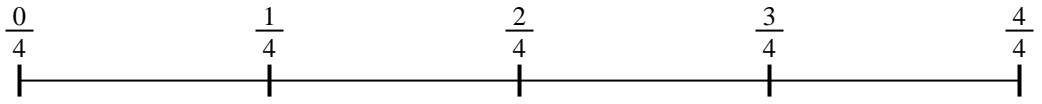

$\frac{2}{4} \div 5$

8)

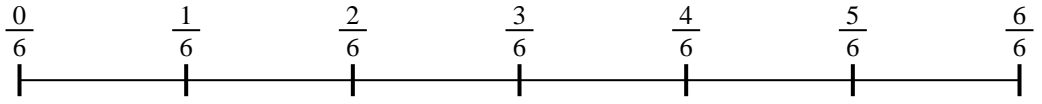

$\frac{3}{6} \div 4$

9)

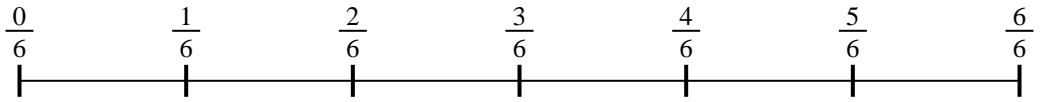

$\frac{3}{6} \div 6$

Respuestas

1. _____
2. _____
3. _____
4. _____
5. _____
6. _____
7. _____
8. _____
9. _____

1-9	89	78	67	56	44	33	22	11	0

Usa la recta numérica para resolver cada problema. El primero ya está marcado como ejemplo.

1)

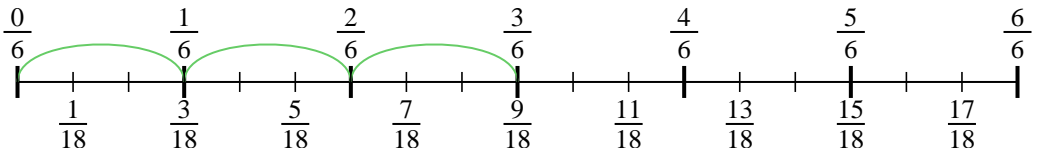

$\frac{3}{6} \div 3$

2)

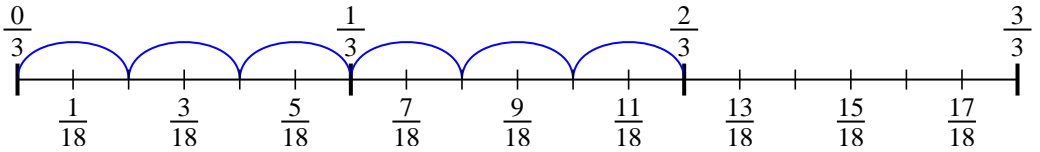

$\frac{2}{3} \div 6$

3)

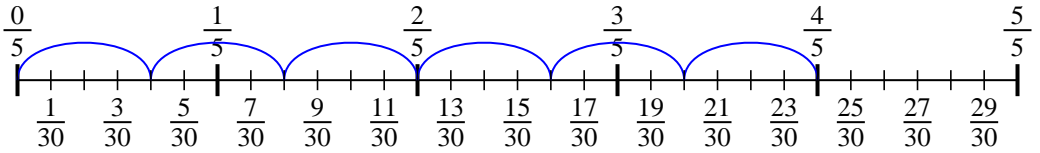

$\frac{4}{5} \div 6$

4)

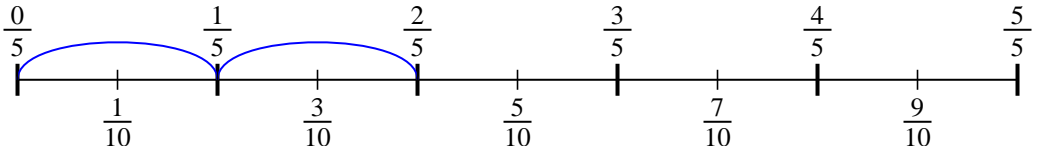

$\frac{2}{5} \div 2$

5)

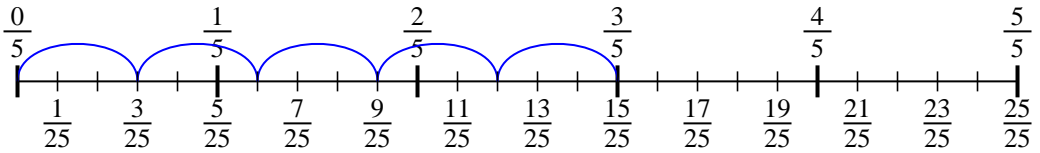

$\frac{3}{5} \div 5$

6)

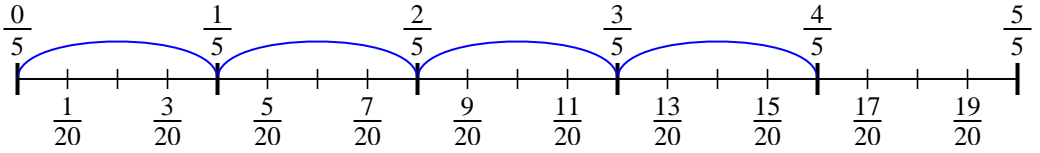

$\frac{4}{5} \div 4$

7)

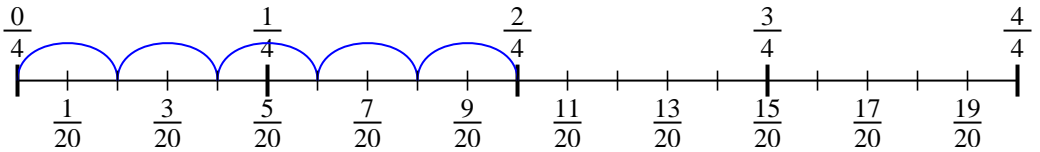

$\frac{2}{4} \div 5$

8)

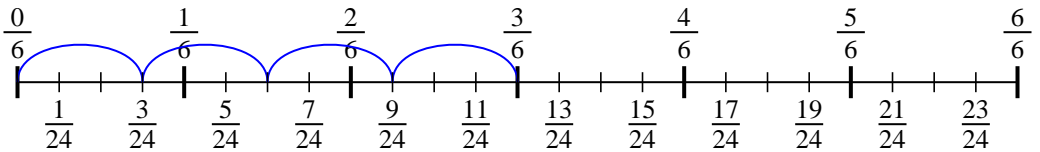

$\frac{3}{6} \div 4$

9)

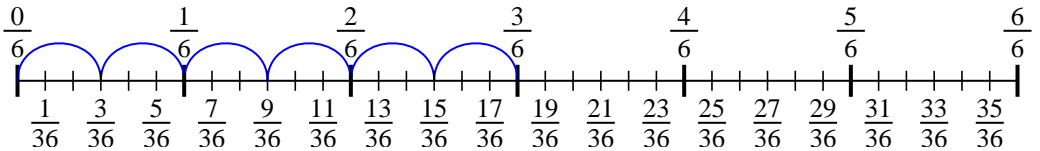

$\frac{3}{6} \div 6$

Respuestas

1. $\frac{3}{18}$
2. $\frac{2}{18}$
3. $\frac{4}{30}$
4. $\frac{2}{10}$
5. $\frac{3}{25}$
6. $\frac{4}{20}$
7. $\frac{2}{20}$
8. $\frac{3}{24}$
9. $\frac{3}{36}$

1-9	89	78	67	56	44	33	22	11	0

Dividiendo con una recta numérica Nombre:

Usa la recta numérica para resolver cada problema. El primero ya está marcado como ejemplo.

$^{3}/_{24}$	$^{2}/_{20}$	$^{4}/_{20}$	$^{2}/_{18}$
$^{2}/_{10}$	$^{3}/_{18}$	$^{4}/_{30}$	$^{3}/_{25}$
$^{3}/_{36}$			

1)

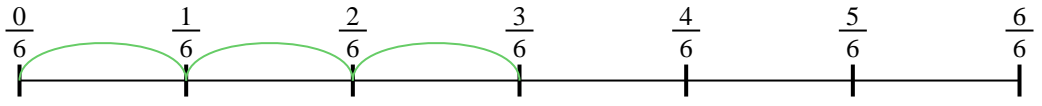

$^{3}/_{6} \div 3$

2)

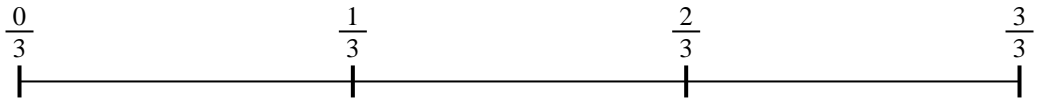

$^{2}/_{3} \div 6$

3)

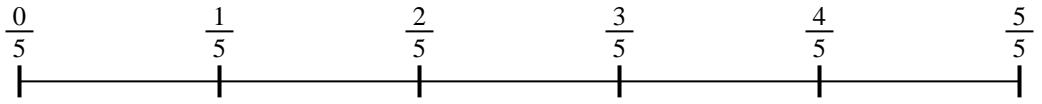

$^{4}/_{5} \div 6$

4)

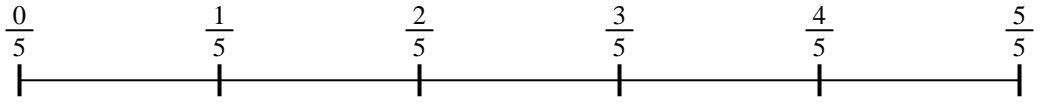

$^{2}/_{5} \div 2$

5)

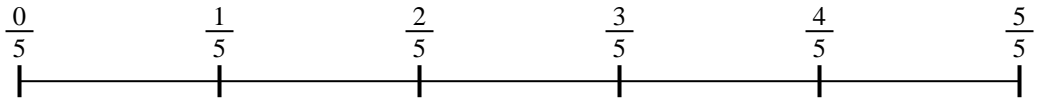

$^{3}/_{5} \div 5$

6)

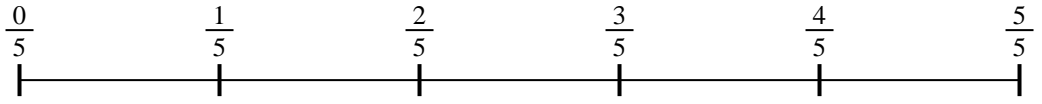

$^{4}/_{5} \div 4$

7)

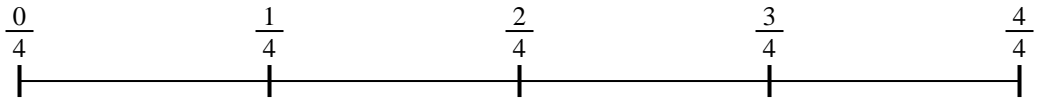

$^{2}/_{4} \div 5$

8)

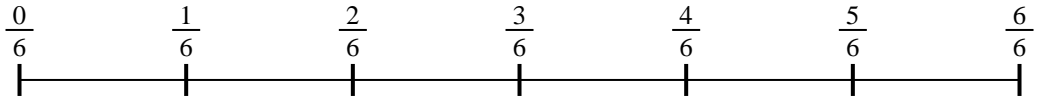

$^{3}/_{6} \div 4$

9)

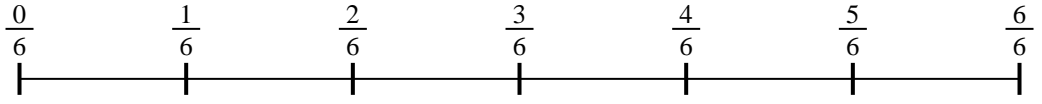

$^{3}/_{6} \div 6$

Respuestas

1. _____
2. _____
3. _____
4. _____
5. _____
6. _____
7. _____
8. _____
9. _____

1-9	89	78	67	56	44	33	22	11	0