Dividiendo Fracciones en una Recta Numérica Nombre:

Usa la línea numérica para resolver cada problema. El primero ya está hecho como ejemplo

1)

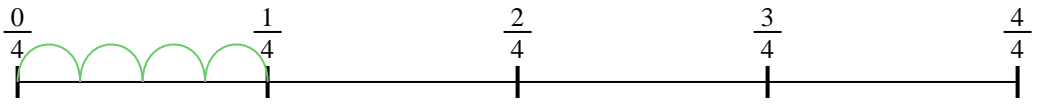

$\frac{1}{4} \div 4$

2)

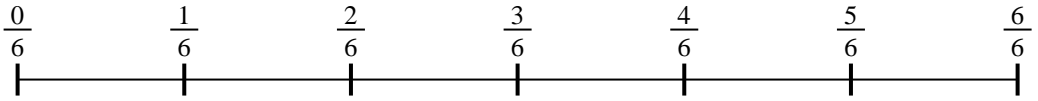

$\frac{1}{6} \div 3$

3)

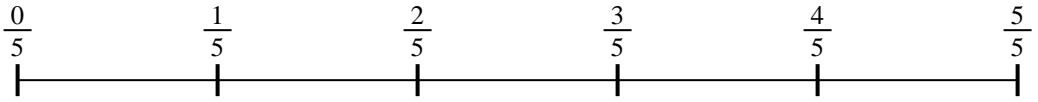

$\frac{1}{5} \div 4$

4)

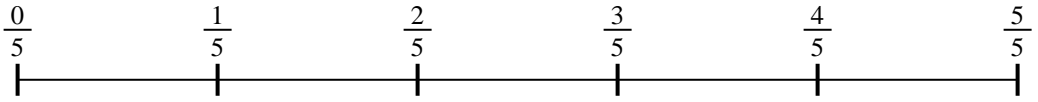

$\frac{1}{5} \div 6$

5)

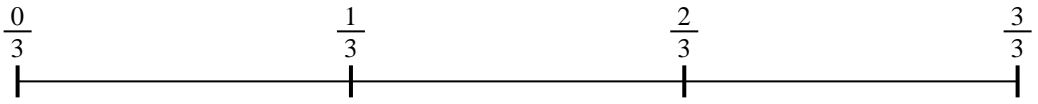

$\frac{1}{3} \div 3$

6)

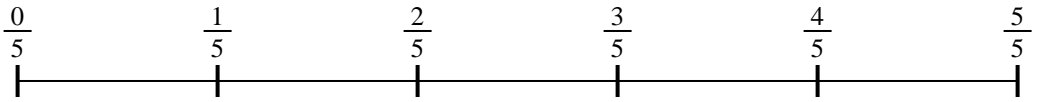

$\frac{1}{5} \div 5$

7)

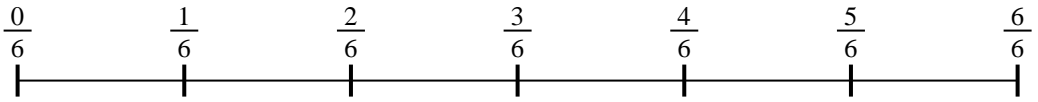

$\frac{1}{6} \div 4$

8)

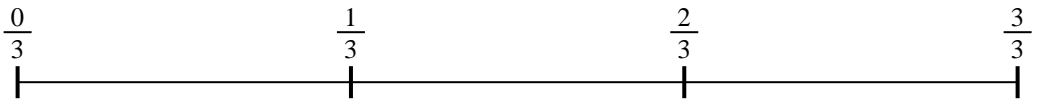

$\frac{1}{3} \div 5$

9)

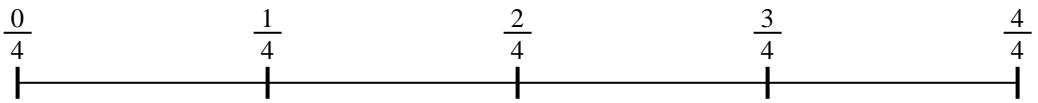

$\frac{1}{4} \div 6$

Respuestas

1. _____
2. _____
3. _____
4. _____
5. _____
6. _____
7. _____
8. _____
9. _____

1-9	89	78	67	56	44	33	22	11	0

Dividiendo Fracciones en una Recta Numérica Nombre: **Clave De Respuestas**

Usa la línea numérica para resolver cada problema. El primero ya está hecho como ejemplo

1)

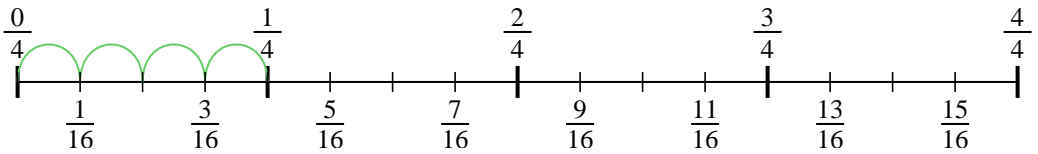

$\frac{1}{4} \div 4$

2)

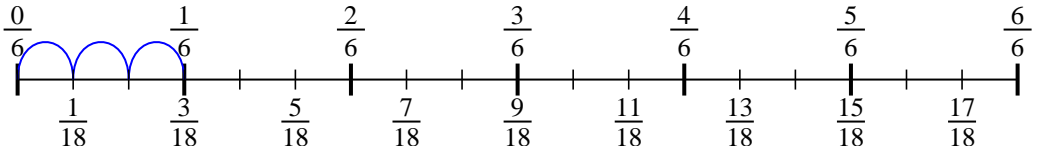

$\frac{1}{6} \div 3$

3)

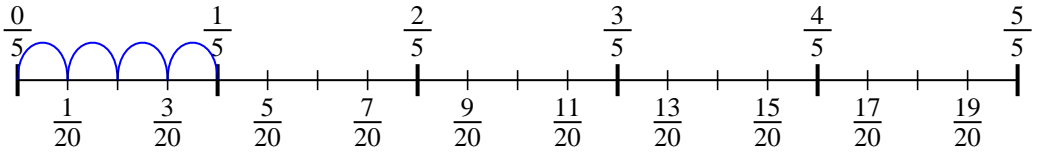

$\frac{1}{5} \div 4$

4)

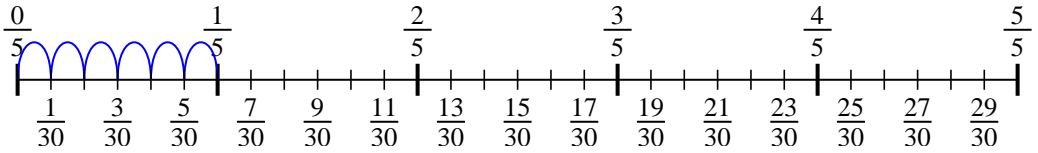

$\frac{1}{5} \div 6$

5)

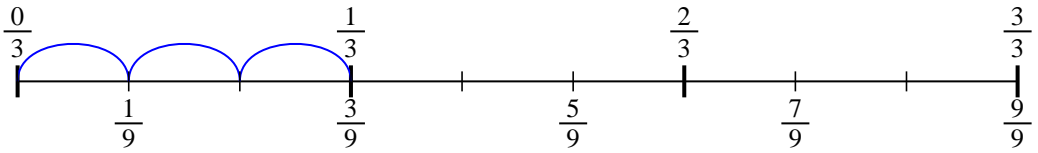

$\frac{1}{3} \div 3$

6)

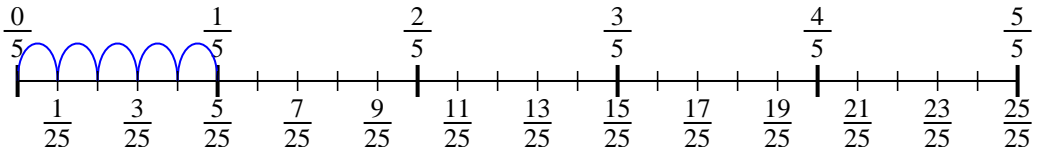

$\frac{1}{5} \div 5$

7)

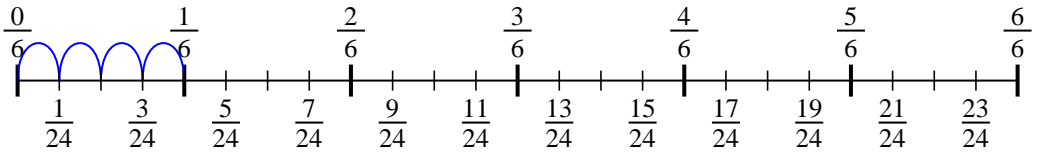

$\frac{1}{6} \div 4$

8)

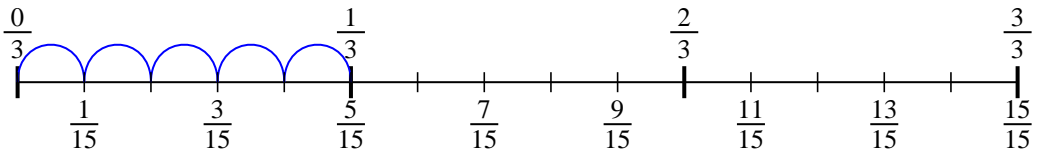

$\frac{1}{3} \div 5$

9)

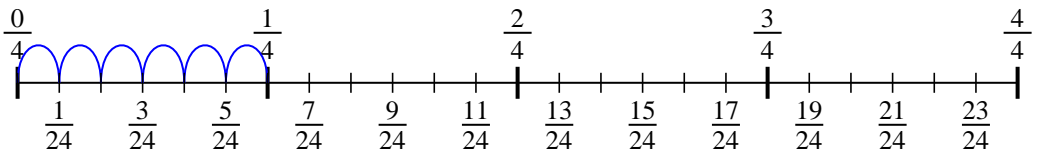

$\frac{1}{4} \div 6$

Respuestas

1. $\frac{1}{16}$
2. $\frac{1}{18}$
3. $\frac{1}{20}$
4. $\frac{1}{30}$
5. $\frac{1}{9}$
6. $\frac{1}{25}$
7. $\frac{1}{24}$
8. $\frac{1}{15}$
9. $\frac{1}{24}$

1-9	89	78	67	56	44	33	22	11	0

Dividiendo Fracciones en una Recta Numérica Nombre:

Usa la línea numérica para resolver cada problema. El primero ya está hecho como ejemplo

$1/30$	$1/9$	$1/20$	$1/24$
$1/25$	$1/24$	$1/18$	$1/16$
$1/15$			

1)

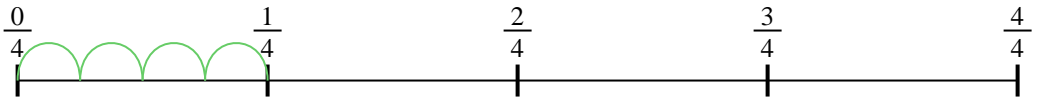

$1/4 \div 4$

2)

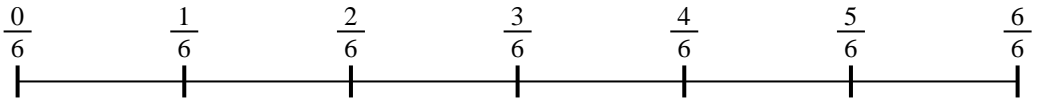

$1/6 \div 3$

3)

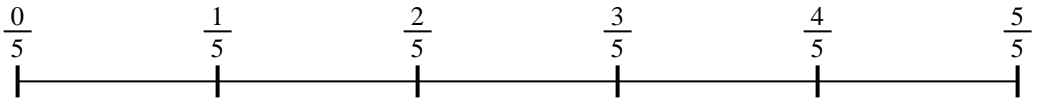

$1/5 \div 4$

4)

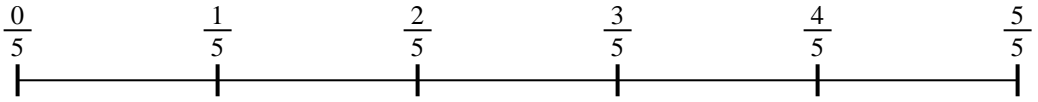

$1/5 \div 6$

5)

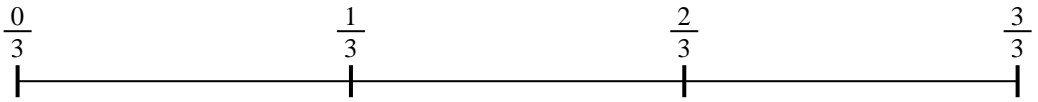

$1/3 \div 3$

6)

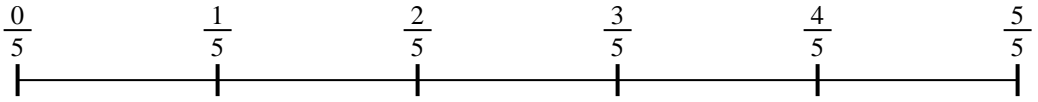

$1/5 \div 5$

7)

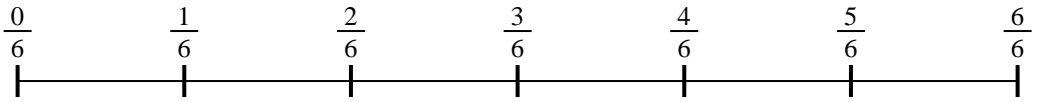

$1/6 \div 4$

8)

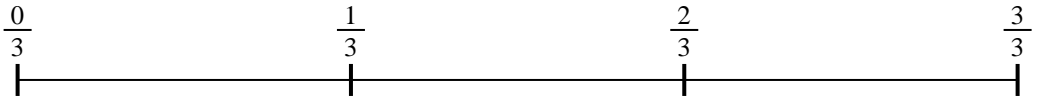

$1/3 \div 5$

9)

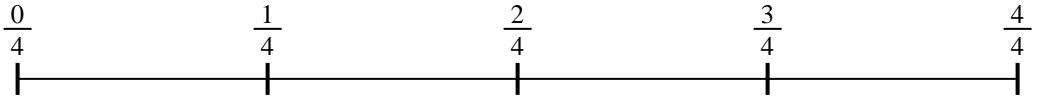

$1/4 \div 6$

Respuestas

1. _____
2. _____
3. _____
4. _____
5. _____
6. _____
7. _____
8. _____
9. _____

1-9	89	78	67	56	44	33	22	11	0