Re-escribiendo Problemas de Multiplicación

Nombre:

Expresar cada grupo como un problema de multiplicación.

Ej)

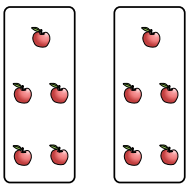

1)

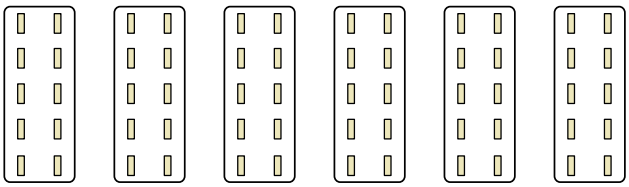

2)

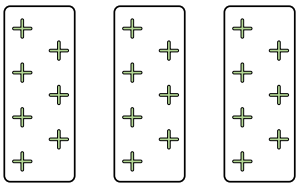

3)

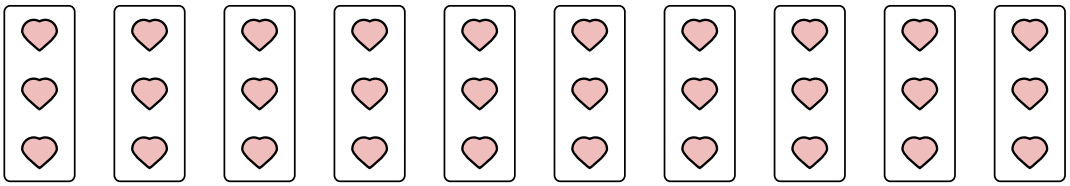

4)

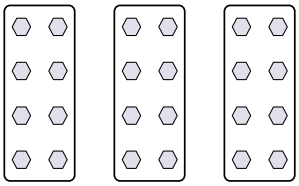

5)

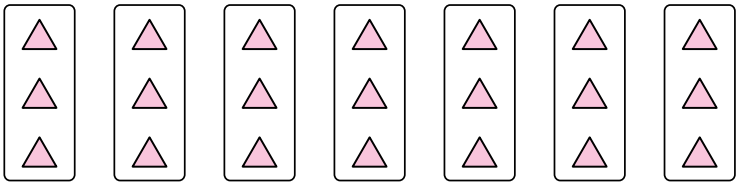

6)

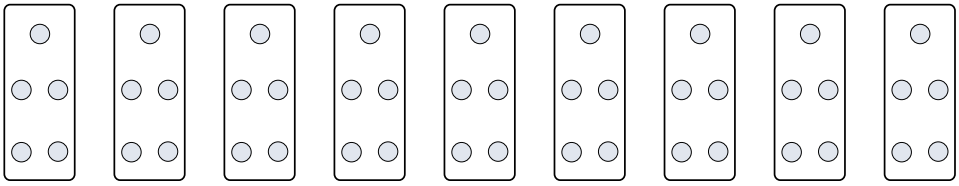

7)

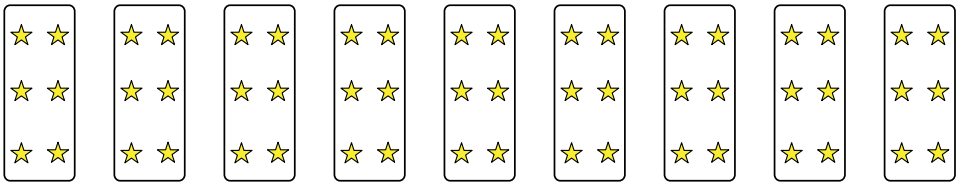

8)

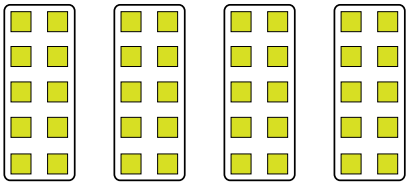

Respuestas

Ej. 2×5=10

1. _____
2. _____
3. _____
4. _____
5. _____
6. _____
7. _____
8. _____

1-8	88	75	63	50	38	25	13	0

Re-escribiendo Problemas de Multiplicación

Nombre: **Clave De Respuestas**

Expresar cada grupo como un problema de multiplicación.

Ej)

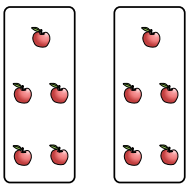

1)

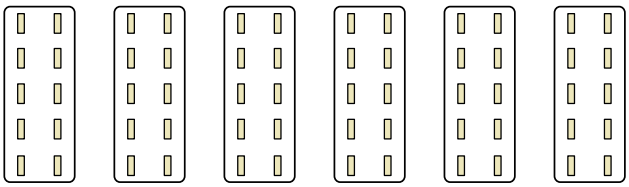

2)

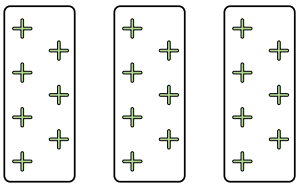

3)

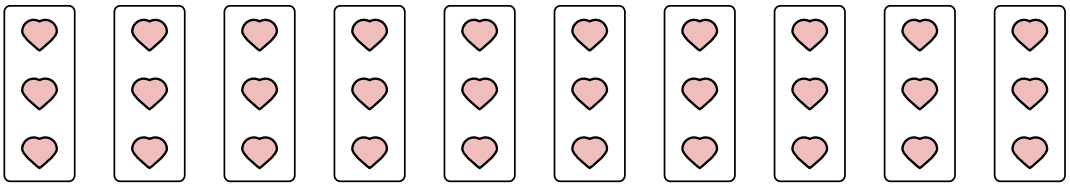

4)

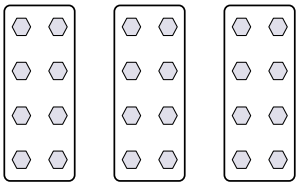

5)

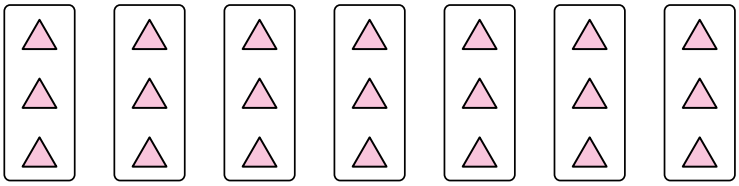

6)

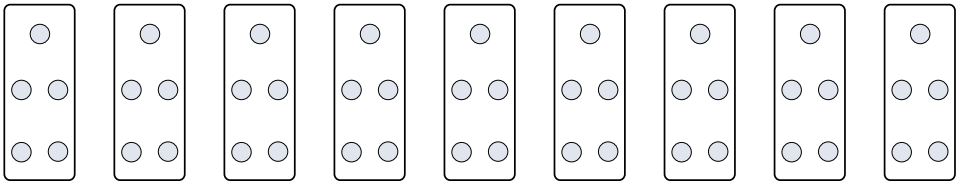

7)

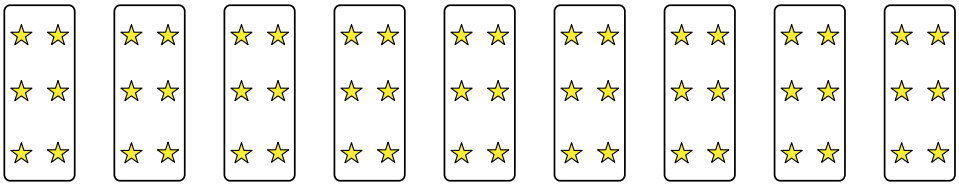

8)

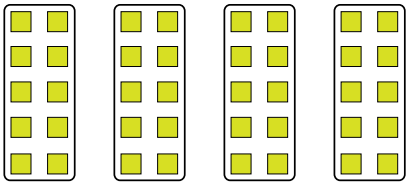

Respuestas

Ej. 2×5=10

1. 6×10=60
2. 3×7=21
3. 10×3=30
4. 3×8=24
5. 7×3=21
6. 9×5=45
7. 9×6=54
8. 4×10=40

1-8	88	75	63	50	38	25	13	0