Re-escribiendo Problemas de Multiplicación Nombre:

Expresar cada grupo como un problema de multiplicación.

Ej)

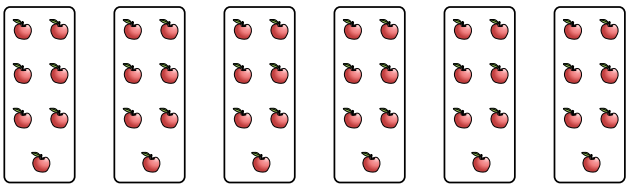

1)

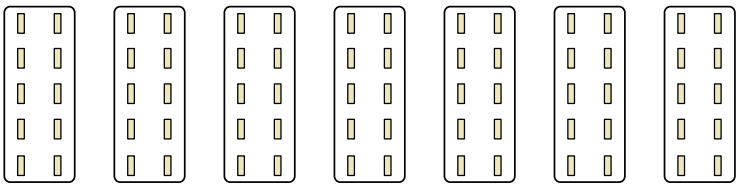

2)

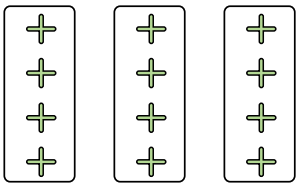

3)

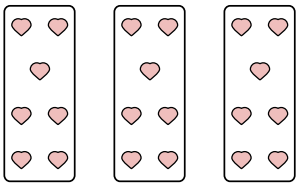

4)

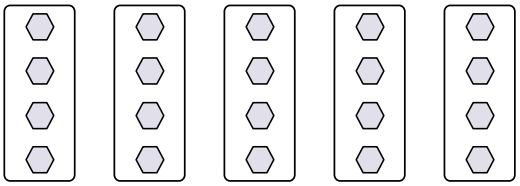

5)

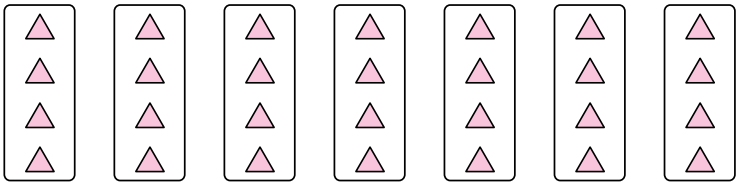

6)

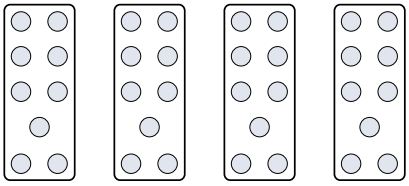

7)

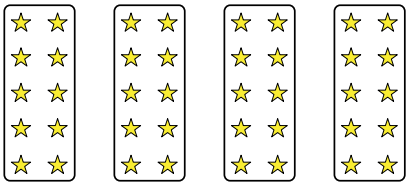

8)

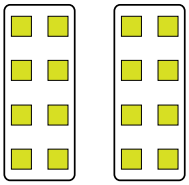

Respuestas

Ej. 6×7=42

1. _____

2. _____

3. _____

4. _____

5. _____

6. _____

7. _____

8. _____

1-8	88	75	63	50	38	25	13	0

Expresar cada grupo como un problema de multiplicación.

Ej)

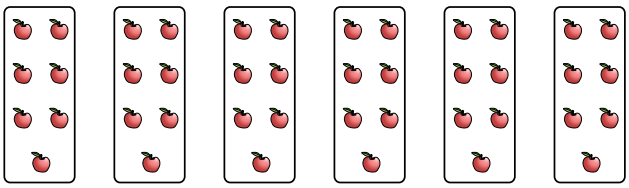

1)

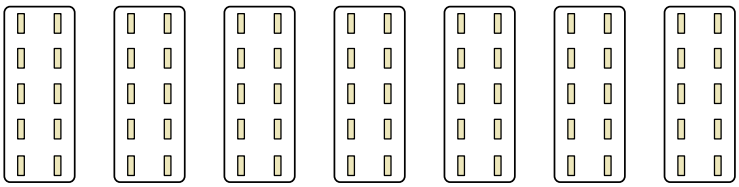

2)

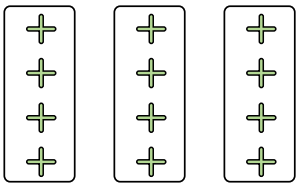

3)

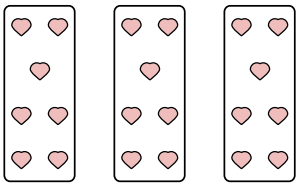

4)

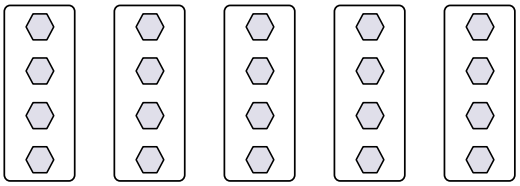

5)

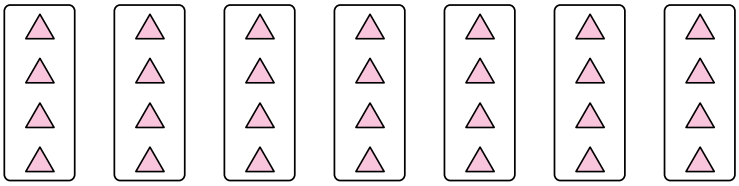

6)

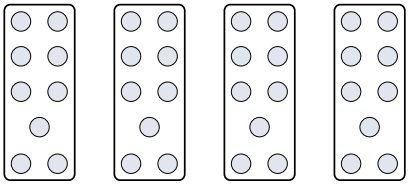

7)

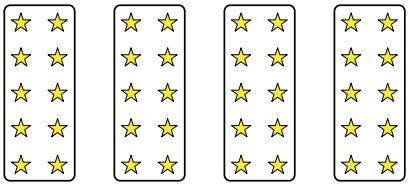

8)

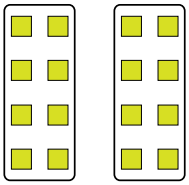

Respuestas

Ej. 6×7=42

1. 7×10=70
2. 3×4=12
3. 3×7=21
4. 5×4=20
5. 7×4=28
6. 4×9=36
7. 4×10=40
8. 2×8=16

1-8	88	75	63	50	38	25	13	0