Re-escribiendo Problemas de Multiplicación

Nombre:

Expresar cada grupo como un problema de multiplicación.

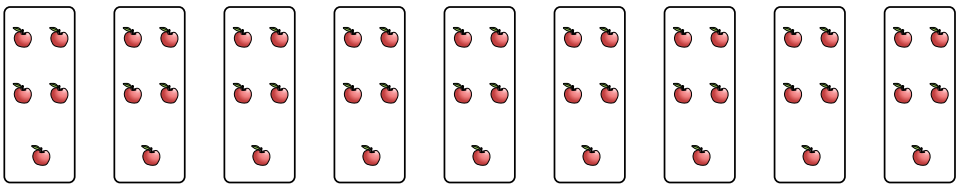

Ej)

1)

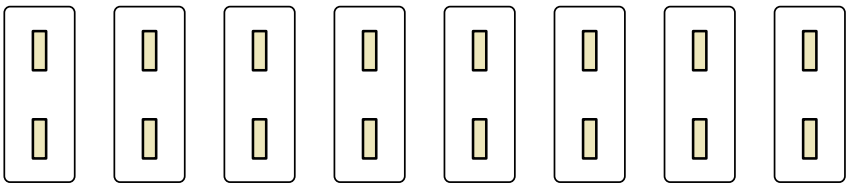

2)

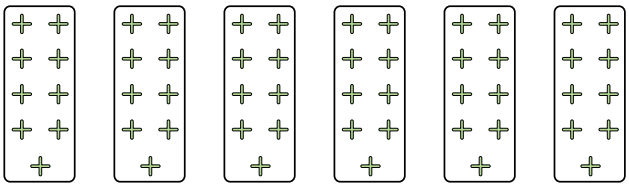

3)

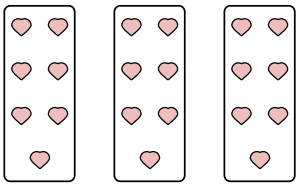

4)

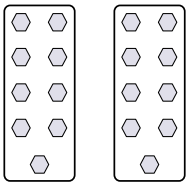

5)

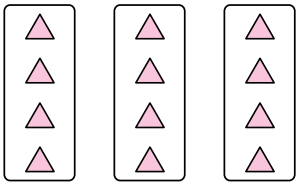

6)

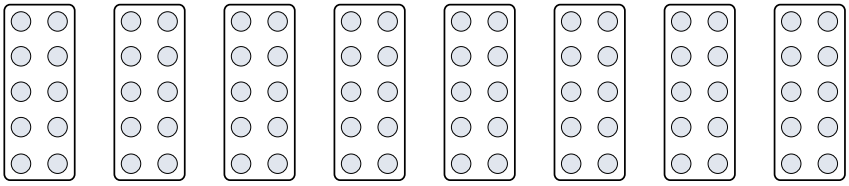

7)

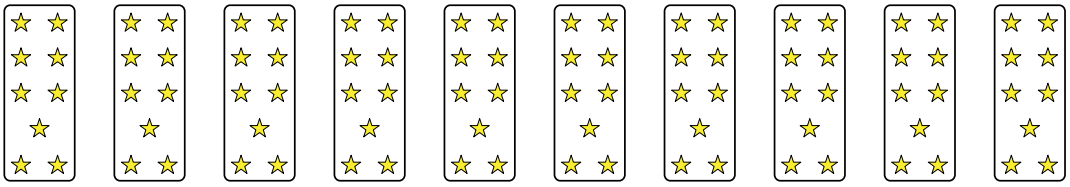

8)

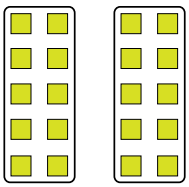

Respuestas

Ej. 9×5=45

1. _____
2. _____
3. _____
4. _____
5. _____
6. _____
7. _____
8. _____

1-8	88	75	63	50	38	25	13	0

Expresar cada grupo como un problema de multiplicación.

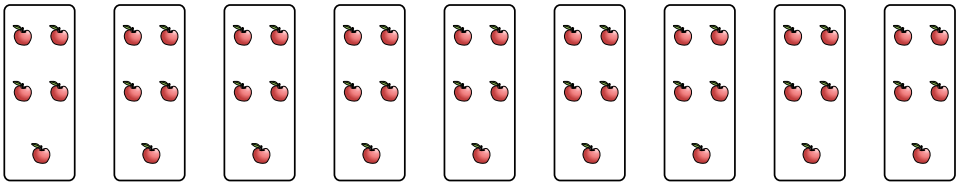

Ej)

1)

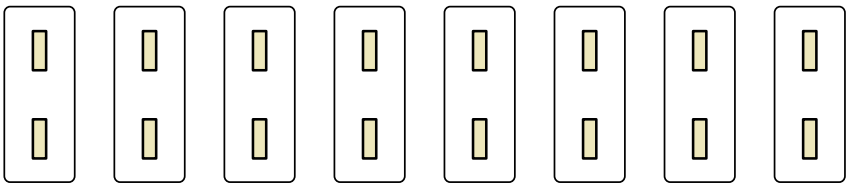

2)

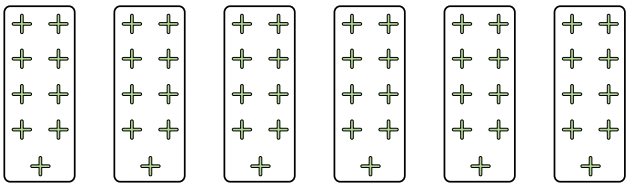

3)

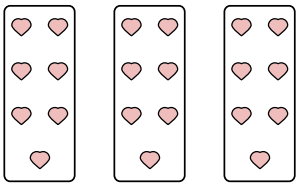

4)

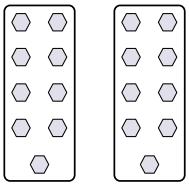

5)

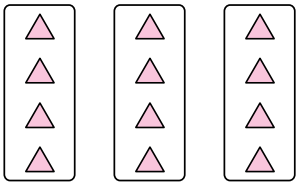

6)

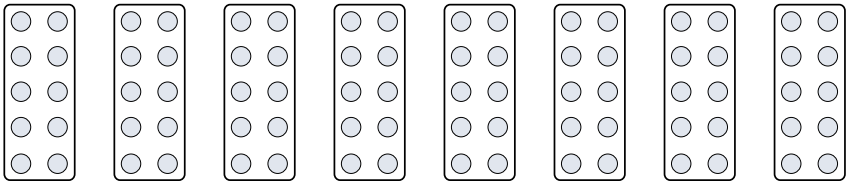

7)

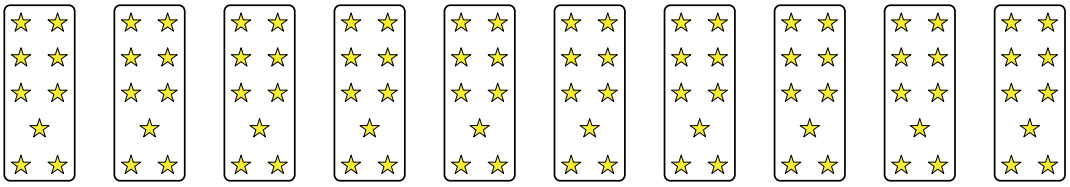

8)

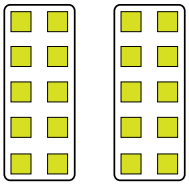

Respuestas

Ej. 9×5=45

1. 8×2=16
2. 6×9=54
3. 3×7=21
4. 2×9=18
5. 3×4=12
6. 8×10=80
7. 10×9=90
8. 2×10=20

1-8	88	75	63	50	38	25	13	0