Identificando triángulos rectos Nombre:

Determinar si el triangulo mostrado es un triángulo recto (si) o no (no).

1)

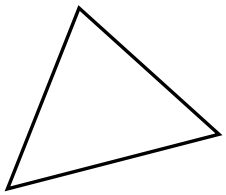

2)

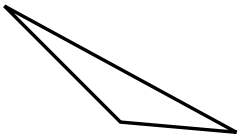

3)

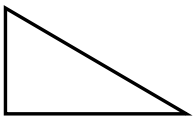

4)

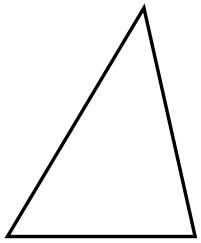

5)

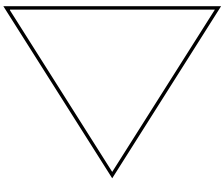

6)

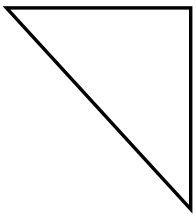

7)

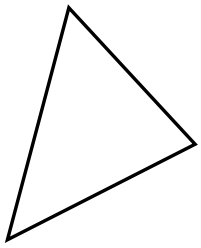

8)

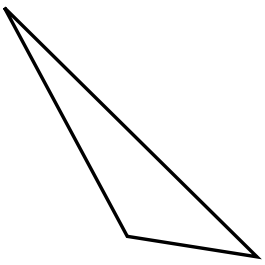

9)

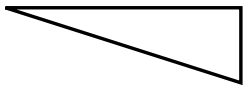

10)

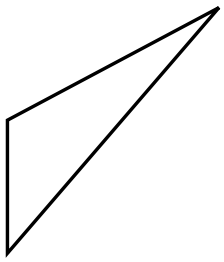

11)

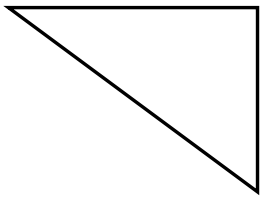

12)

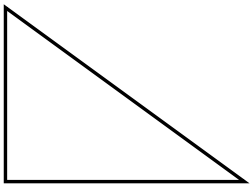

13)

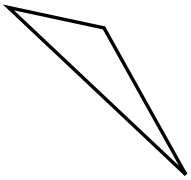

14)

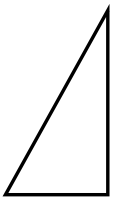

15)

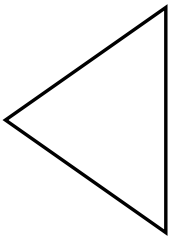

Respuestas

1. _____
2. _____
3. _____
4. _____
5. _____
6. _____
7. _____
8. _____
9. _____
10. _____
11. _____
12. _____
13. _____
14. _____
15. _____

1-10	93	87	80	73	67	60	53	47	40	33
11-15	27	20	13	7	0					

Identificando triángulos rectos

Nombre: **Clave De Respuestas**

Determinar si el triangulo mostrado es un triángulo recto (si) o no (no).

1)

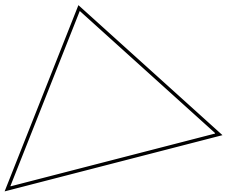

2)

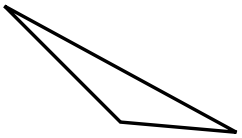

3)

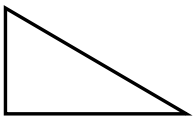

4)

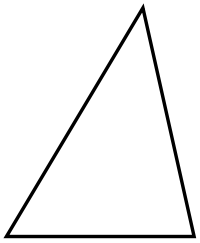

5)

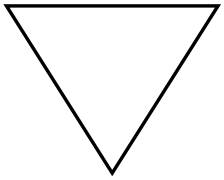

6)

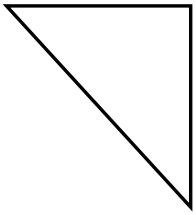

7)

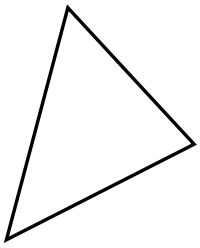

8)

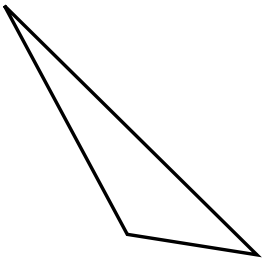

9)

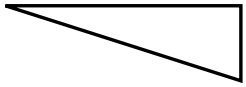

10)

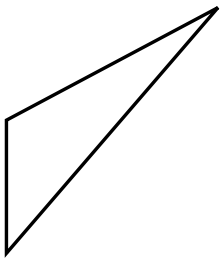

11)

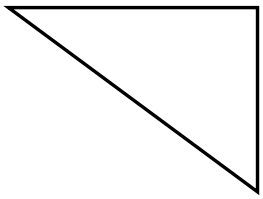

12)

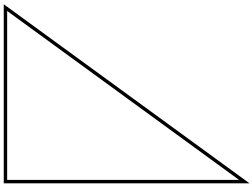

13)

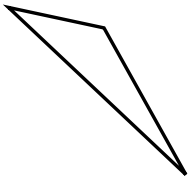

14)

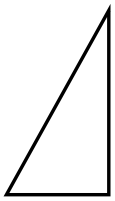

15)

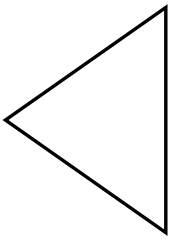

Respuestas

1. no
2. no
3. si
4. no
5. no
6. si
7. no
8. no
9. si
10. no
11. si
12. si
13. no
14. si
15. no

1-10	93	87	80	73	67	60	53	47	40	33
11-15	27	20	13	7	0					

Identificando triángulos rectos Nombre:

Determinar si el triangulo mostrado es un triángulo recto (si) o no (no).

1)

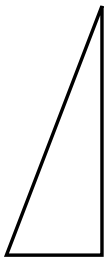

2)

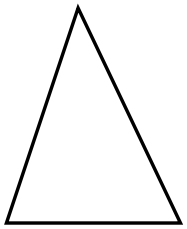

3)

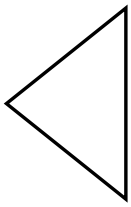

4)

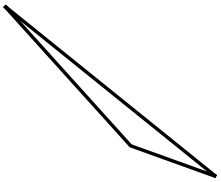

5)

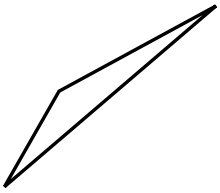

6)

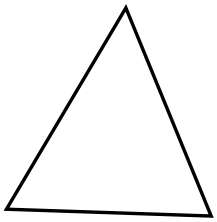

7)

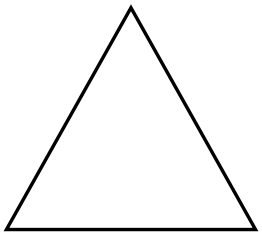

8)

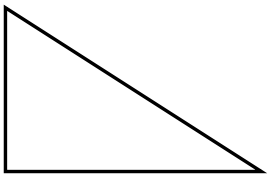

9)

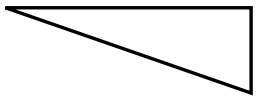

10)

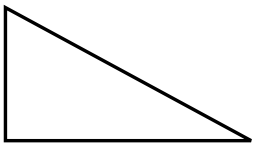

11)

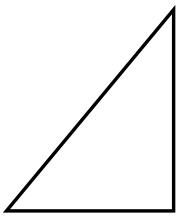

12)

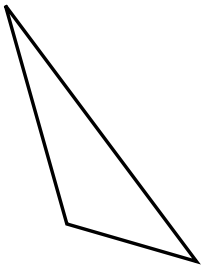

13)

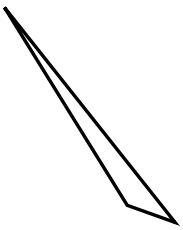

14)

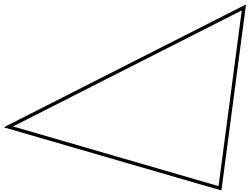

15)

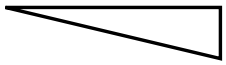

Respuestas

1. _____
2. _____
3. _____
4. _____
5. _____
6. _____
7. _____
8. _____
9. _____
10. _____
11. _____
12. _____
13. _____
14. _____
15. _____

1-10	93	87	80	73	67	60	53	47	40	33
11-15	27	20	13	7	0					

Determinar si el triangulo mostrado es un triángulo recto (si) o no (no).

1) 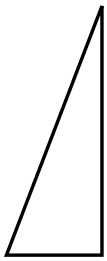

2) 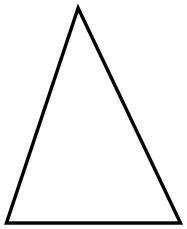

3) 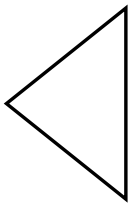

4) 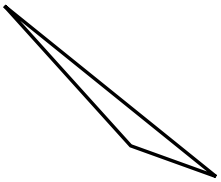

5) 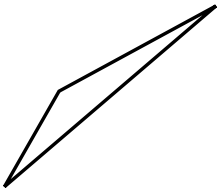

6) 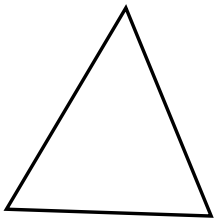

7) 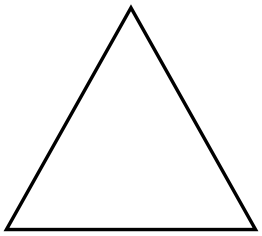

8) 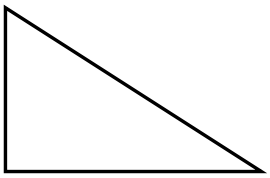

9) 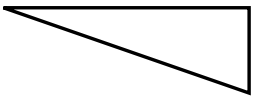

10) 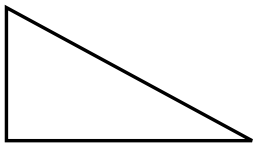

11) 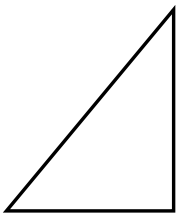

12) 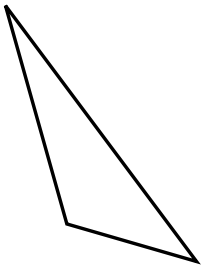

13) 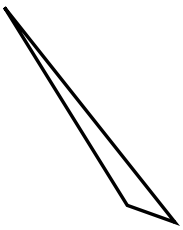

14) 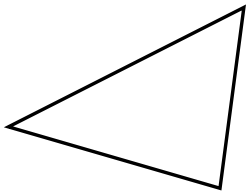

15) 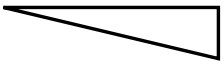

Respuestas

1. si
2. no
3. no
4. no
5. no
6. no
7. no
8. si
9. si
10. si
11. si
12. no
13. no
14. no
15. si

1-10	93	87	80	73	67	60	53	47	40	33
11-15	27	20	13	7	0					

Identificando triángulos rectos Nombre:

Determinar si el triangulo mostrado es un triángulo recto (si) o no (no).

1)

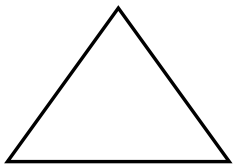

2)

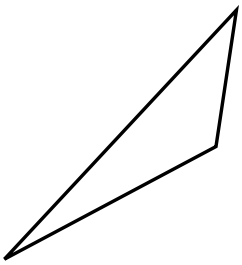

3)

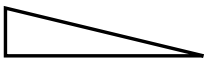

4)

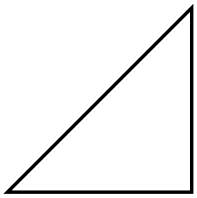

5)

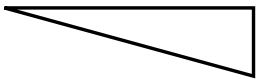

6)

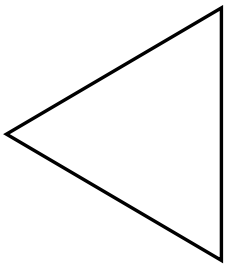

7)

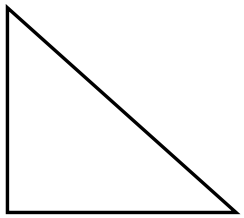

8)

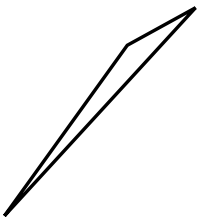

9)

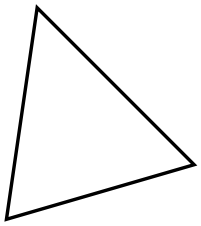

10)

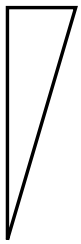

11)

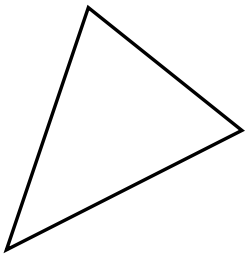

12)

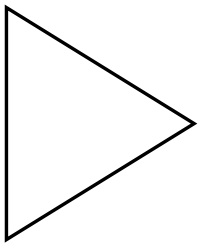

13)

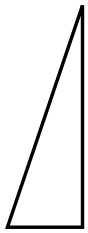

14)

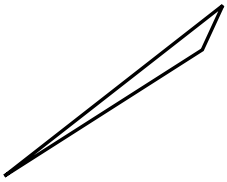

15)

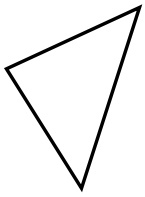

Respuestas

1. _____
2. _____
3. _____
4. _____
5. _____
6. _____
7. _____
8. _____
9. _____
10. _____
11. _____
12. _____
13. _____
14. _____
15. _____

1-10	93	87	80	73	67	60	53	47	40	33
11-15	27	20	13	7	0					

Determinar si el triangulo mostrado es un triángulo recto (si) o no (no).

1) 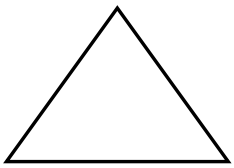

2) 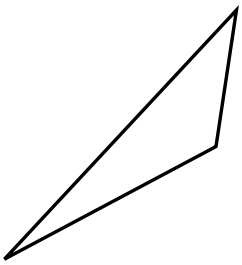

3) 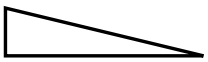

4) 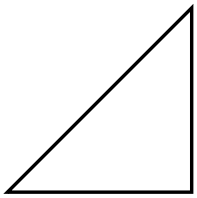

5) 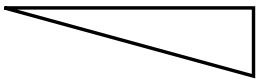

6) 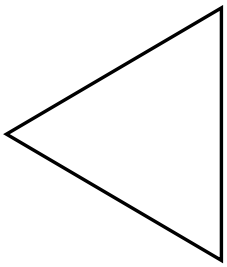

7) 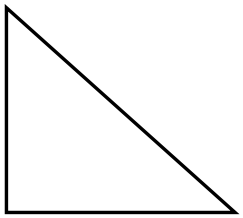

8) 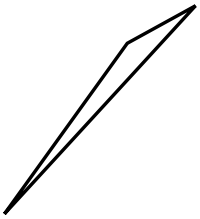

9) 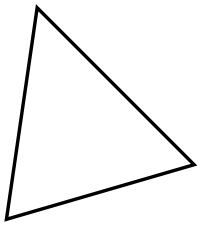

10) 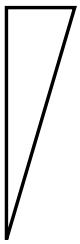

11) 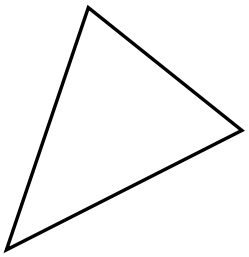

12) 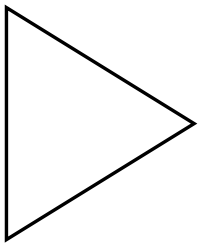

13) 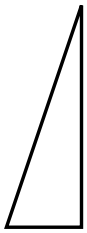

14) 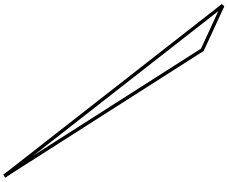

15) 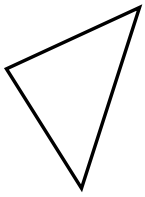

Respuestas

1. no
2. no
3. si
4. si
5. si
6. no
7. si
8. no
9. no
10. si
11. no
12. no
13. si
14. no
15. no

1-10	93	87	80	73	67	60	53	47	40	33
11-15	27	20	13	7	0					

Identificando triángulos rectos Nombre:

Determinar si el triangulo mostrado es un triángulo recto (si) o no (no).

1)

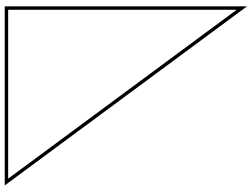

2)

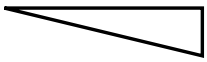

3)

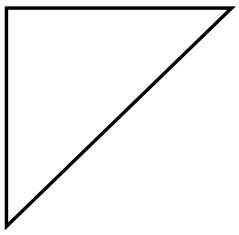

4)

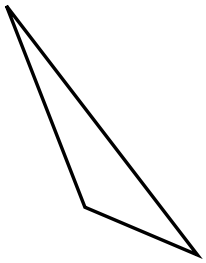

5)

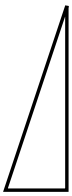

6)

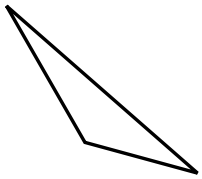

7)

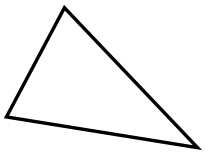

8)

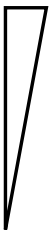

9)

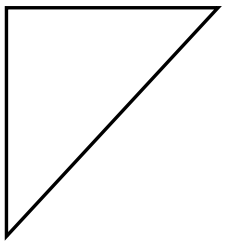

10)

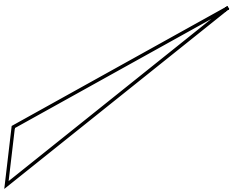

11)

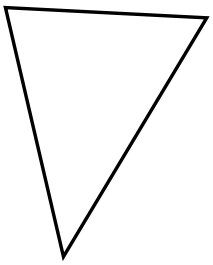

12)

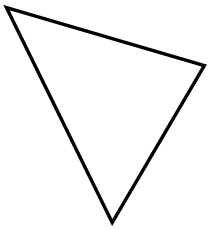

13)

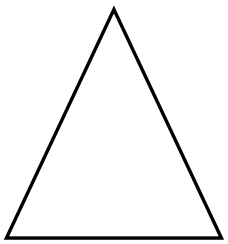

14)

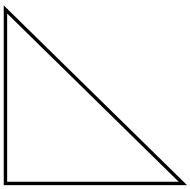

15)

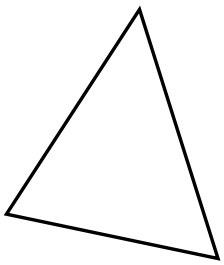

Respuestas

1. _____
2. _____
3. _____
4. _____
5. _____
6. _____
7. _____
8. _____
9. _____
10. _____
11. _____
12. _____
13. _____
14. _____
15. _____

1-10	93	87	80	73	67	60	53	47	40	33
11-15	27	20	13	7	0					

Determinar si el triangulo mostrado es un triángulo recto (si) o no (no).

1)
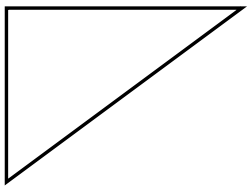

2)
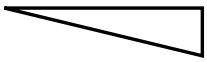

3)
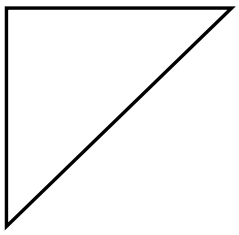

4)
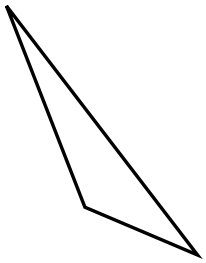

5)
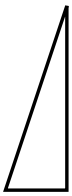

6)
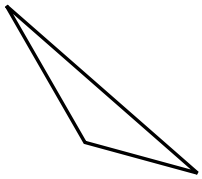

7)
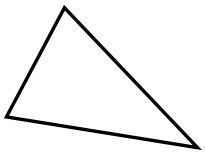

8)
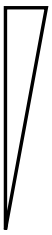

9)
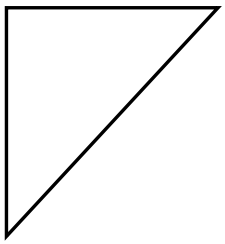

10)
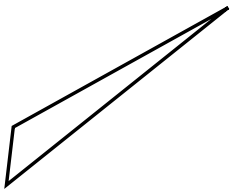

11)
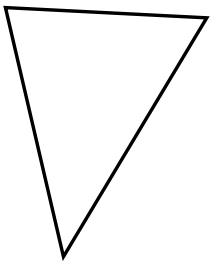

12)
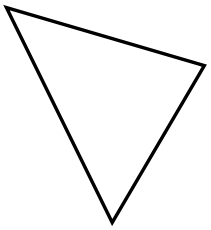

13)
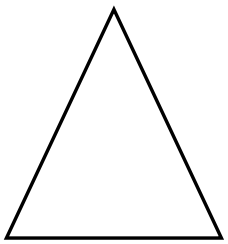

14)
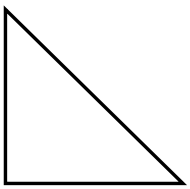

15)
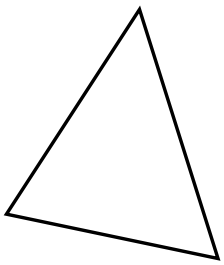

Respuestas

1. si
2. si
3. si
4. no
5. si
6. no
7. no
8. si
9. si
10. no
11. no
12. no
13. no
14. si
15. no

1-10	93	87	80	73	67	60	53	47	40	33
11-15	27	20	13	7	0					

Identificando triángulos rectos Nombre:

Determinar si el triangulo mostrado es un triángulo recto (si) o no (no).

1)

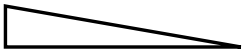

2)

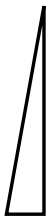

3)

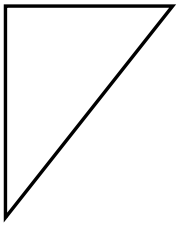

4)

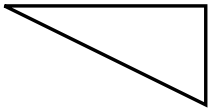

5)

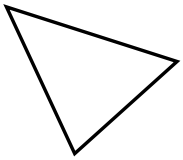

6)

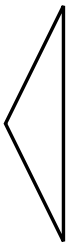

7)

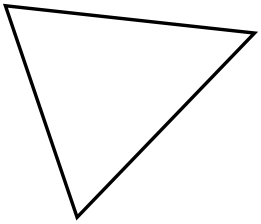

8)

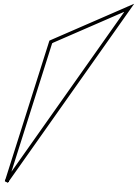

9)

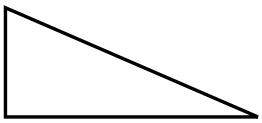

10)

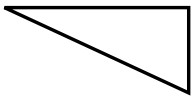

11)

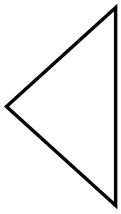

12)

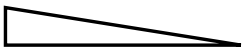

13)

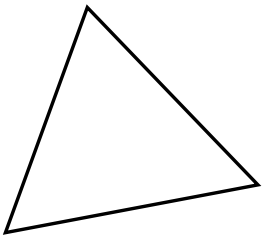

14)

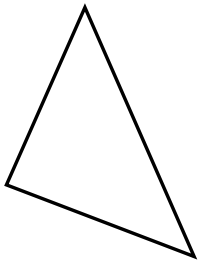

15)

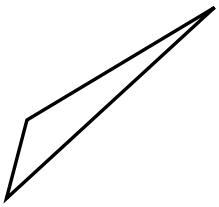

Respuestas

1. _____
2. _____
3. _____
4. _____
5. _____
6. _____
7. _____
8. _____
9. _____
10. _____
11. _____
12. _____
13. _____
14. _____
15. _____

1-10	93	87	80	73	67	60	53	47	40	33
11-15	27	20	13	7	0					

Determinar si el triangulo mostrado es un triángulo recto (si) o no (no).

1) 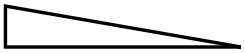

2) 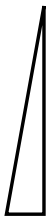

3) 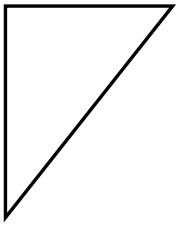

4) 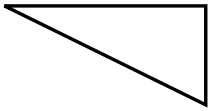

5) 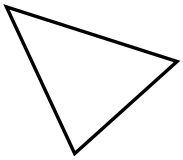

6) 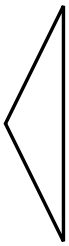

7) 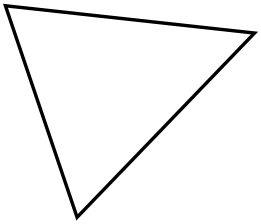

8) 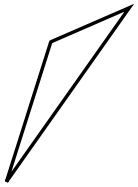

9) 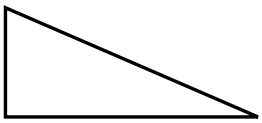

10) 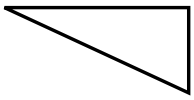

11) 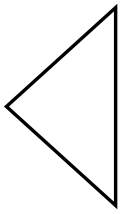

12) 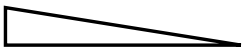

13) 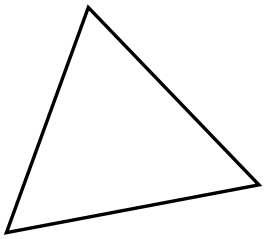

14) 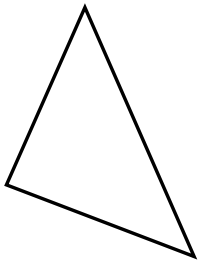

15) 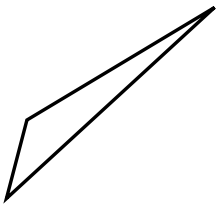

Respuestas

1. si
2. si
3. si
4. si
5. no
6. no
7. no
8. no
9. si
10. si
11. no
12. si
13. no
14. si
15. no

1-10	93	87	80	73	67	60	53	47	40	33
11-15	27	20	13	7	0					

Identificando triángulos rectos Nombre:

Determinar si el triangulo mostrado es un triángulo recto (si) o no (no).

1)

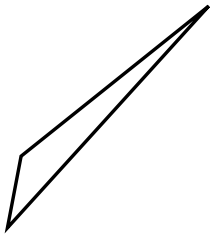

2)

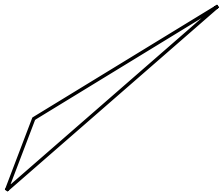

3)

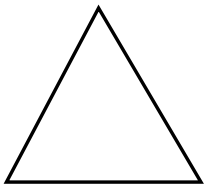

4)

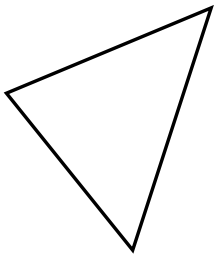

5)

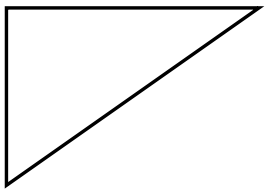

6)

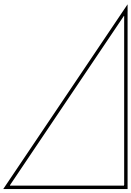

7)

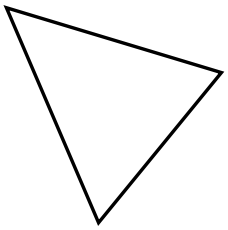

8)

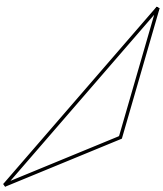

9)

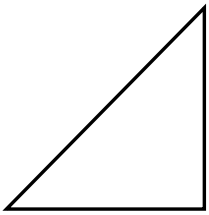

10)

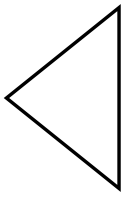

11)

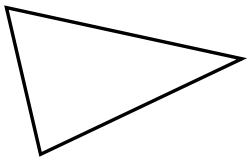

12)

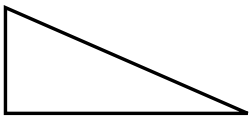

13)

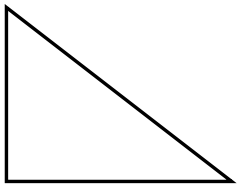

14)

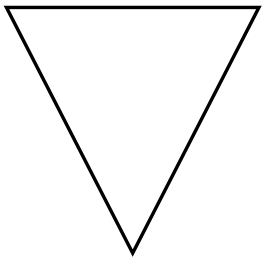

15)

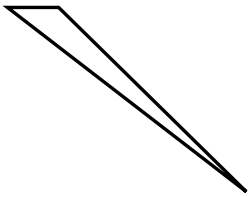

Respuestas

1. _____
2. _____
3. _____
4. _____
5. _____
6. _____
7. _____
8. _____
9. _____
10. _____
11. _____
12. _____
13. _____
14. _____
15. _____

1-10	93	87	80	73	67	60	53	47	40	33
11-15	27	20	13	7	0					

Determinar si el triangulo mostrado es un triángulo recto (si) o no (no).

1) 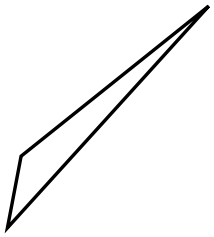

2) 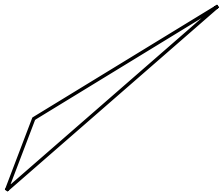

3) 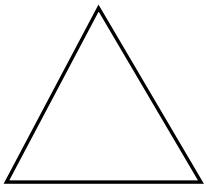

4) 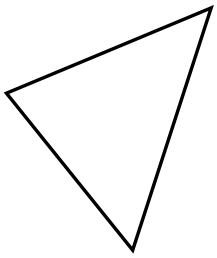

5) 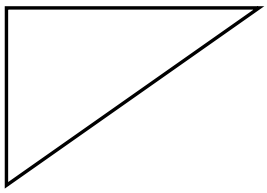

6) 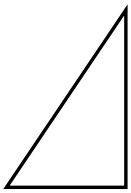

7) 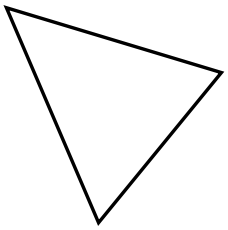

8) 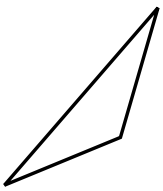

9) 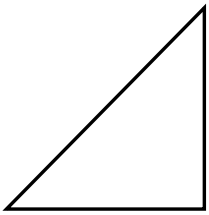

10) 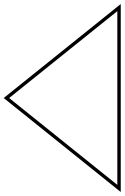

11) 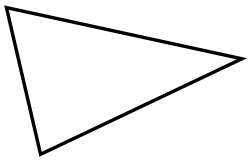

12) 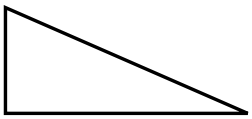

13) 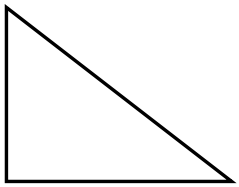

14) 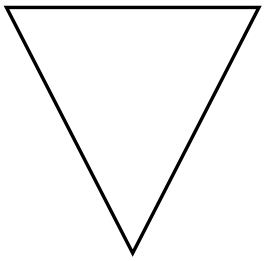

15) 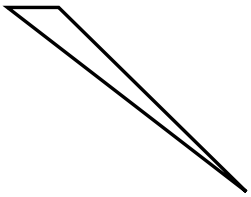

Respuestas

1. no
2. no
3. no
4. no
5. si
6. si
7. no
8. no
9. si
10. no
11. no
12. si
13. si
14. no
15. no

1-10	93	87	80	73	67	60	53	47	40	33
11-15	27	20	13	7	0					

Identificando triángulos rectos Nombre:

Determinar si el triangulo mostrado es un triángulo recto (si) o no (no).

1)

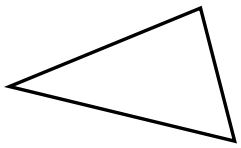

2)

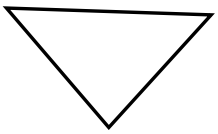

3)

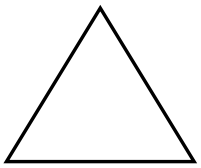

4)

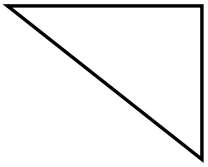

5)

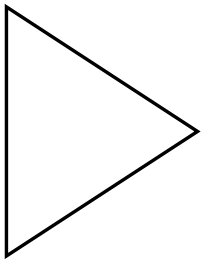

6)

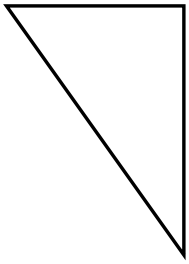

7)

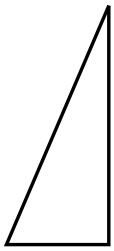

8)

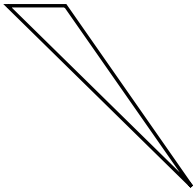

9)

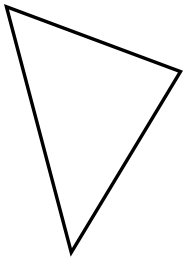

10)

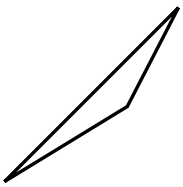

11)

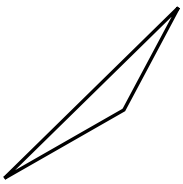

12)

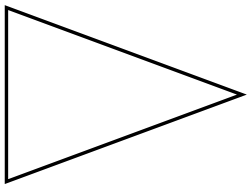

13)

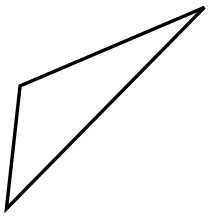

14)

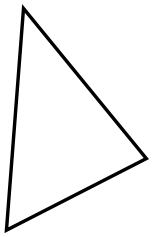

15)

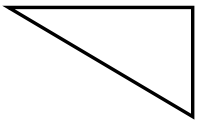

Respuestas

1. _____
2. _____
3. _____
4. _____
5. _____
6. _____
7. _____
8. _____
9. _____
10. _____
11. _____
12. _____
13. _____
14. _____
15. _____

1-10	93	87	80	73	67	60	53	47	40	33
11-15	27	20	13	7	0					

Determinar si el triangulo mostrado es un triángulo recto (si) o no (no).

1) 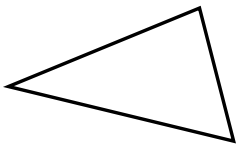

2) 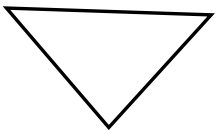

3) 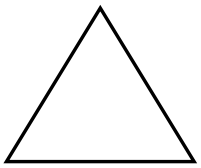

4) 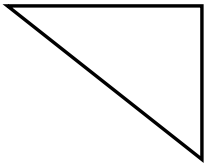

5) 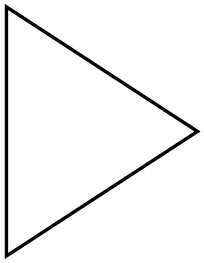

6) 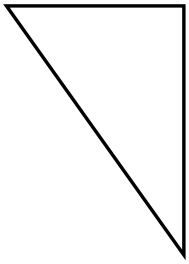

7) 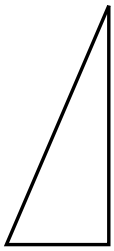

8) 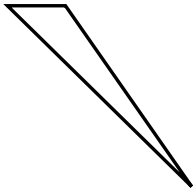

9) 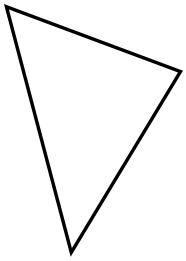

10) 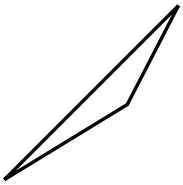

11) 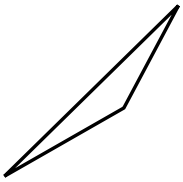

12) 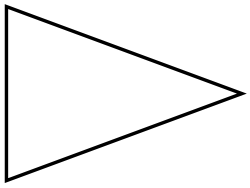

13) 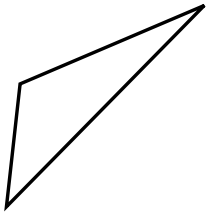

14) 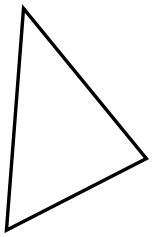

15) 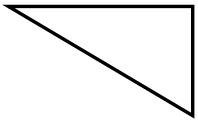

Respuestas

1. no
2. no
3. no
4. si
5. no
6. si
7. si
8. no
9. no
10. no
11. no
12. no
13. no
14. no
15. si

1-10	93	87	80	73	67	60	53	47	40	33
11-15	27	20	13	7	0					

Identificando triángulos rectos Nombre:

Determinar si el triangulo mostrado es un triángulo recto (si) o no (no).

1)

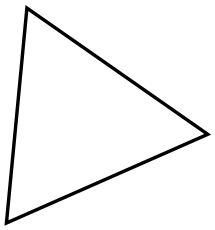

2)

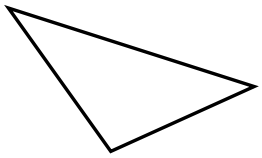

3)

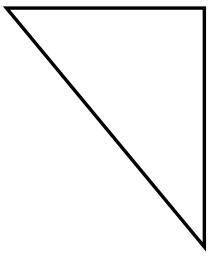

4)

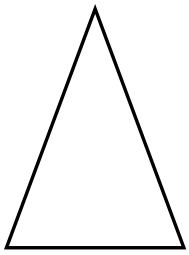

5)

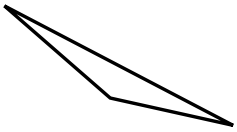

6)

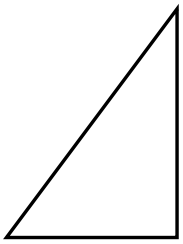

7)

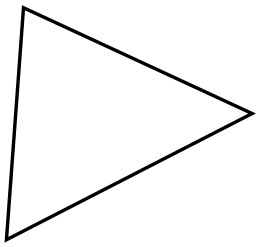

8)

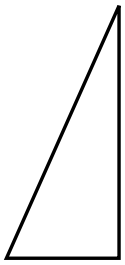

9)

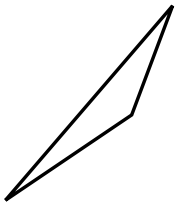

10)

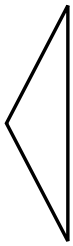

11)

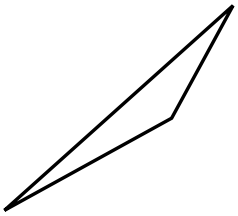

12)

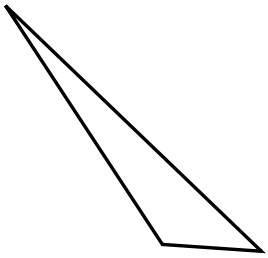

13)

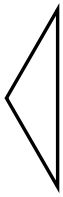

14)

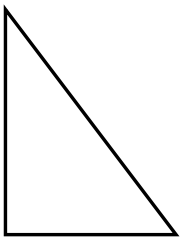

15)

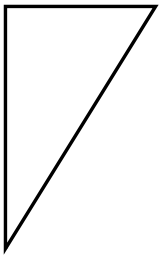

Respuestas

1. _____
2. _____
3. _____
4. _____
5. _____
6. _____
7. _____
8. _____
9. _____
10. _____
11. _____
12. _____
13. _____
14. _____
15. _____

1-10	93	87	80	73	67	60	53	47	40	33
11-15	27	20	13	7	0					

Determinar si el triangulo mostrado es un triángulo recto (si) o no (no).

1) 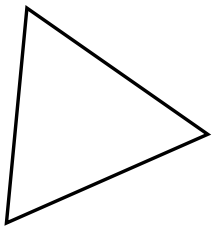

2) 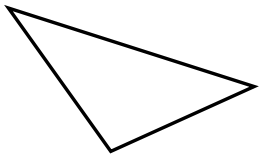

3) 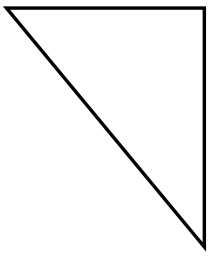

4) 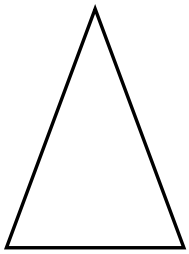

5) 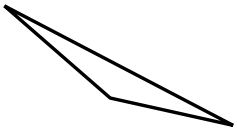

6) 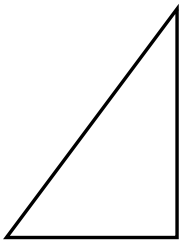

7) 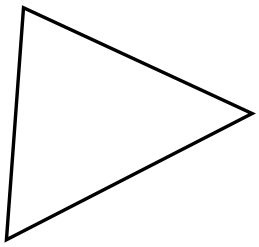

8) 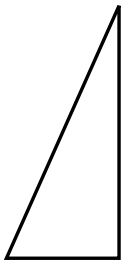

9) 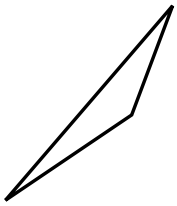

10) 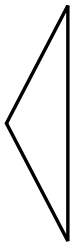

11) 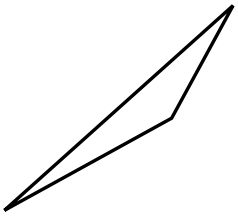

12) 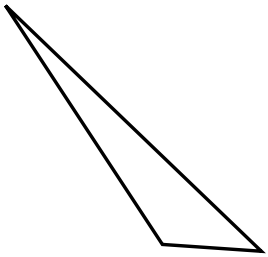

13) 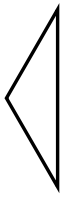

14) 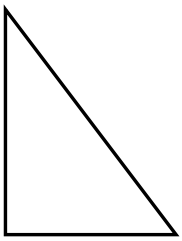

15) 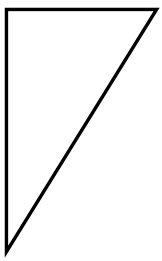

Respuestas

1. no
2. no
3. si
4. no
5. no
6. si
7. no
8. si
9. no
10. no
11. no
12. no
13. no
14. si
15. si

1-10	93	87	80	73	67	60	53	47	40	33
11-15	27	20	13	7	0					

Identificando triángulos rectos Nombre:

Determinar si el triangulo mostrado es un triángulo recto (si) o no (no).

1)

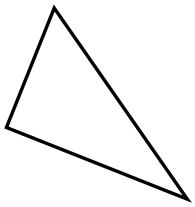

2)

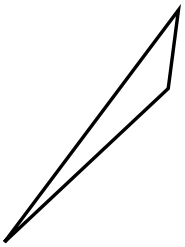

3)

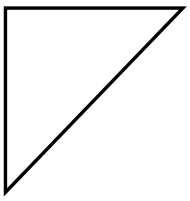

4)

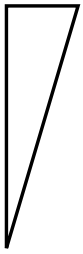

5)

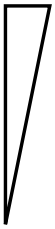

6)

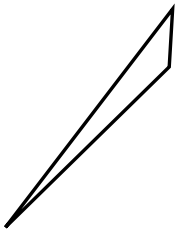

7)

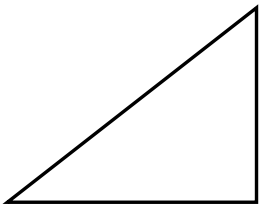

8)

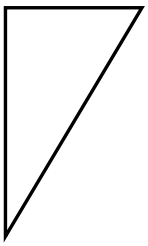

9)

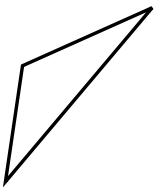

10)

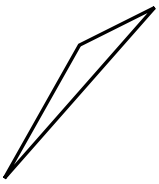

11)

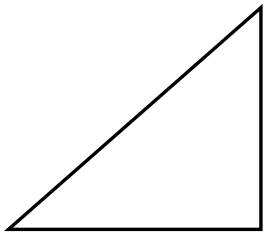

12)

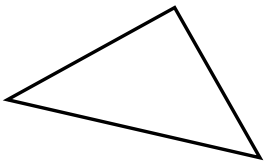

13)

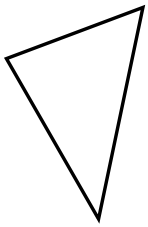

14)

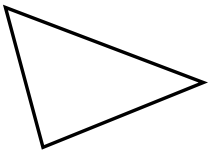

15)

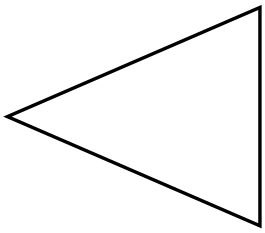

Respuestas

1. _____
2. _____
3. _____
4. _____
5. _____
6. _____
7. _____
8. _____
9. _____
10. _____
11. _____
12. _____
13. _____
14. _____
15. _____

1-10	93	87	80	73	67	60	53	47	40	33
11-15	27	20	13	7	0					

Determinar si el triangulo mostrado es un triángulo recto (si) o no (no).

1) 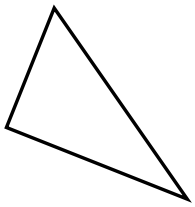

2) 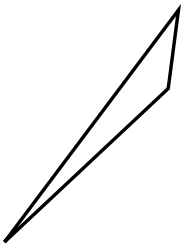

3) 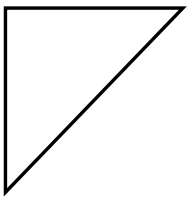

4) 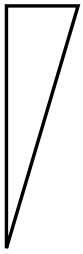

5) 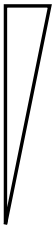

6) 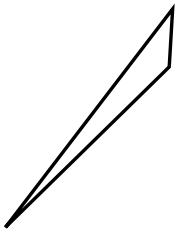

7) 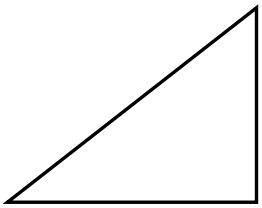

8) 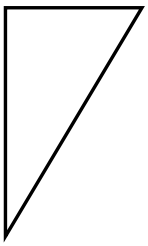

9) 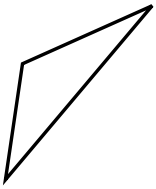

10) 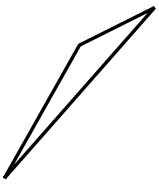

11) 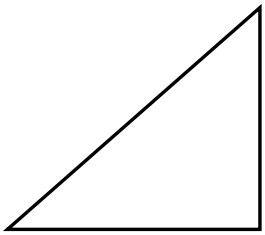

12) 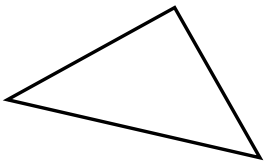

13) 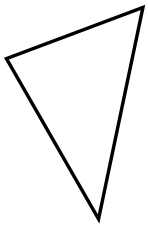

14) 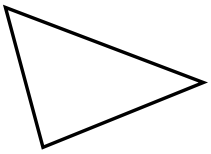

15) 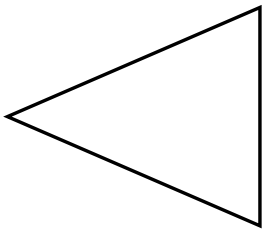

Respuestas

1. si
2. no
3. si
4. si
5. si
6. no
7. si
8. si
9. no
10. no
11. si
12. si
13. no
14. no
15. no

1-10	93	87	80	73	67	60	53	47	40	33
11-15	27	20	13	7	0					

Identificando triángulos rectos Nombre:

Determinar si el triangulo mostrado es un triángulo recto (si) o no (no).

1)

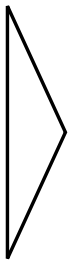

2)

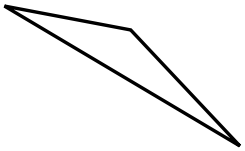

3)

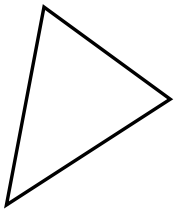

4)

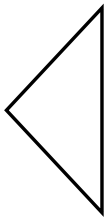

5)

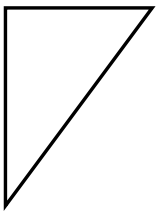

6)

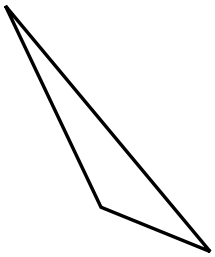

7)

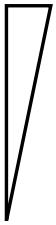

8)

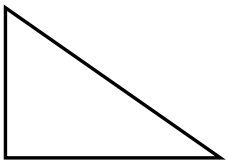

9)

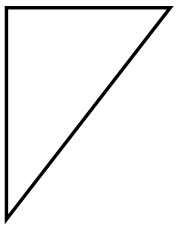

10)

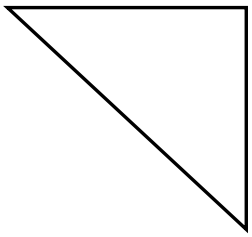

11)

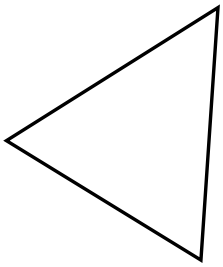

12)

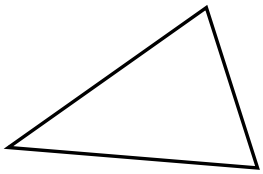

13)

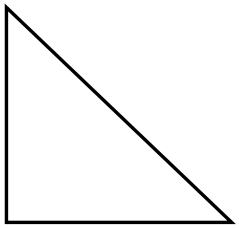

14)

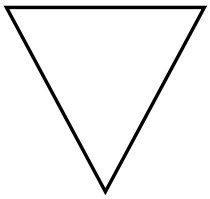

15)

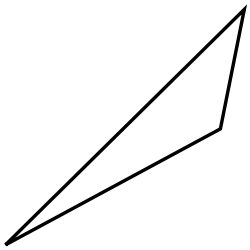

Respuestas

1. _____
2. _____
3. _____
4. _____
5. _____
6. _____
7. _____
8. _____
9. _____
10. _____
11. _____
12. _____
13. _____
14. _____
15. _____

1-10	93	87	80	73	67	60	53	47	40	33
11-15	27	20	13	7	0					

Determinar si el triangulo mostrado es un triángulo recto (si) o no (no).

1) 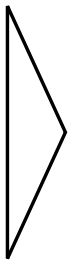

2) 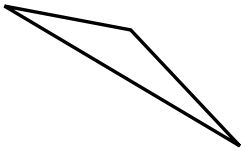

3) 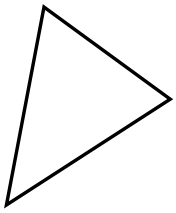

4) 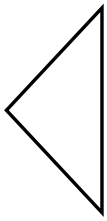

5) 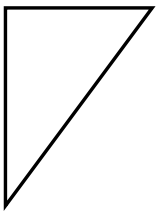

6) 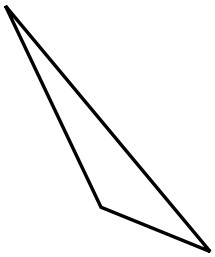

7) 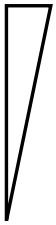

8) 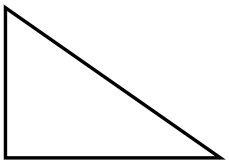

9) 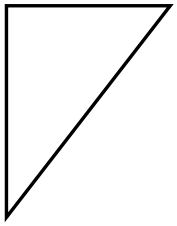

10) 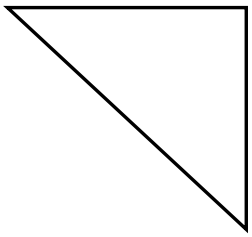

11) 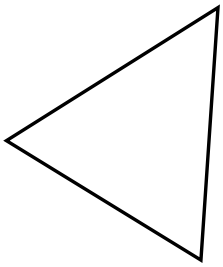

12) 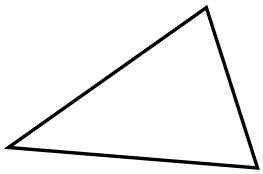

13) 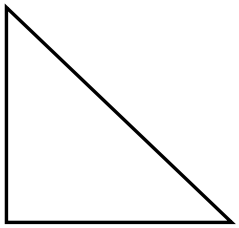

14) 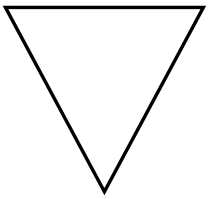

15) 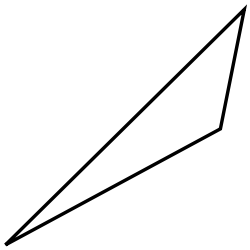

Respuestas

1. no
2. no
3. no
4. no
5. si
6. no
7. si
8. si
9. si
10. si
11. no
12. no
13. si
14. no
15. no

1-10	93	87	80	73	67	60	53	47	40	33
11-15	27	20	13	7	0					