Identificando figuras irregulares

Nombre:

Identificar el tipo de figura mostrada.

1)

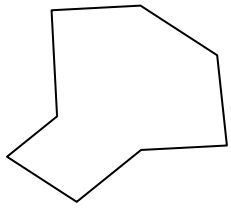

2)

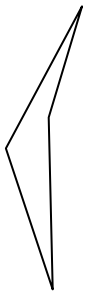

3)

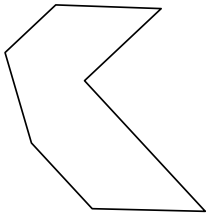

4)

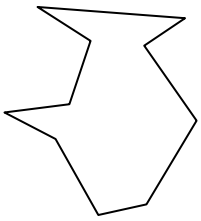

5)

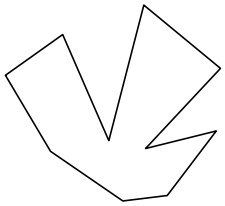

6)

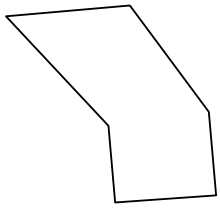

7)

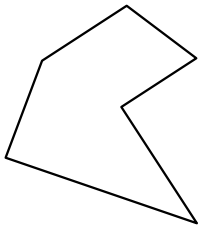

8)

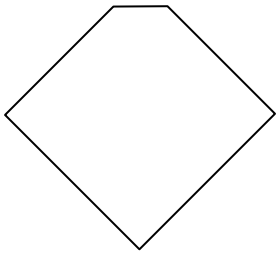

9)

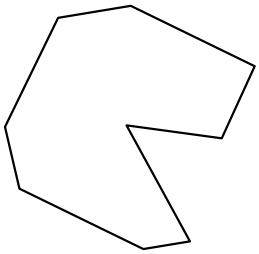

10)

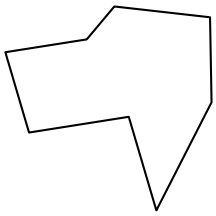

11)

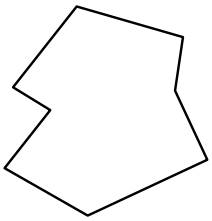

12)

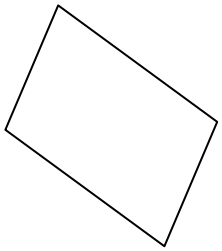

13)

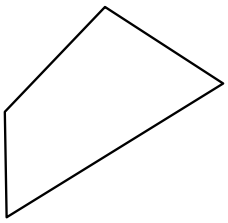

14)

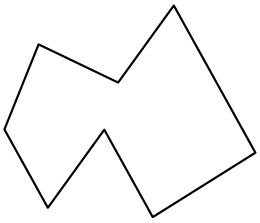

15)

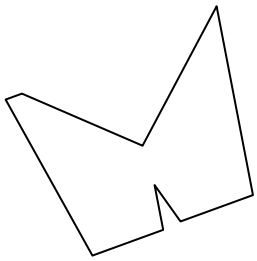

16)

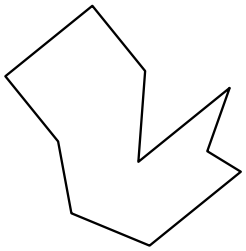

17)

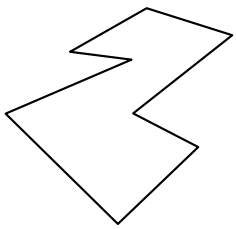

18)

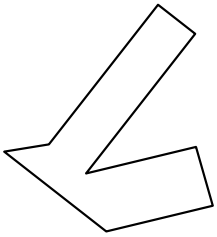

Respuestas

1. _____
2. _____
3. _____
4. _____
5. _____
6. _____
7. _____
8. _____
9. _____
10. _____
11. _____
12. _____
13. _____
14. _____
15. _____
16. _____
17. _____
18. _____
19. _____
20. _____
21.

1-10	93	87	80	73	67	60	53	47	40	33
11-15	27	20	13	7	0					

Identificando figuras irregulares

Nombre: **Clave De Respuestas**

Identificar el tipo de figura mostrada.

1)

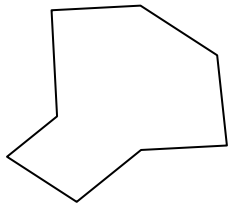

2)

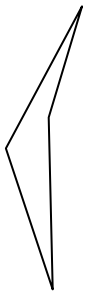

3)

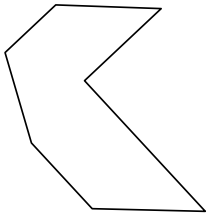

4)

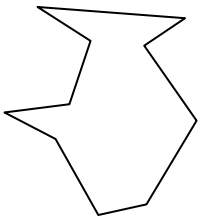

5)

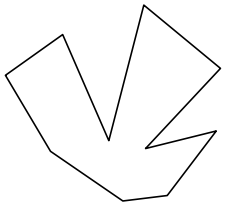

6)

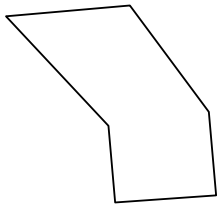

7)

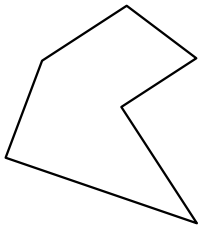

8)

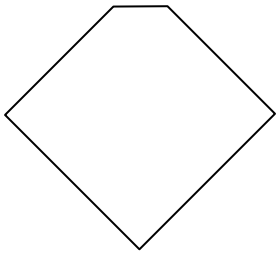

9)

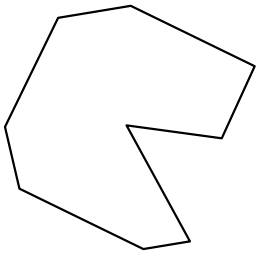

10)

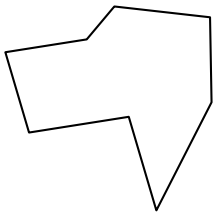

11)

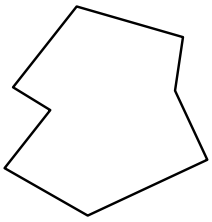

12)

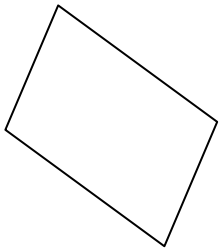

13)

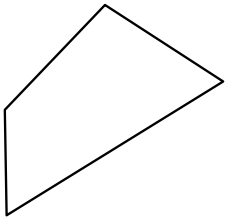

14)

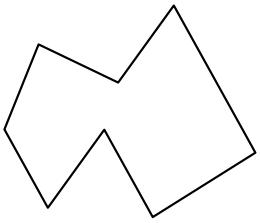

15)

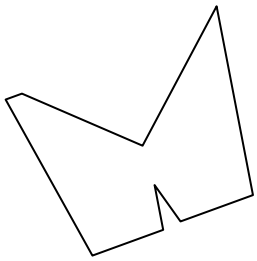

16)

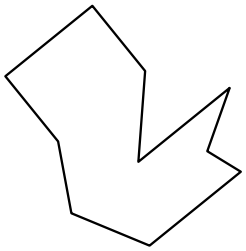

17)

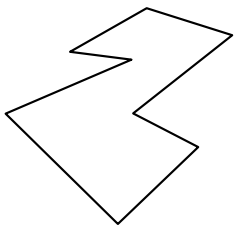

18)

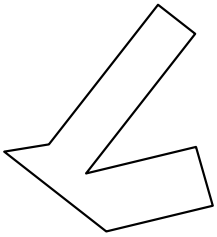

Respuestas

1. octágonos
2. cuadrilátero
3. heptágono
4. decágono
5. decágono
6. hexágono
7. hexágono
8. pentágono
9. nonagono
10. octágonos
11. octágonos
12. cuadrilátero
13. cuadrilátero
14. octágonos
15. nonagono
16. decágono
17. octágonos
18. octágonos
19. cuadrilátero
20. heptágono
21. nonagono

1-10	93	87	80	73	67	60	53	47	40	33
11-15	27	20	13	7	0					