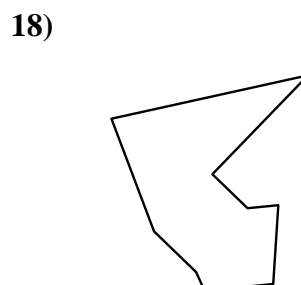
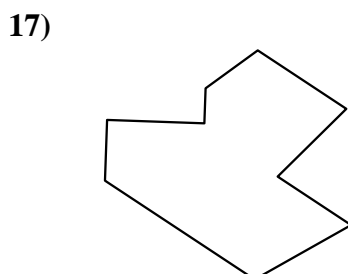
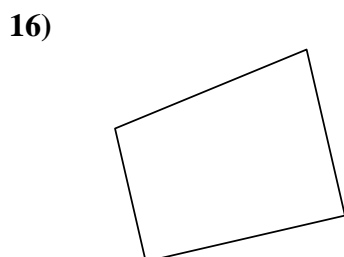

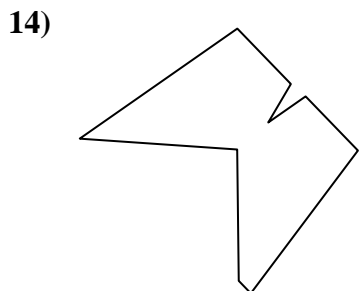

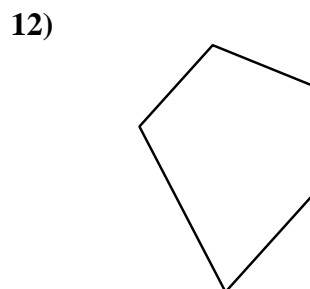
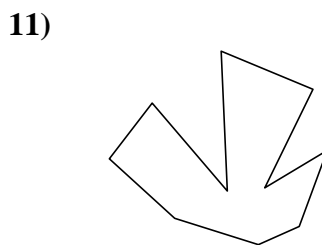
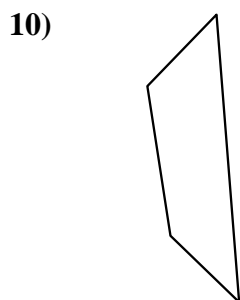
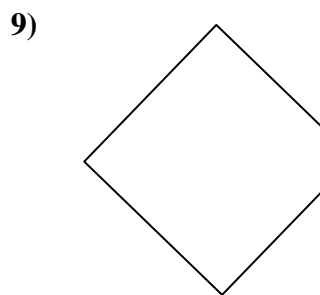
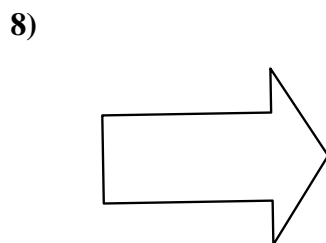
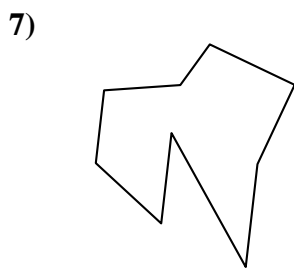
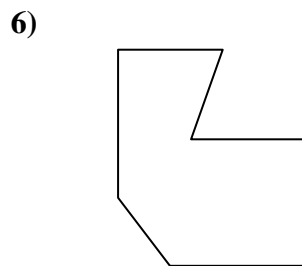
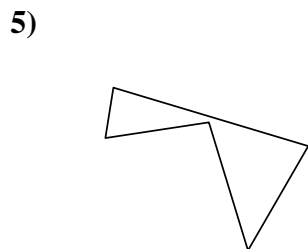
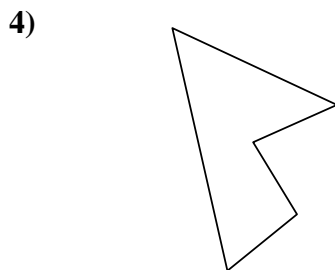
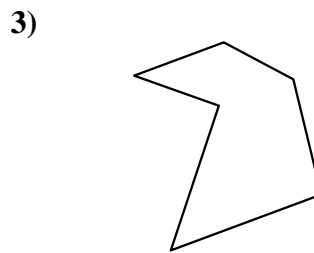






Identificar el tipo de figura mostrada.

**Respuestas**



1. \_\_\_\_\_

2. \_\_\_\_\_

3. \_\_\_\_\_

4. \_\_\_\_\_

5. \_\_\_\_\_

6. \_\_\_\_\_

7. \_\_\_\_\_

8. \_\_\_\_\_

9. \_\_\_\_\_

10. \_\_\_\_\_

11. \_\_\_\_\_

12. \_\_\_\_\_

13. \_\_\_\_\_

14. \_\_\_\_\_

15. \_\_\_\_\_

16. \_\_\_\_\_

17. \_\_\_\_\_

18. \_\_\_\_\_

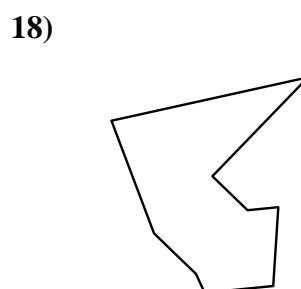
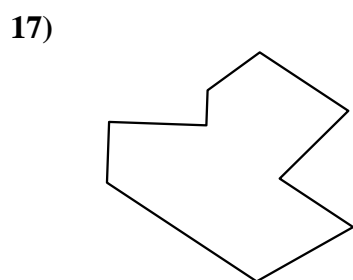
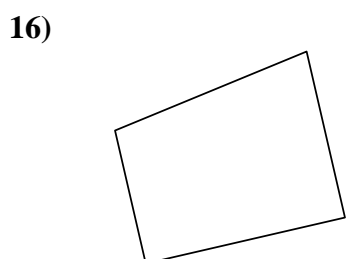

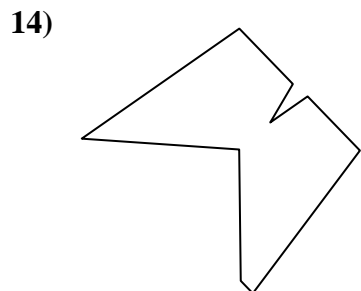

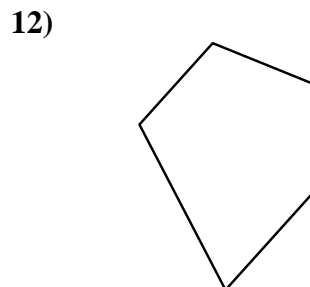
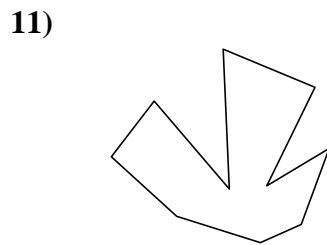
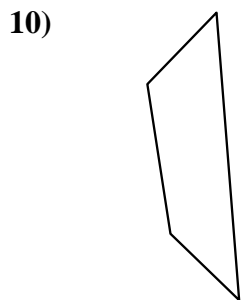
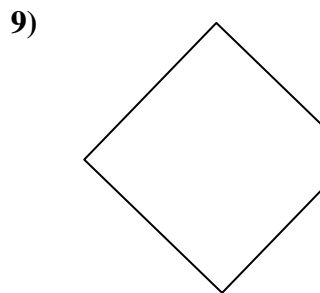
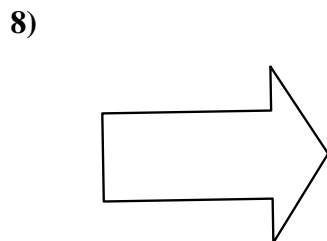
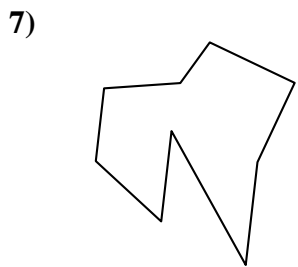
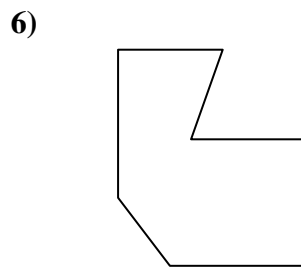
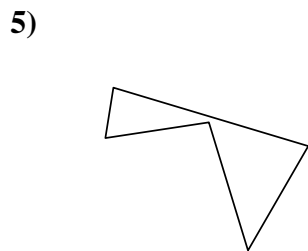
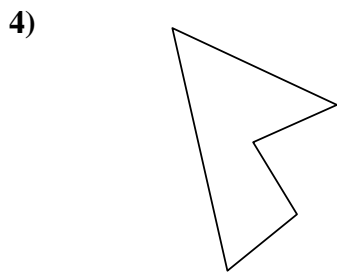
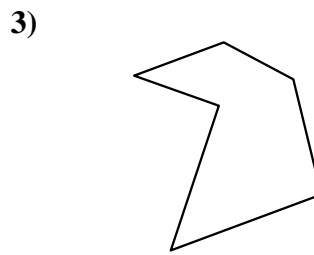

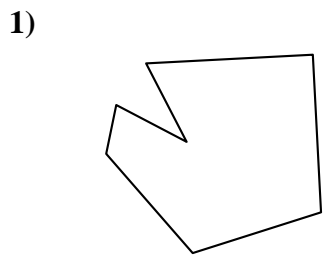
19. \_\_\_\_\_

20. \_\_\_\_\_

21. \_\_\_\_\_



Identificar el tipo de figura mostrada.



**Respuestas**

1. heptágono

2. decágono

3. hexágono

4. pentágono

5. pentágono

6. heptágono

7. nonagono

8. heptágono

9. pentágono

10. cuadrilátero

11. decágono

12. pentágono

13. pentágono

14. nonagono

15. octágonos

16. cuadrilátero

17. nonagono

18. nonagono

19. octágonos

20. cuadrilátero

21. octágonos