Creación de relojes Nombre:

Dibuje la manecilla de las horas y los minutos en el reloj para que represente la hora mostrada.

1) 3:45

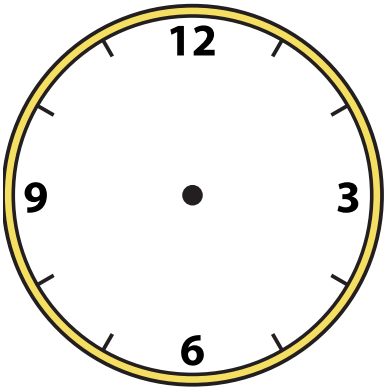

2) 5:30

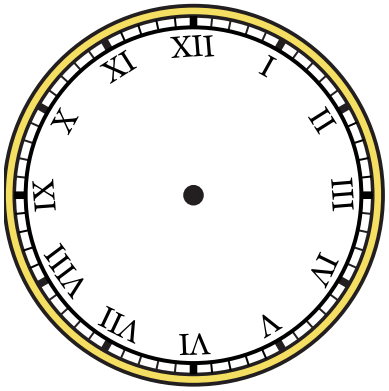

3) 5:45

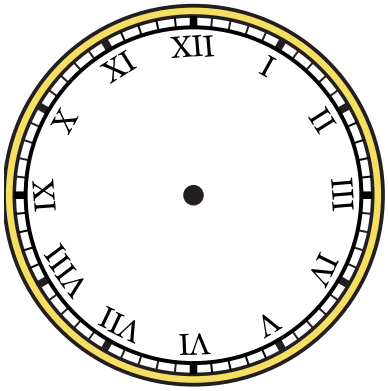

4) 5:00

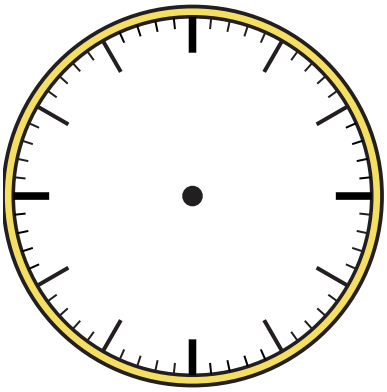

5)

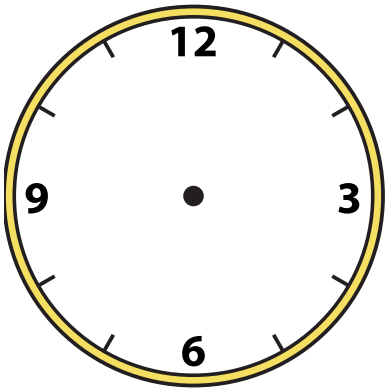

12:30

6) 4:00

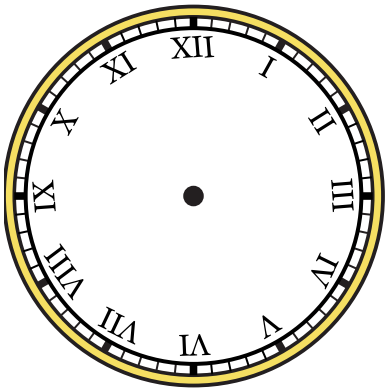

7) 8:00

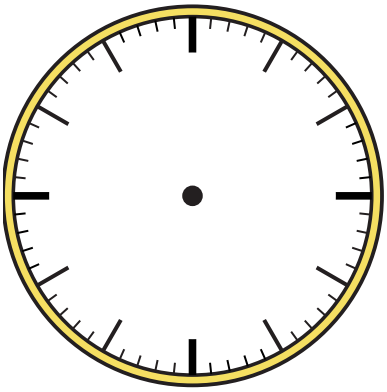

8)

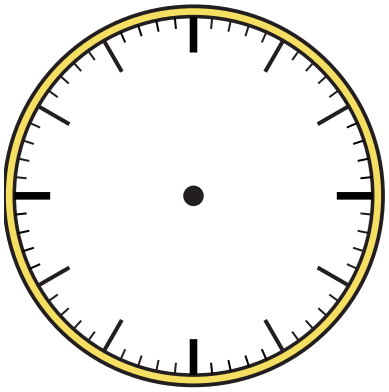

12:45

9) 6:30

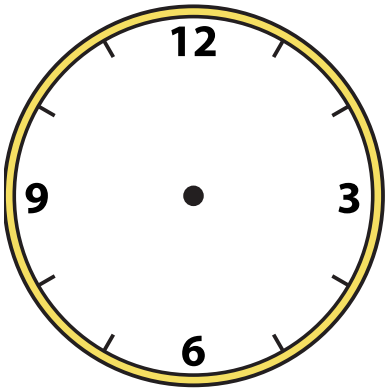

1-9	89	78	67	56	44	33	22	11	0

Dibuje la manecilla de las horas y los minutos en el reloj para que represente la hora mostrada.

1) 3:45

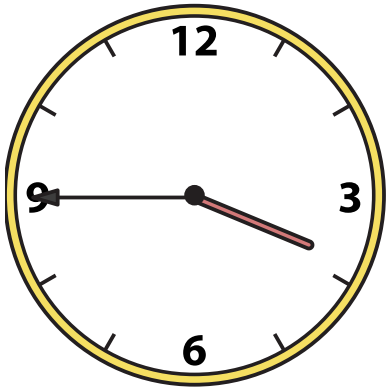

2) 5:30

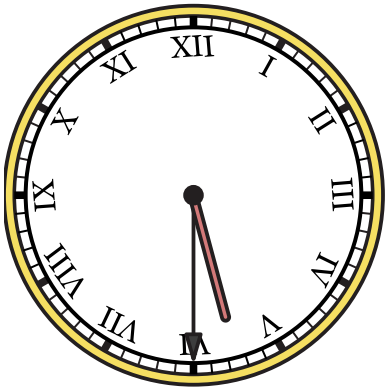

3) 5:45

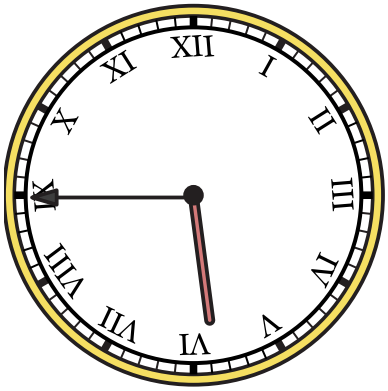

4) 5:00

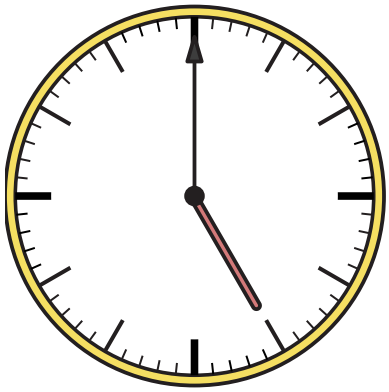

5)

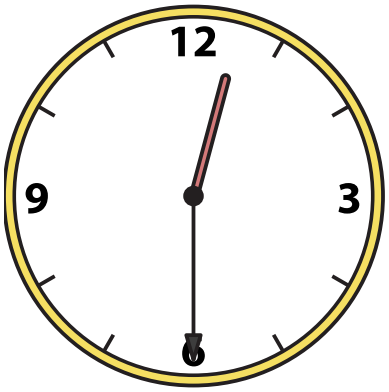

12:30

6) 4:00

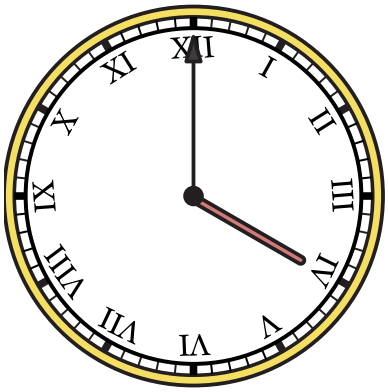

7) 8:00

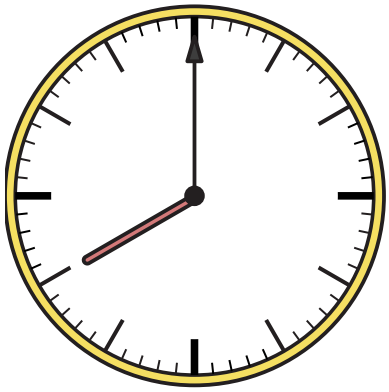

8)

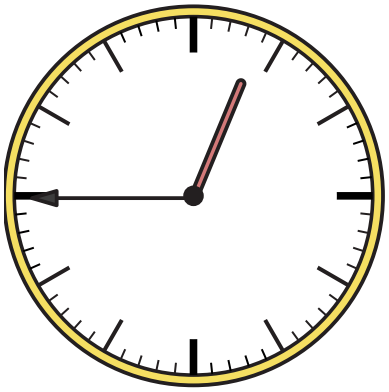

12:45

9) 6:30

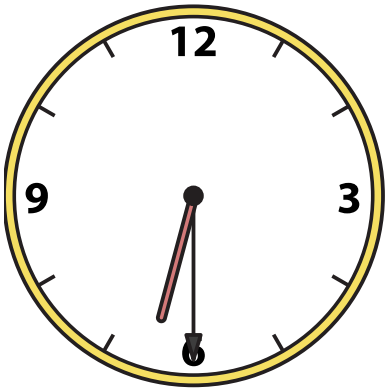

1-9	89	78	67	56	44	33	22	11	0