**Dibuje la manecilla de las horas y los minutos en el reloj para que represente la hora mostrada.**

**1)**

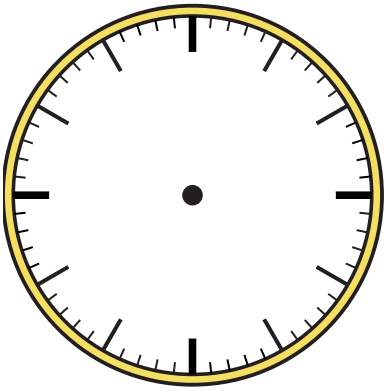

11:30

**2)** 7:45

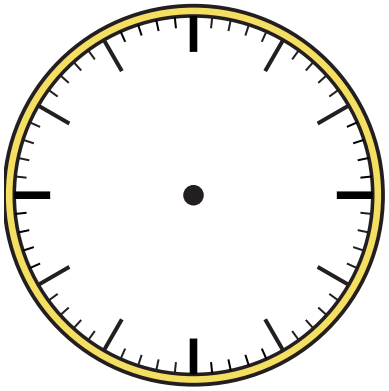

**3)** 8:00

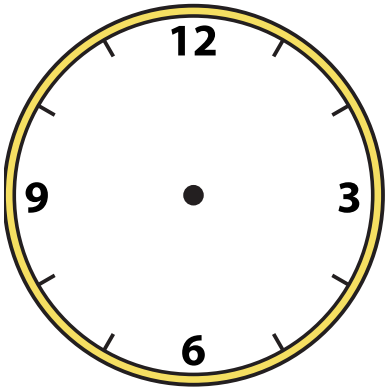


**4)**

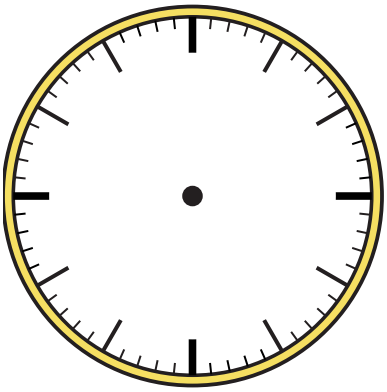

10:15

**5)** 8:45

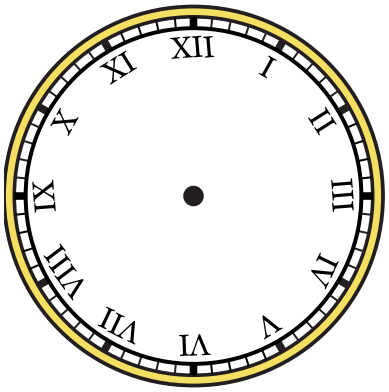


**6)** 2:00

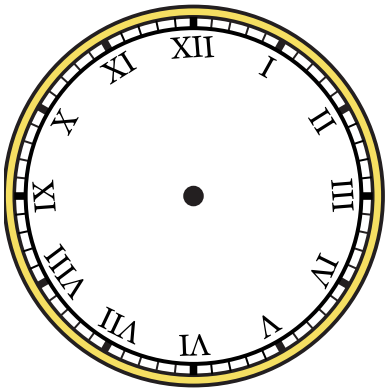


**7)**

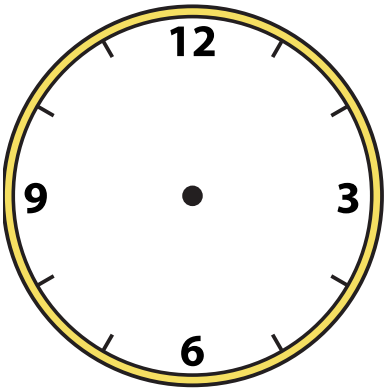

12:30

**8)**

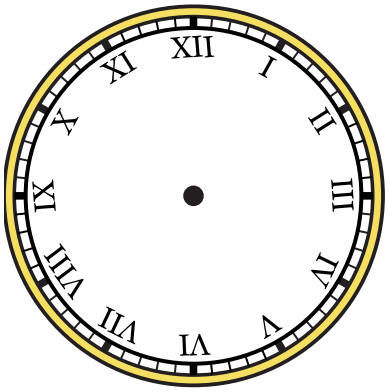

12:15

**9)**

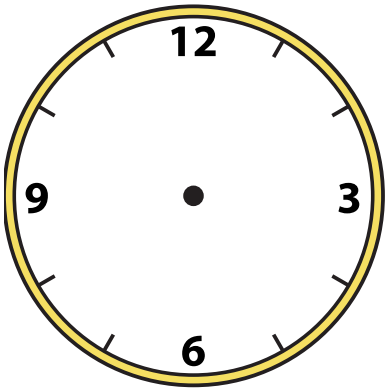

12:00

| 1-9 | 89 | 78 | 67 | 56 | 44 | 33 | 22 | 11 | 0 |
|---|---|---|---|---|---|---|---|---|---|

**Dibuje la manecilla de las horas y los minutos en el reloj para que represente la hora mostrada.**

**1)**

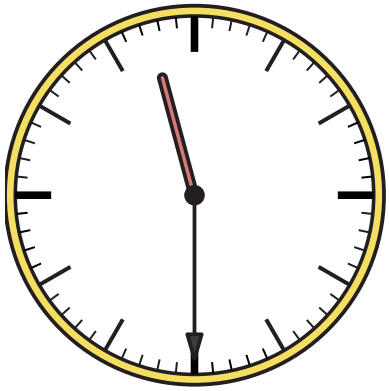

11:30

**2)** 7:45

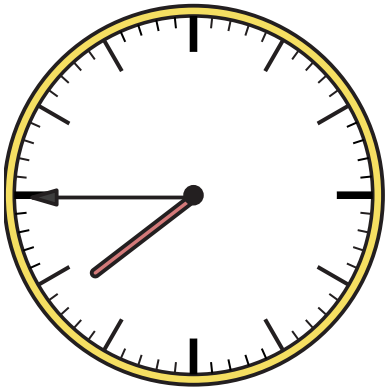

**3)** 8:00

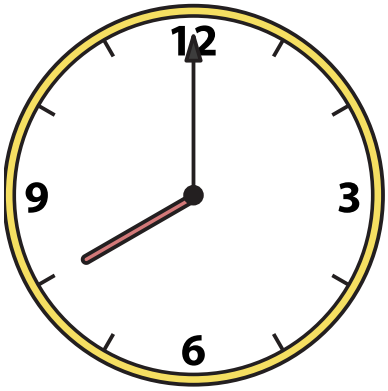


**4)**

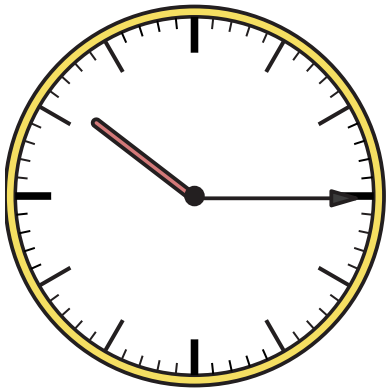

10:15

**5)** 8:45

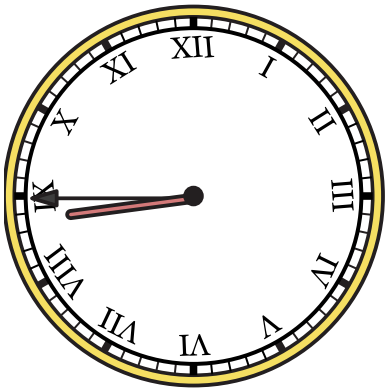


**6)** 2:00

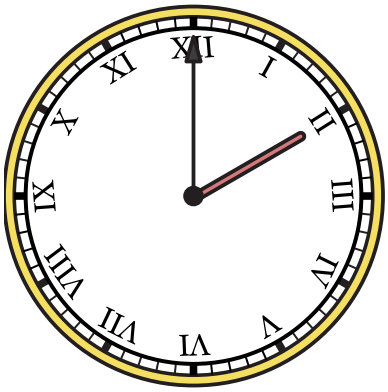


**7)**

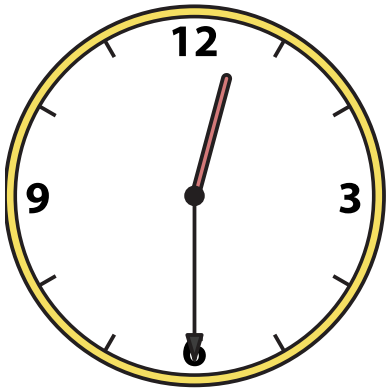

12:30

**8)**

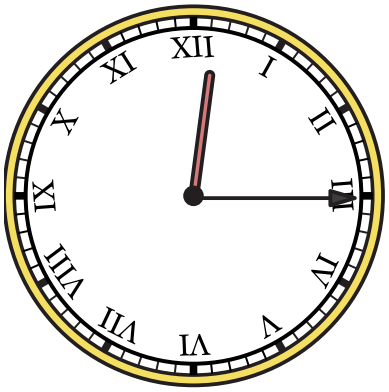

12:15

**9)**

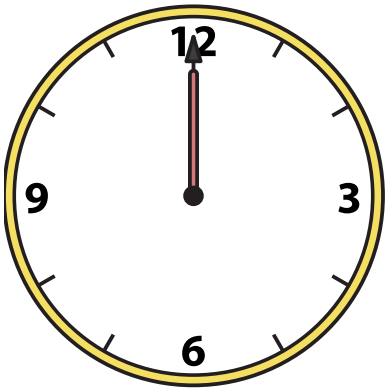

12:00

| 1-9 | 89 | 78 | 67 | 56 | 44 | 33 | 22 | 11 | 0 |
|---|---|---|---|---|---|---|---|---|---|