Creación de relojes Nombre:

Dibuje la manecilla de las horas y los minutos en el reloj para que represente la hora mostrada.

1) 6:45

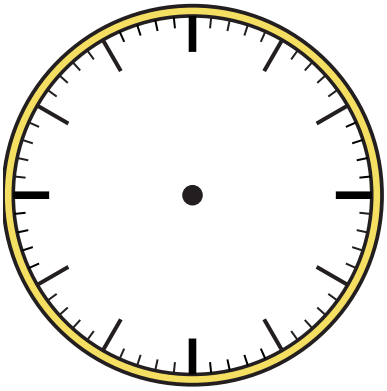

2)

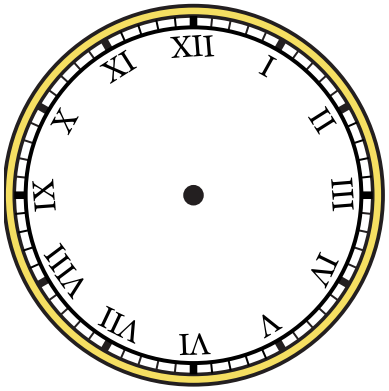

11:30

3)

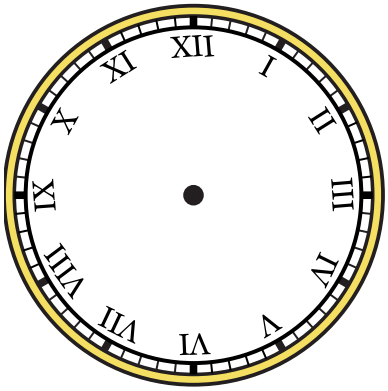

12:00

4) 9:45

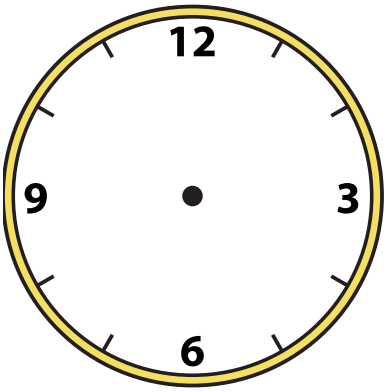

5)

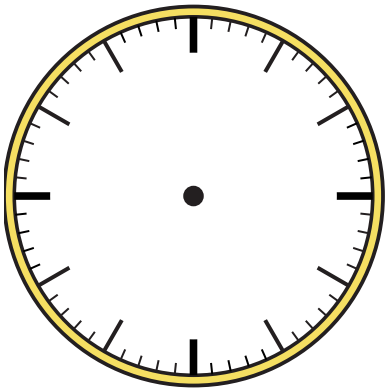

12:00

6) 1:45

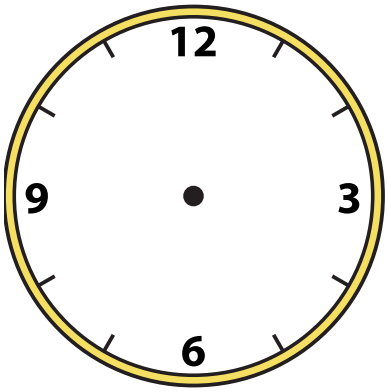

7)

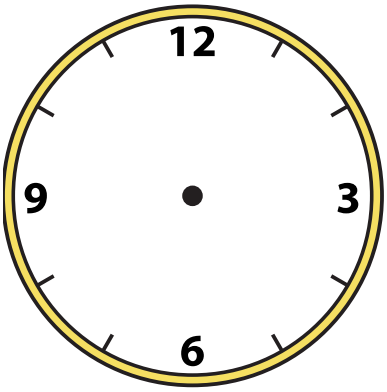

10:15

8) 3:15

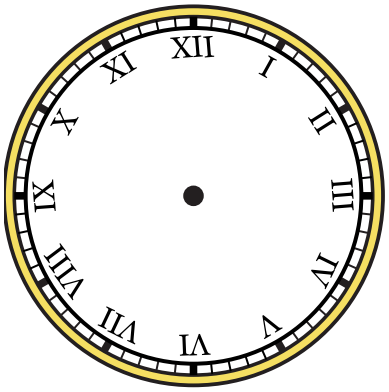

9)

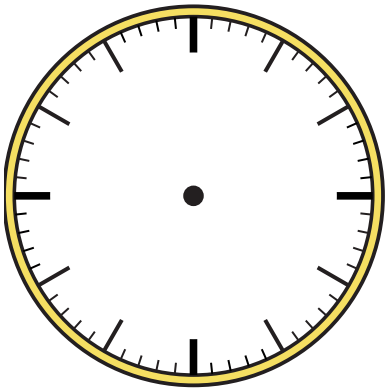

11:15

1-9	89	78	67	56	44	33	22	11	0

Dibuje la manecilla de las horas y los minutos en el reloj para que represente la hora mostrada.

1) 6:45

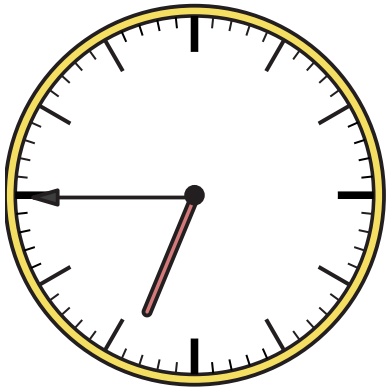

2)

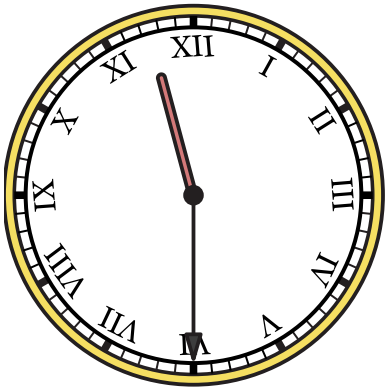

11:30

3)

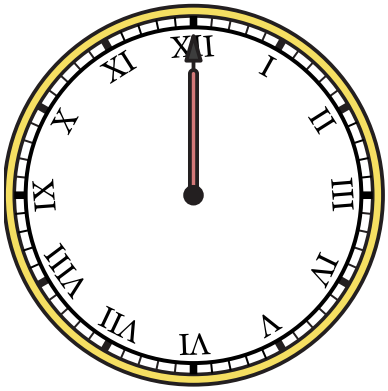

12:00

4) 9:45

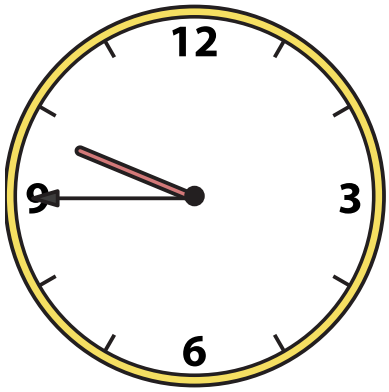

5)

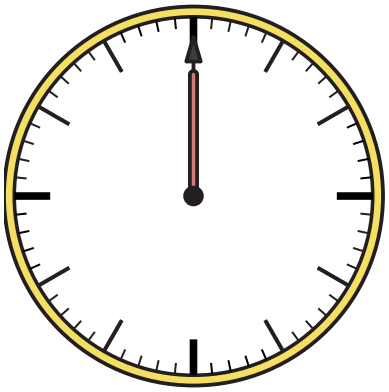

12:00

6) 1:45

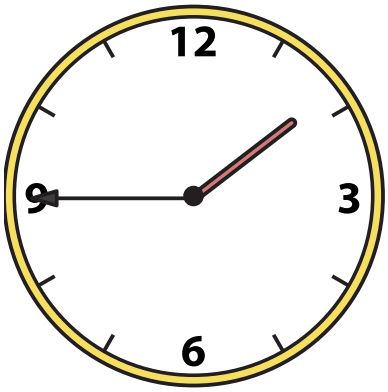

7)

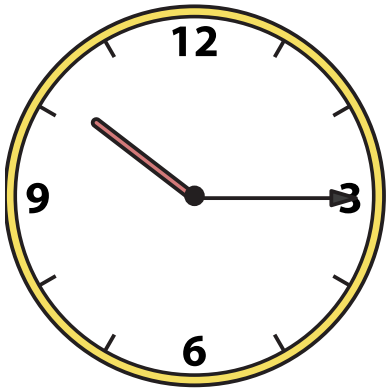

10:15

8) 3:15

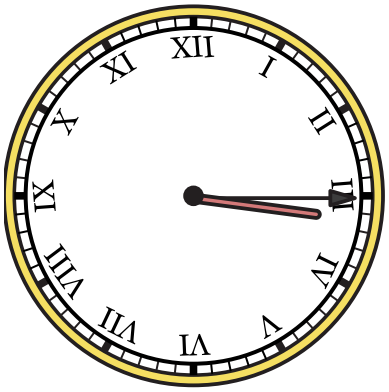

9)

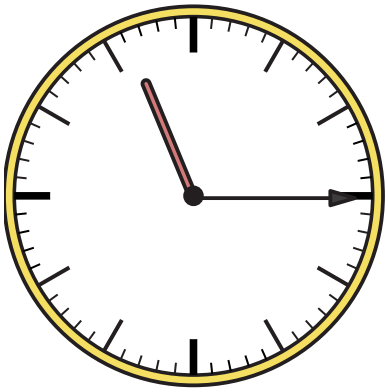

11:15

1-9	89	78	67	56	44	33	22	11	0