Creación de relojes Nombre:

Dibuje la manecilla de las horas y los minutos en el reloj para que represente la hora mostrada.

1) 3:30

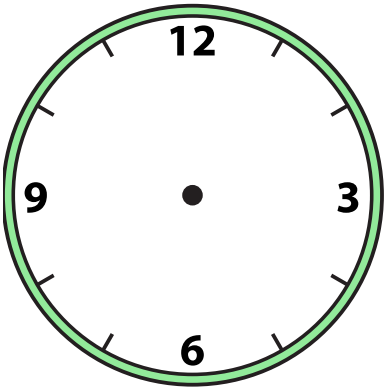

2) 5:30

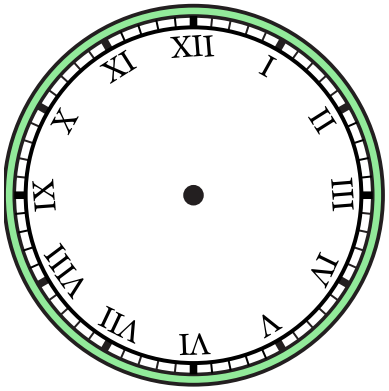

3) 3:00

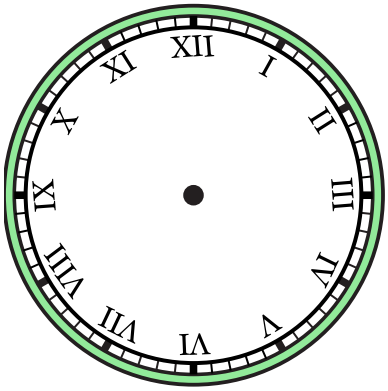

4) 7:00

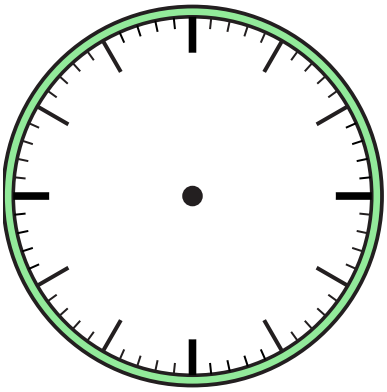

5)

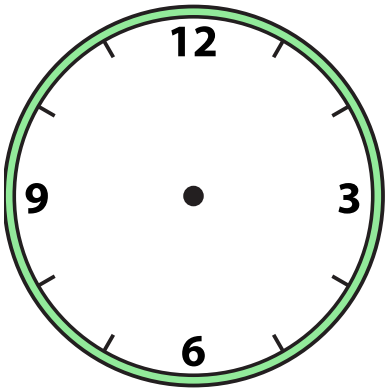

12:30

6) 4:30

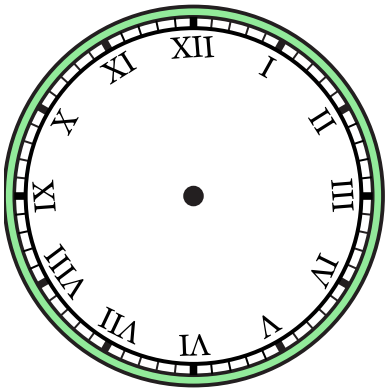

7) 5:00

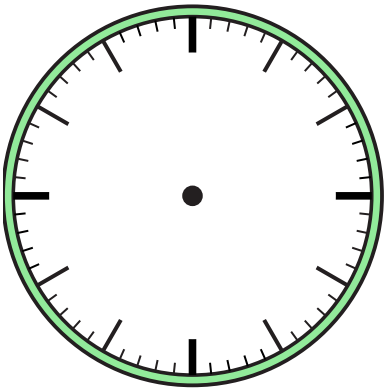

8) 9:00

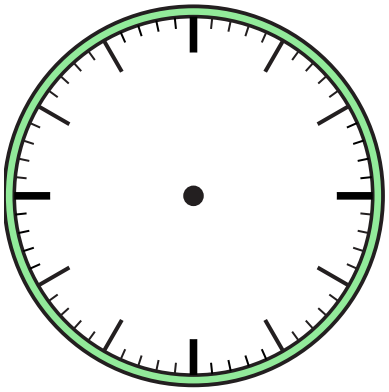

9) 6:30

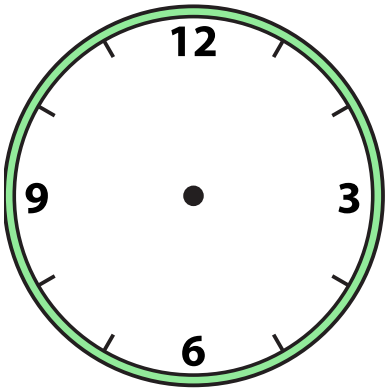

1-9	89	78	67	56	44	33	22	11	0

Dibuje la manecilla de las horas y los minutos en el reloj para que represente la hora mostrada.

1) 3:30

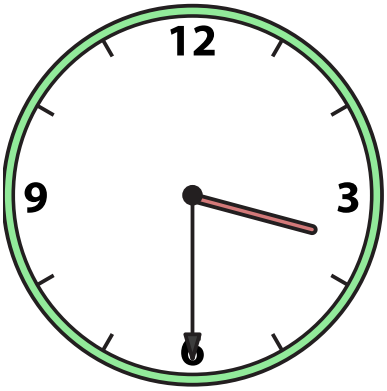

2) 5:30

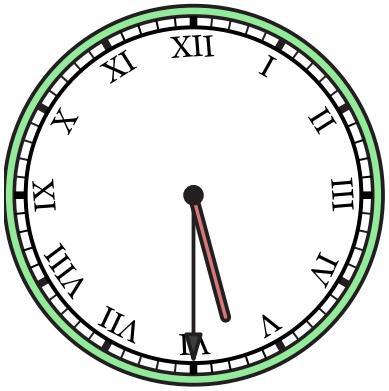

3) 3:00

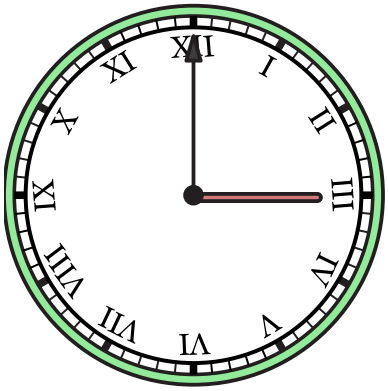

4) 7:00

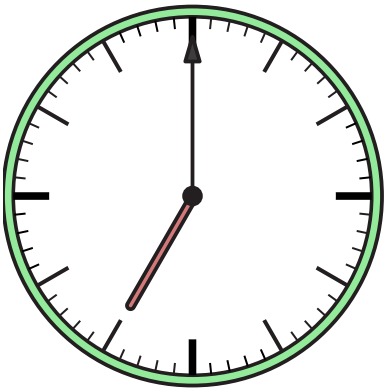

5)

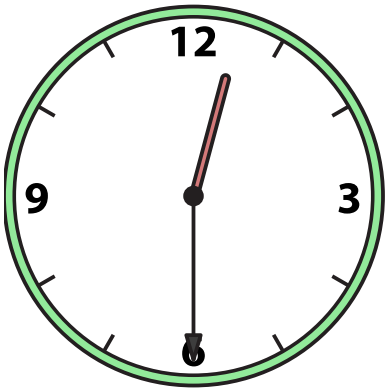

12:30

6) 4:30

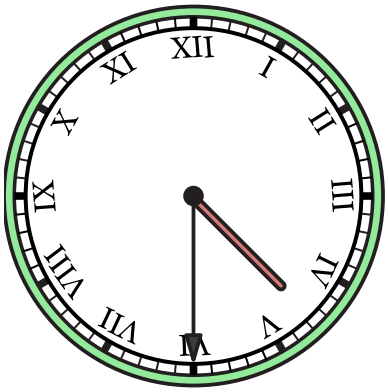

7) 5:00

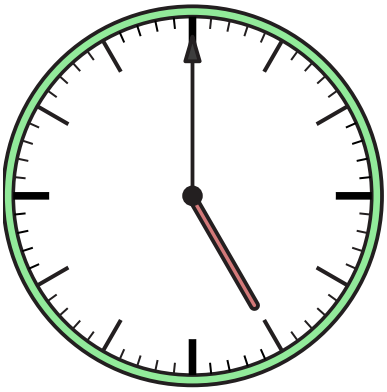

8) 9:00

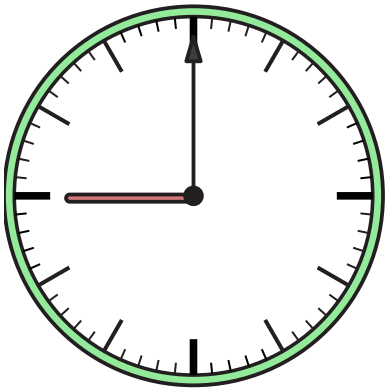

9) 6:30

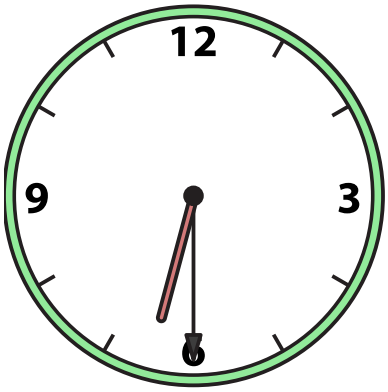

1-9	89	78	67	56	44	33	22	11	0