Dibuje la manecilla de las horas y los minutos en el reloj para que represente la hora mostrada.

1)

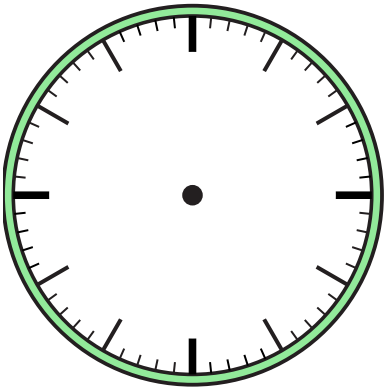

11:30

2) 7:00

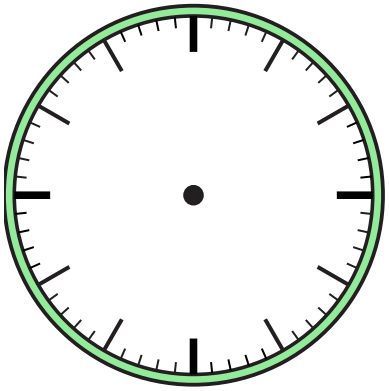

3) 8:00

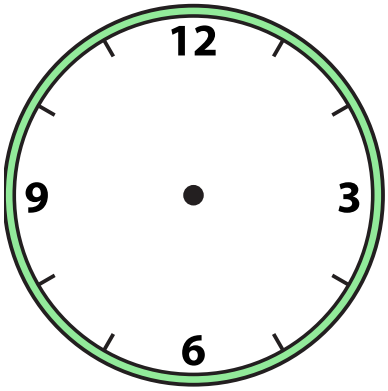

4)

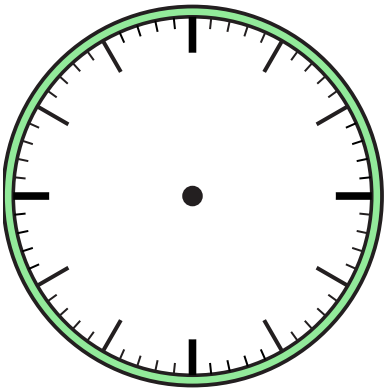

10:00

5) 2:30

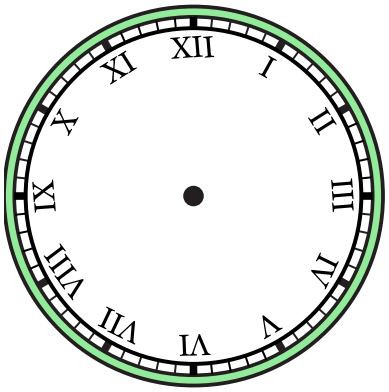

6) 2:00

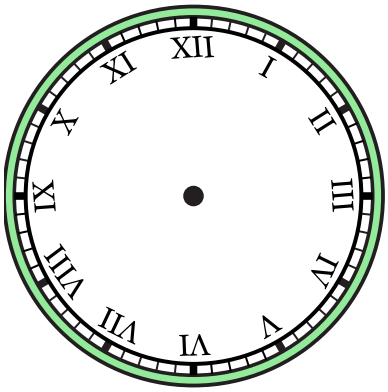

7)

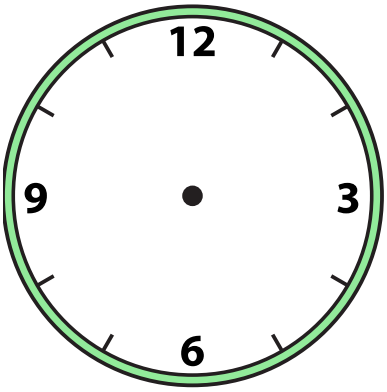

12:30

8) 4:00

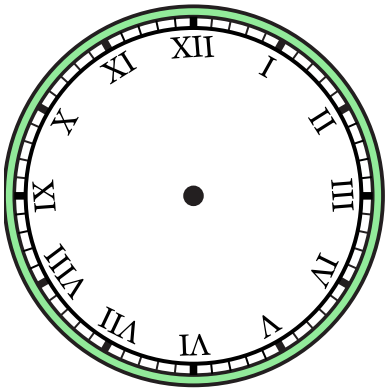

9)

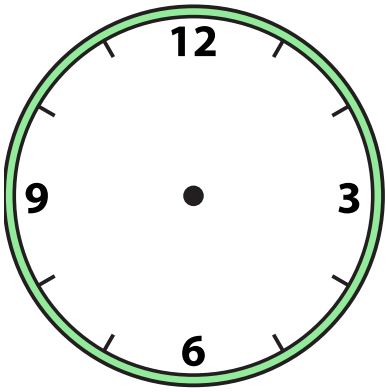

12:30

1-9	89	78	67	56	44	33	22	11	0

Dibuje la manecilla de las horas y los minutos en el reloj para que represente la hora mostrada.

1)

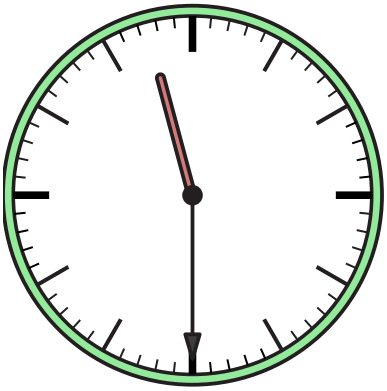

11:30

2) 7:00

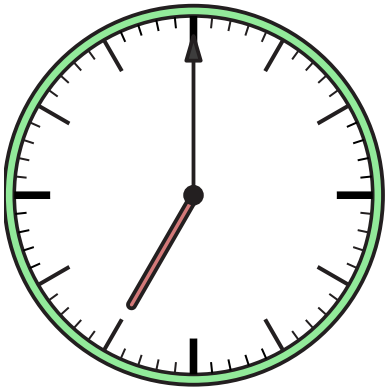

3) 8:00

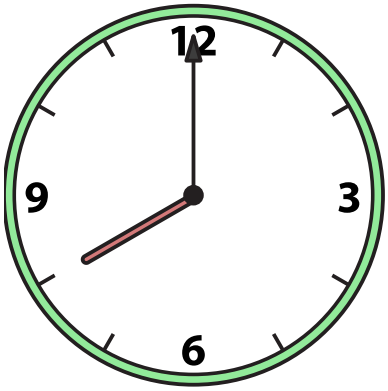

4)

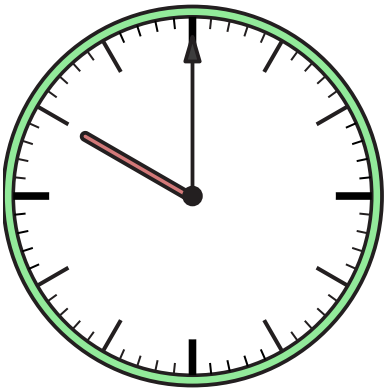

10:00

5) 2:30

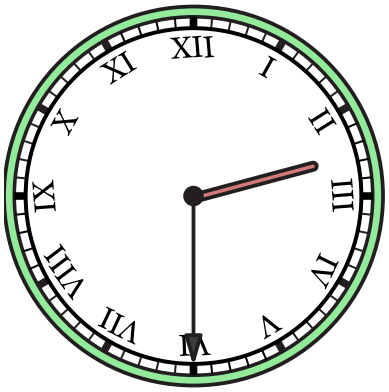

6) 2:00

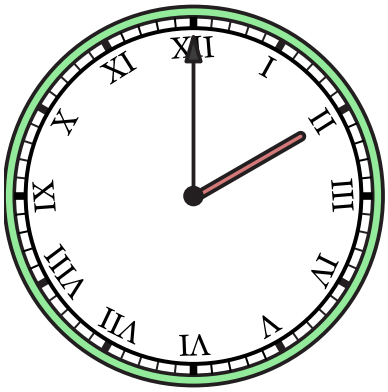

7)

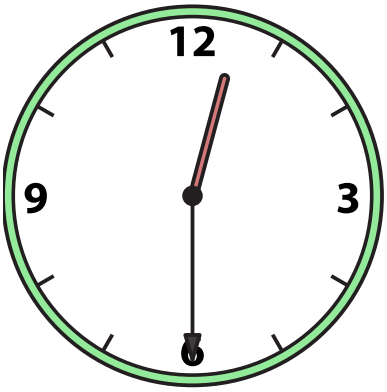

12:30

8) 4:00

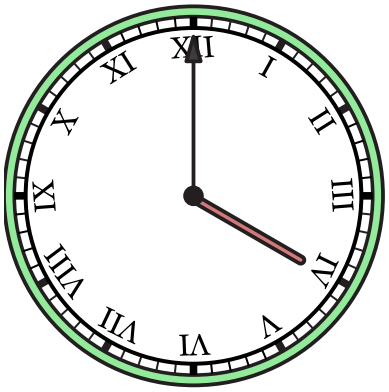

9)

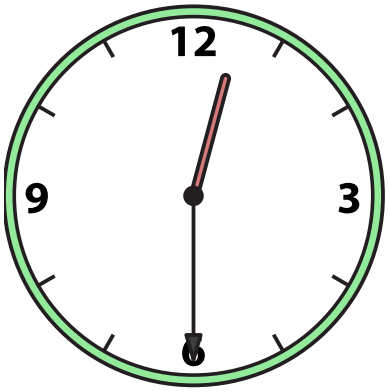

12:30

1-9	89	78	67	56	44	33	22	11	0