Creación de relojes Nombre:

Dibuje la manecilla de las horas y los minutos en el reloj para que represente la hora mostrada.

1)

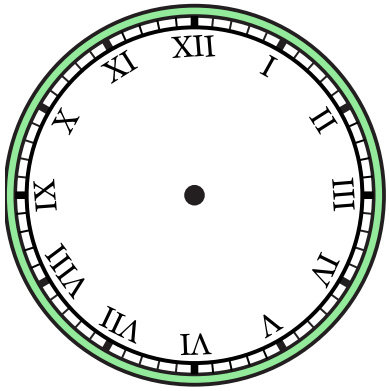

10:00

2) 1:30

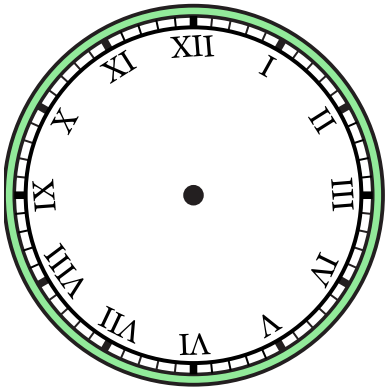

3) 6:30

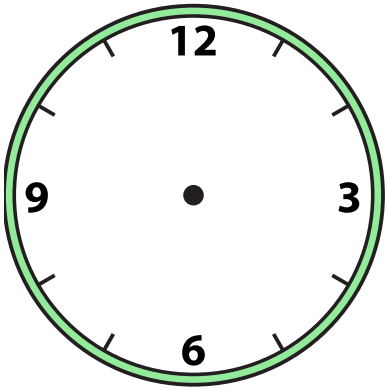

4) 5:00

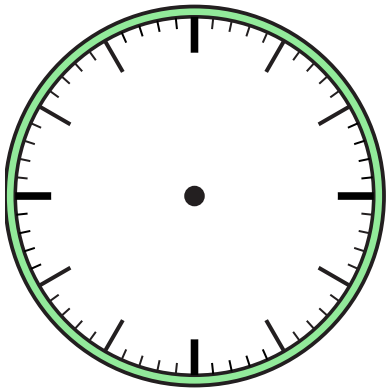

5) 7:30

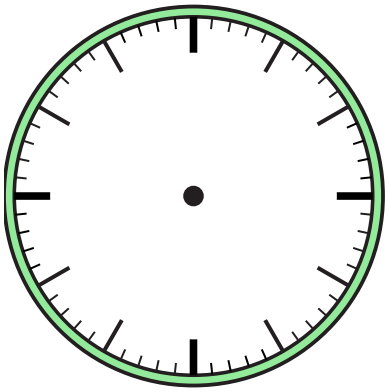

6) 2:30

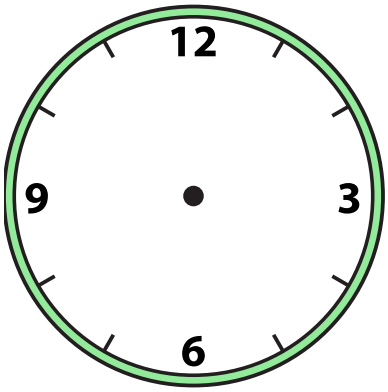

7)

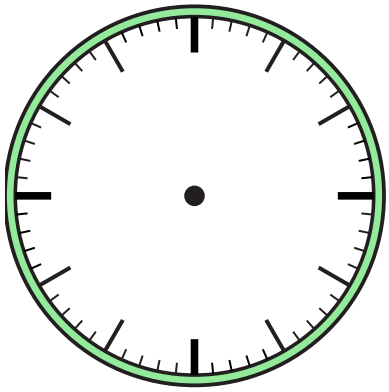

11:00

8)

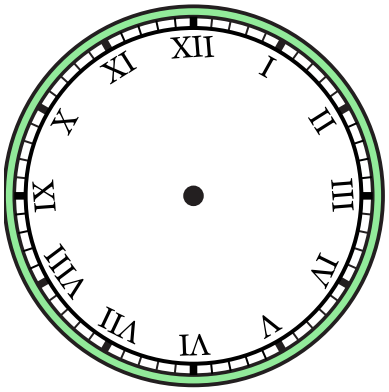

12:30

9) 9:00

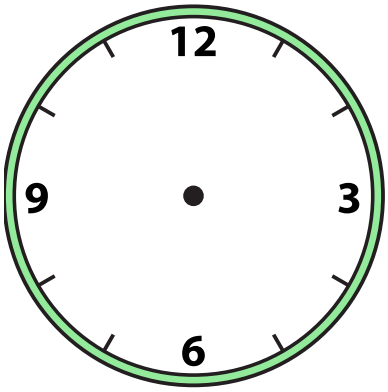

1-9	89	78	67	56	44	33	22	11	0

Dibuje la manecilla de las horas y los minutos en el reloj para que represente la hora mostrada.

1)

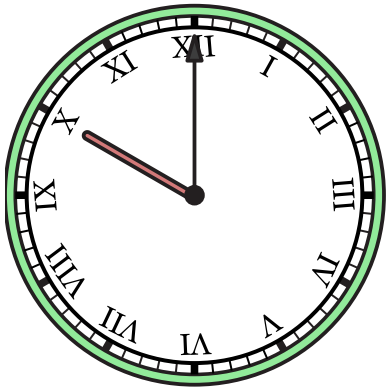

10:00

2) 1:30

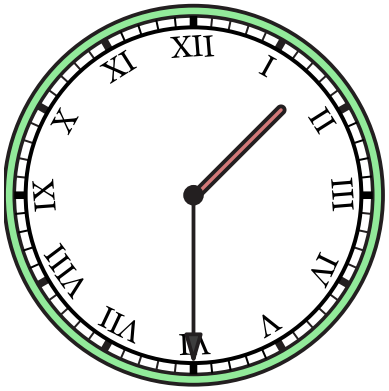

3) 6:30

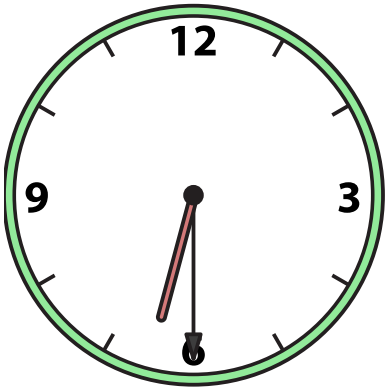

4) 5:00

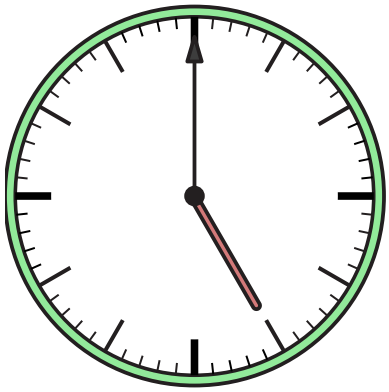

5) 7:30

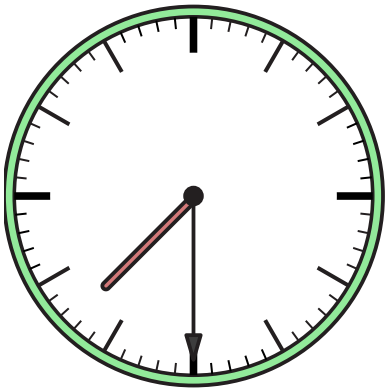

6) 2:30

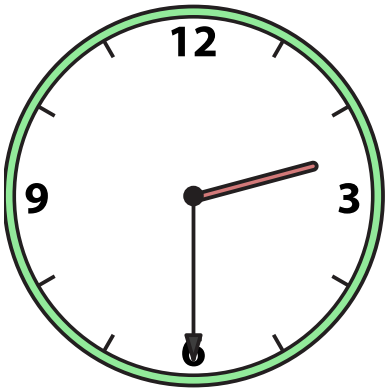

7)

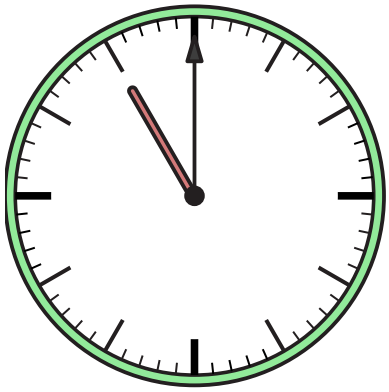

11:00

8)

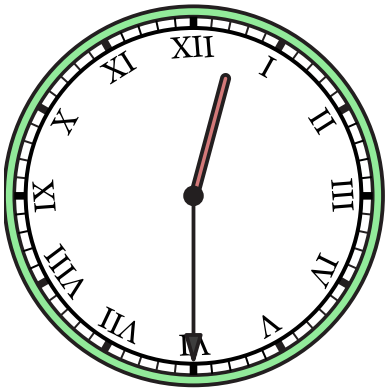

12:30

9) 9:00

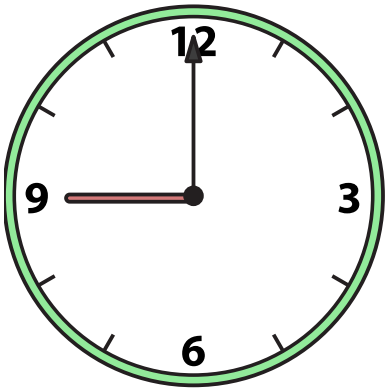

1-9	89	78	67	56	44	33	22	11	0