Creación de relojes Nombre:

Dibuje la manecilla de las horas y los minutos en el reloj para que represente la hora mostrada.

1)

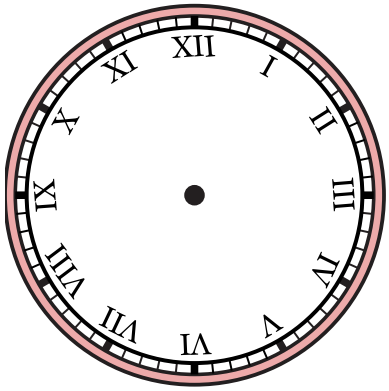

10:21

2) 1:48

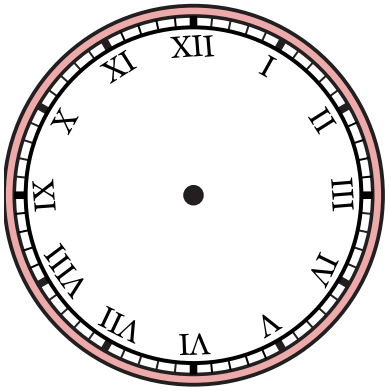

3) 6:36

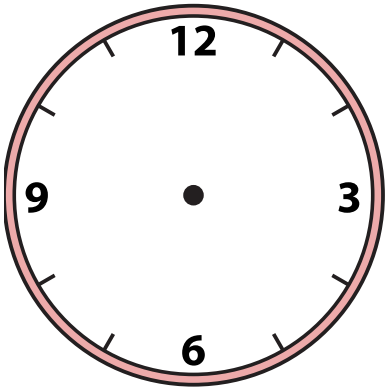

4) 5:25

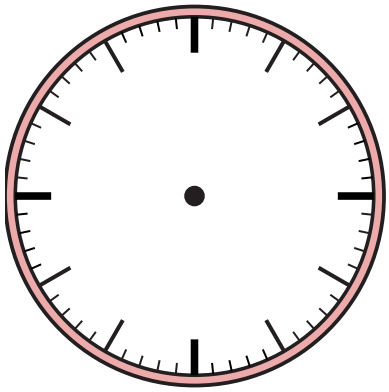

5) 7:48

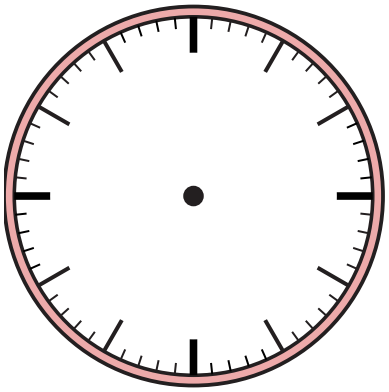

6)

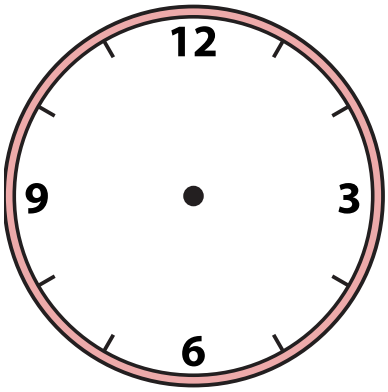

10:14

7)

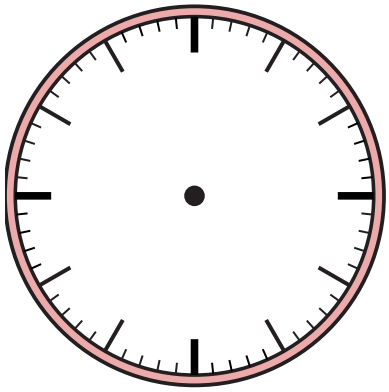

10:27

8)

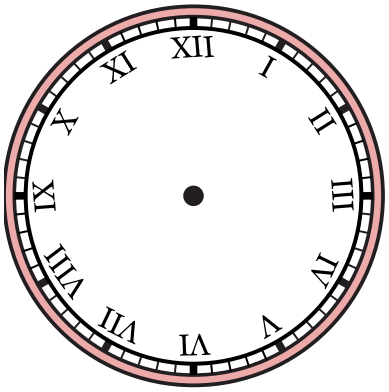

12:51

9) 9:10

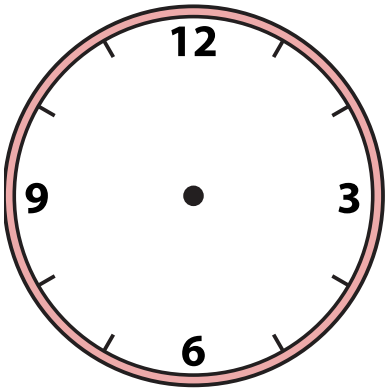

1-9	89	78	67	56	44	33	22	11	0

Dibuje la manecilla de las horas y los minutos en el reloj para que represente la hora mostrada.

1)

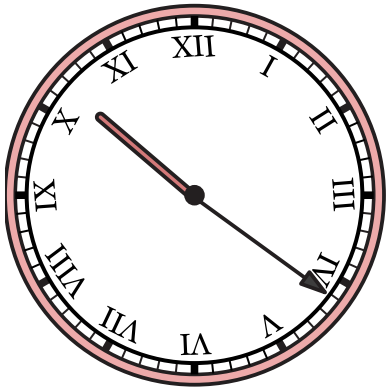

10:21

2) 1:48

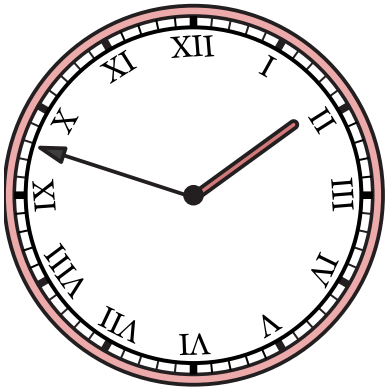

3) 6:36

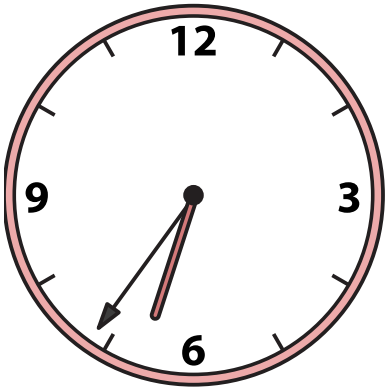

4) 5:25

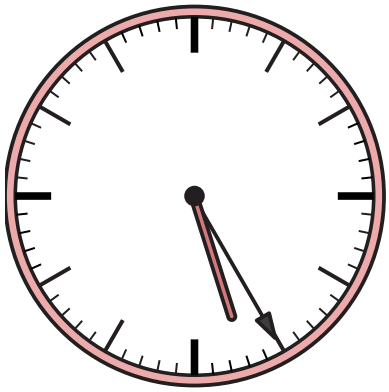

5) 7:48

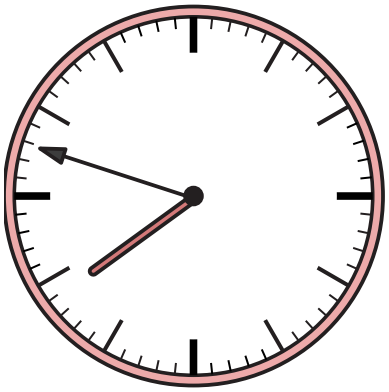

6)

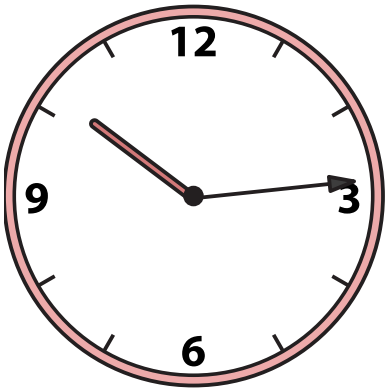

10:14

7)

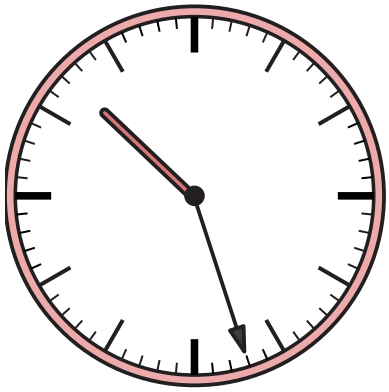

10:27

8)

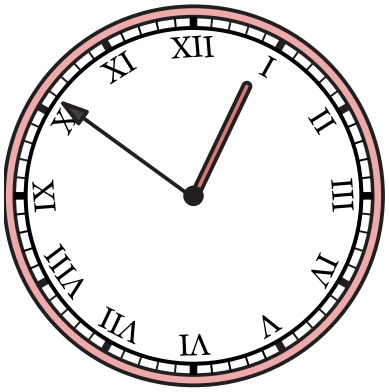

12:51

9) 9:10

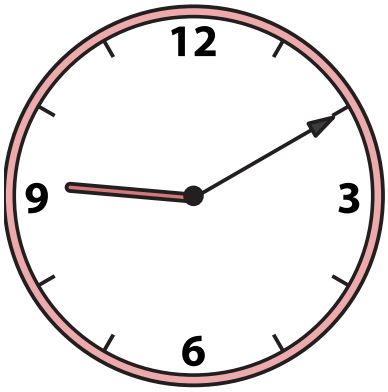

1-9	89	78	67	56	44	33	22	11	0