Dibuje la manecilla de las horas y los minutos en el reloj para que represente la hora mostrada.

1)

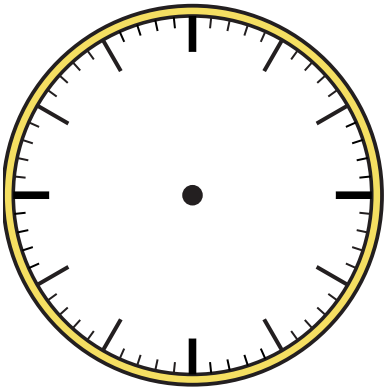

11:55

2) 7:15

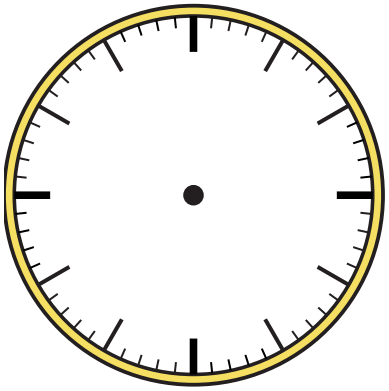

3) 8:15

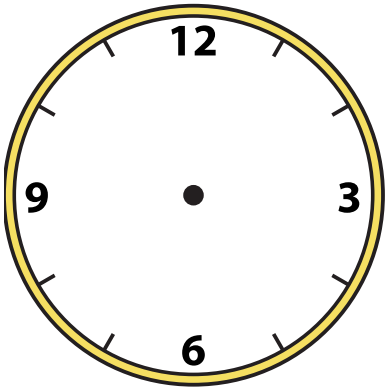

4)

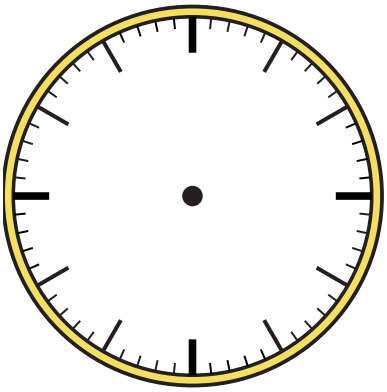

10:15

5) 8:25

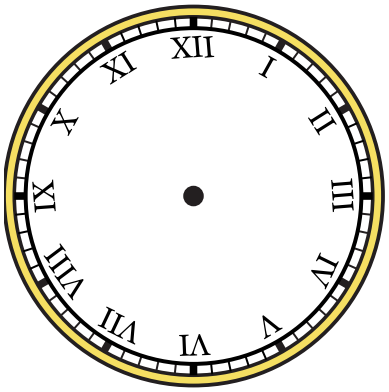

6) 2:05

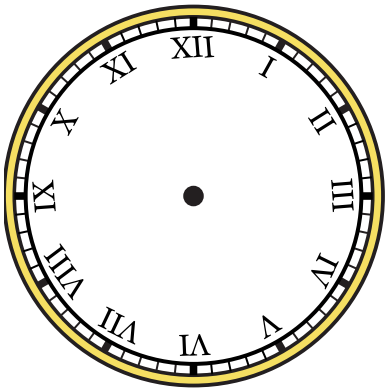

7)

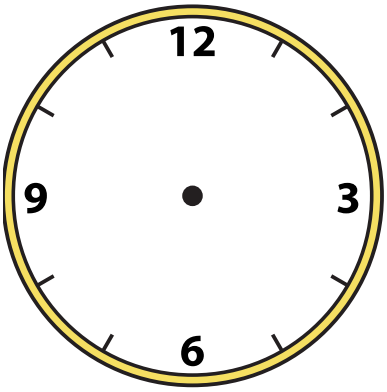

12:40

8) 4:15

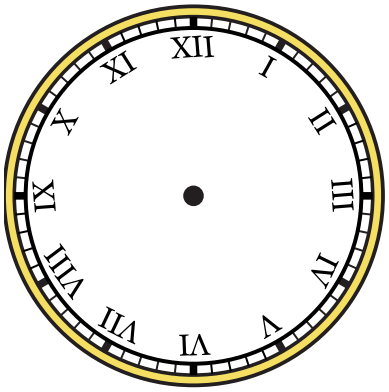

9)

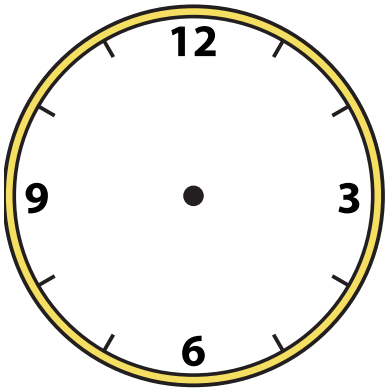

12:50

1-9	89	78	67	56	44	33	22	11	0

Dibuje la manecilla de las horas y los minutos en el reloj para que represente la hora mostrada.

1)

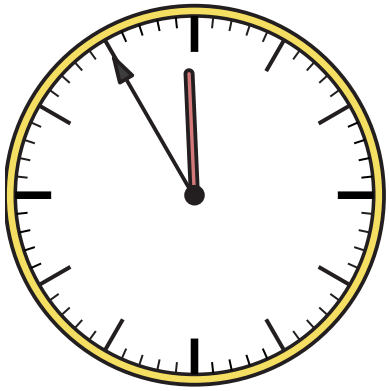

11:55

2) 7:15

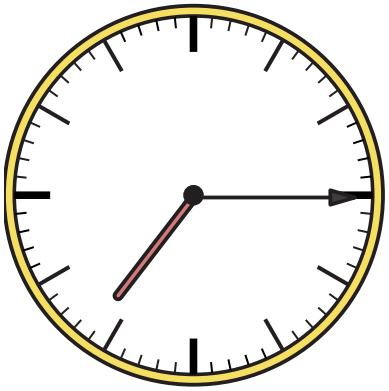

3) 8:15

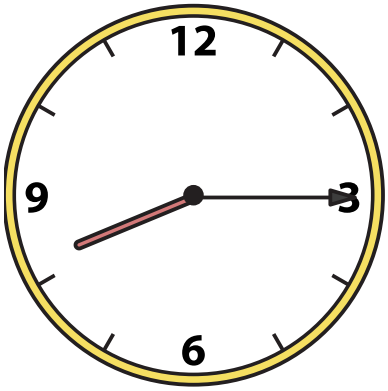

4)

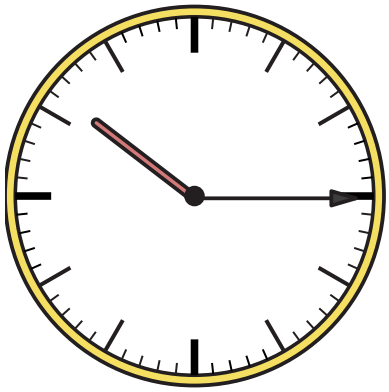

10:15

5) 8:25

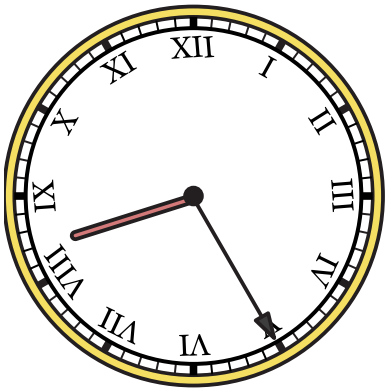

6) 2:05

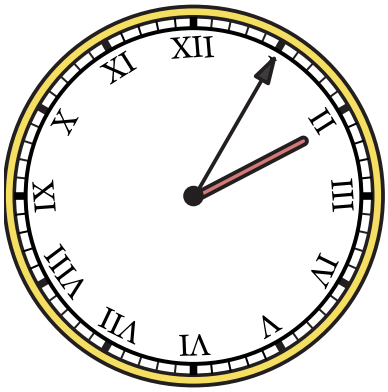

7)

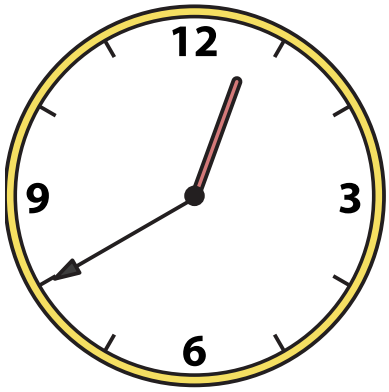

12:40

8) 4:15

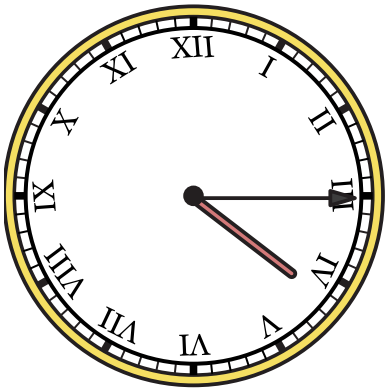

9)

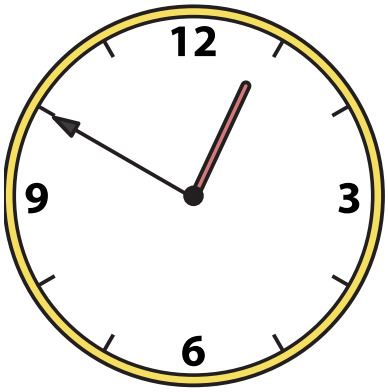

12:50

1-9	89	78	67	56	44	33	22	11	0