**Dibuje la manecilla de las horas y los minutos en el reloj para que represente la hora mostrada.**

**1)** 2:55

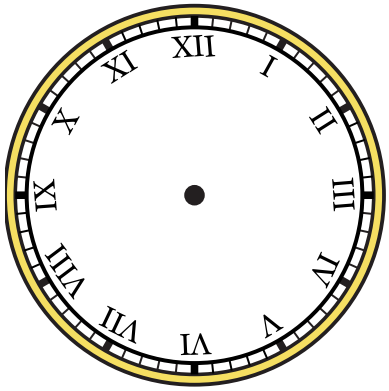


**2)** 2:20

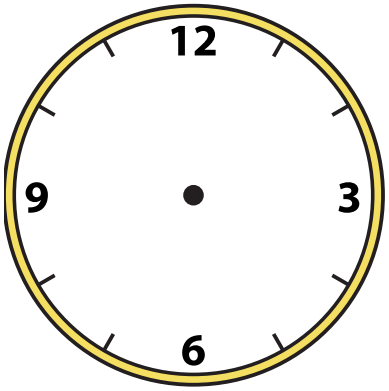


**3)** 8:00

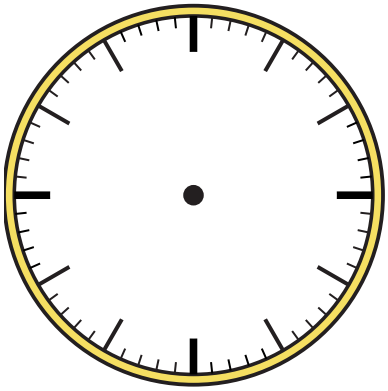

**4)** 4:25

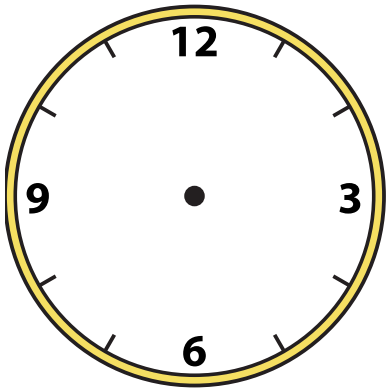


**5)**

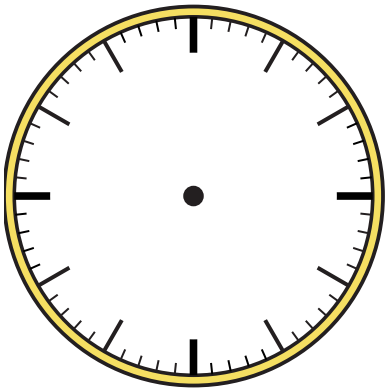

10:50

**6)**

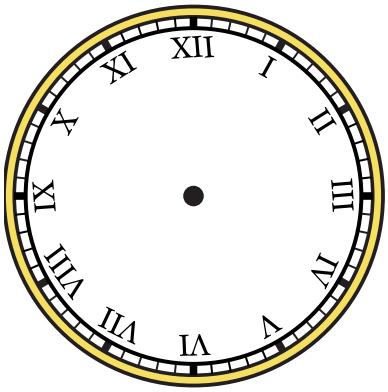

11:20

**7)** 4:20

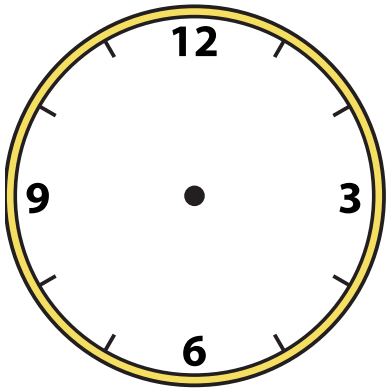


**8)** 5:40

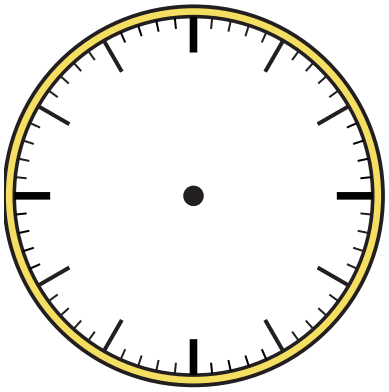

**9)**

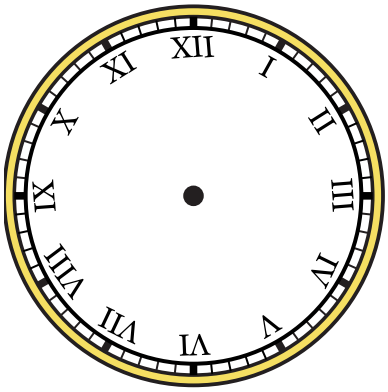

12:25

| 1-9 | 89 | 78 | 67 | 56 | 44 | 33 | 22 | 11 | 0 |
|---|---|---|---|---|---|---|---|---|---|

**Dibuje la manecilla de las horas y los minutos en el reloj para que represente la hora mostrada.**

**1)** 2:55

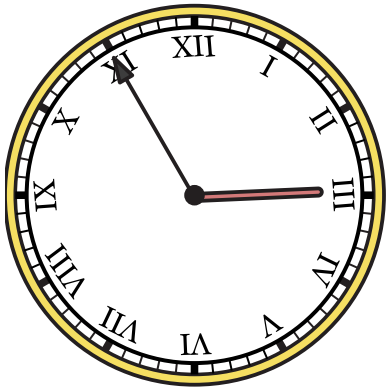


**2)** 2:20

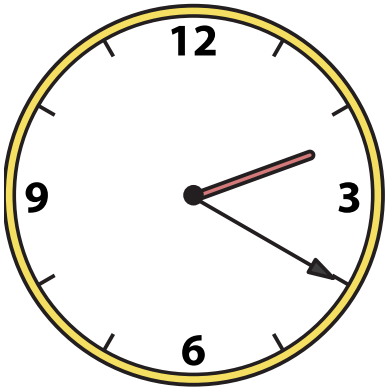


**3)** 8:00

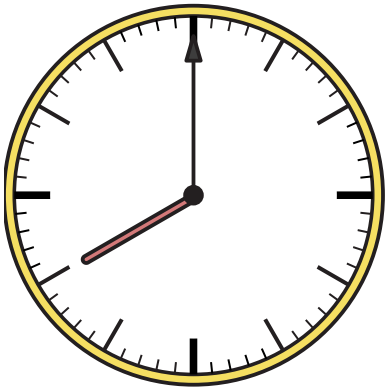

**4)** 4:25

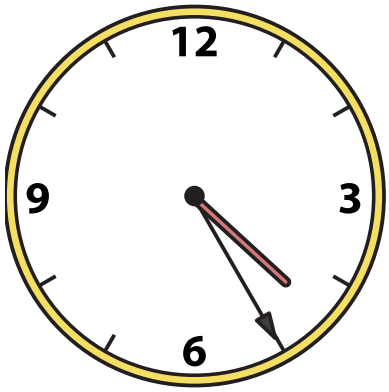


**5)**

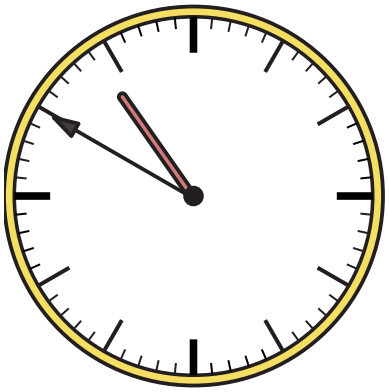

10:50

**6)**

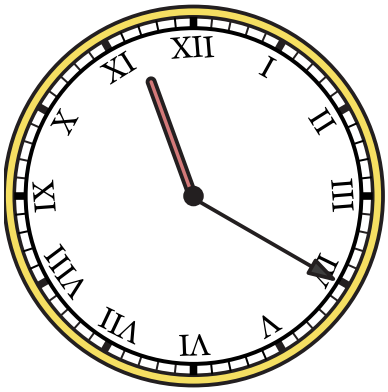

11:20

**7)** 4:20

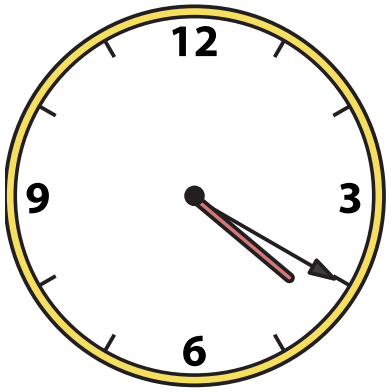


**8)** 5:40

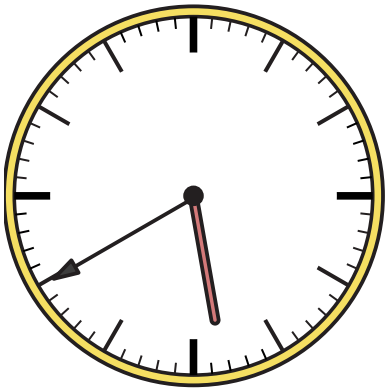

**9)**

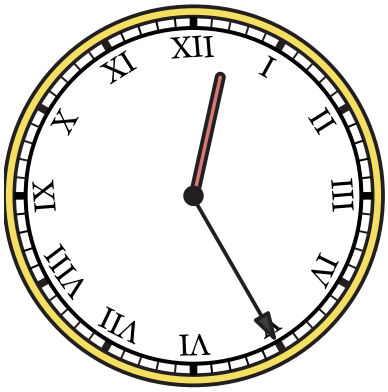

12:25

| 1-9 | 89 | 78 | 67 | 56 | 44 | 33 | 22 | 11 | 0 |
|---|---|---|---|---|---|---|---|---|---|