Creación de relojes Nombre:

Dibuje la manecilla de las horas y los minutos en el reloj para que represente la hora mostrada.

1) 3:30

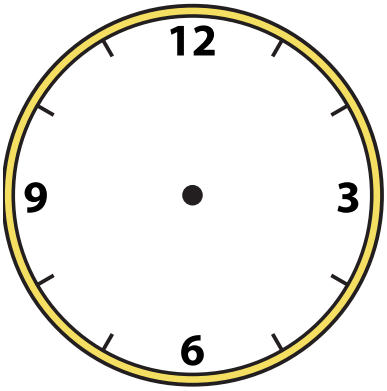

2) 5:45

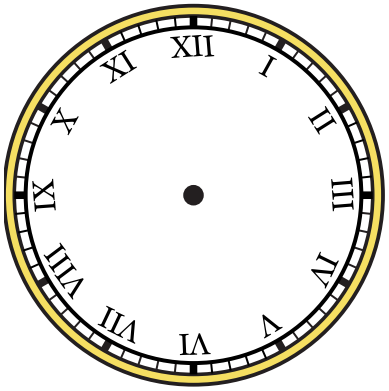

3) 3:25

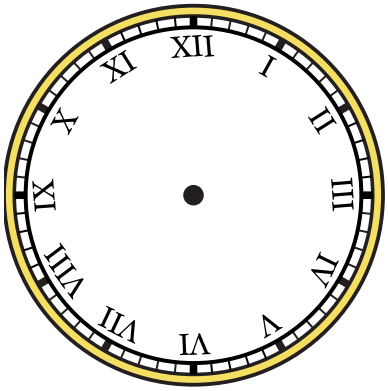

4) 7:10

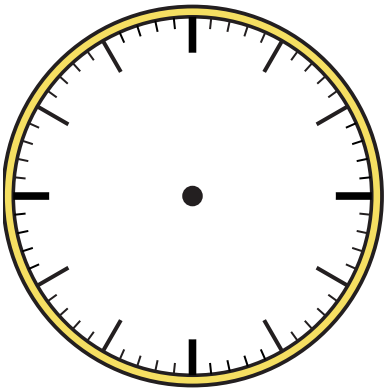

5)

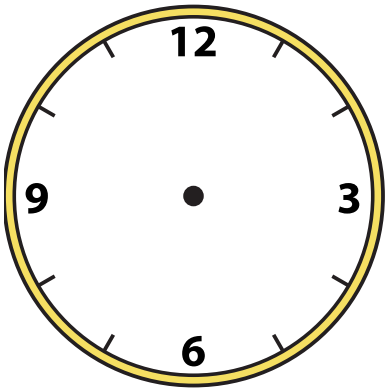

12:40

6) 4:35

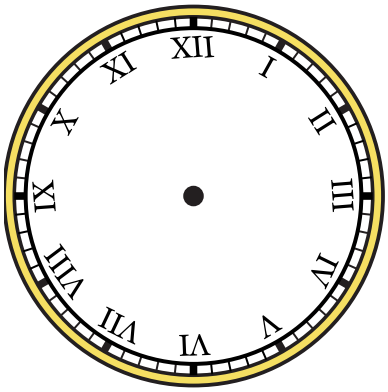

7) 5:20

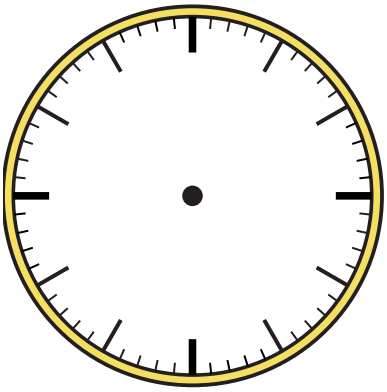

8)

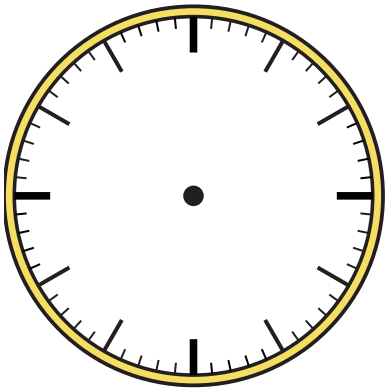

12:50

9) 6:55

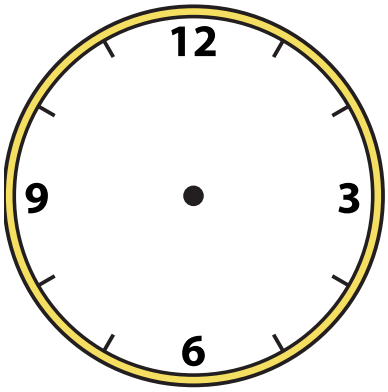

Dibuje la manecilla de las horas y los minutos en el reloj para que represente la hora mostrada.

1) 3:30

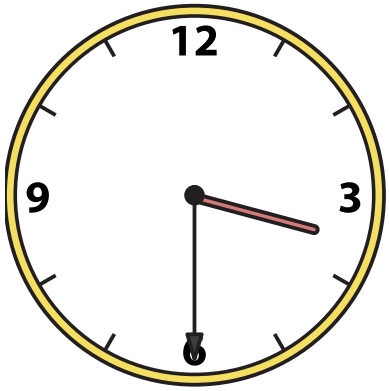

2) 5:45

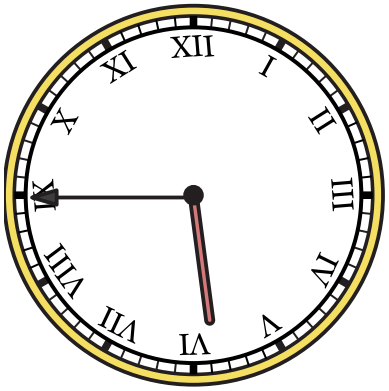

3) 3:25

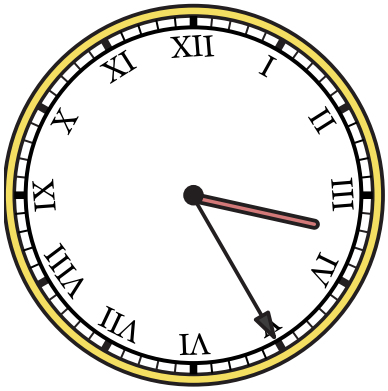

4) 7:10

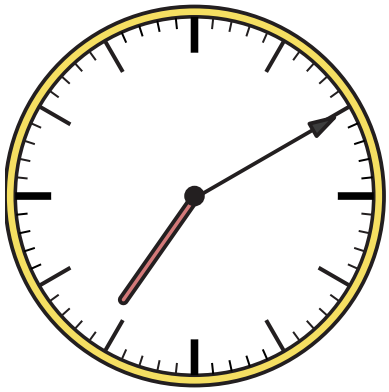

5)

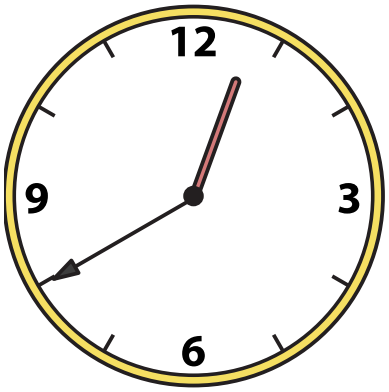

12:40

6) 4:35

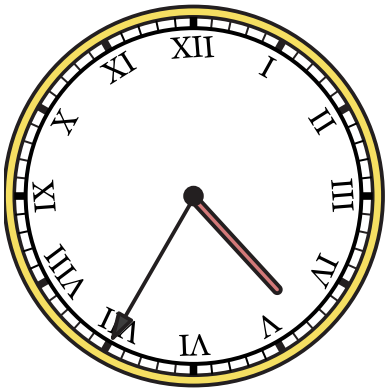

7) 5:20

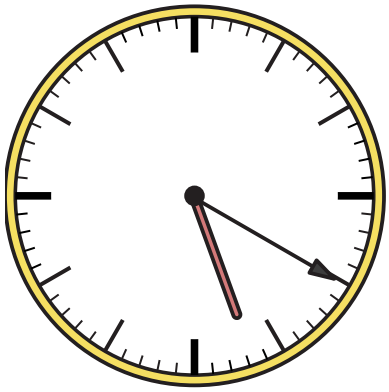

8)

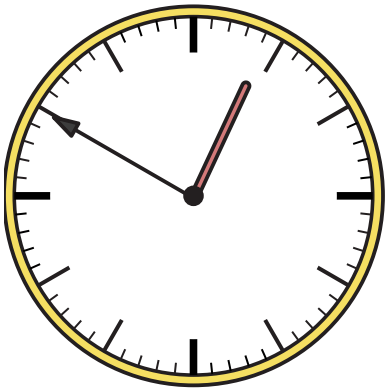

12:50

9) 6:55

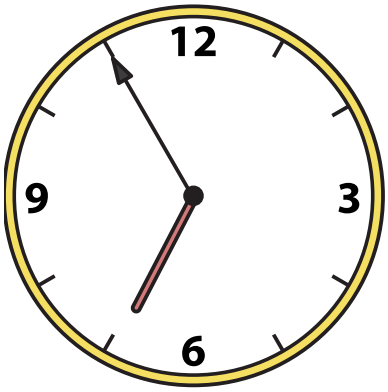

1-9	89	78	67	56	44	33	22	11	0

Creación de relojes Nombre:

Dibuje la manecilla de las horas y los minutos en el reloj para que represente la hora mostrada.

1)

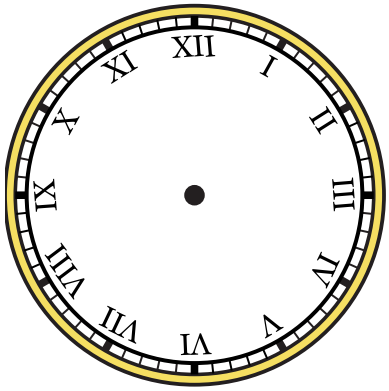

10:20

2) 1:45

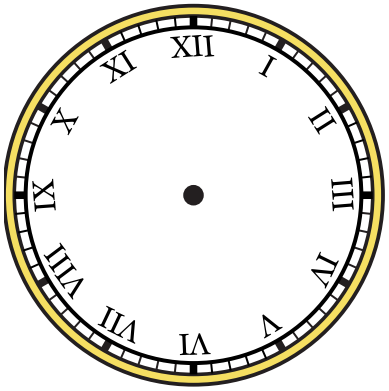

3) 6:35

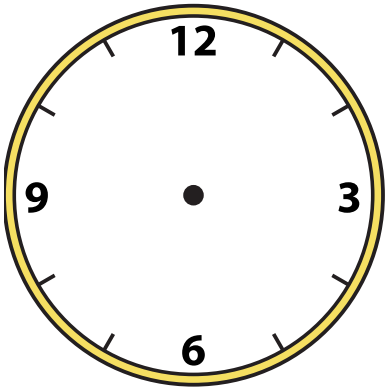

4) 5:25

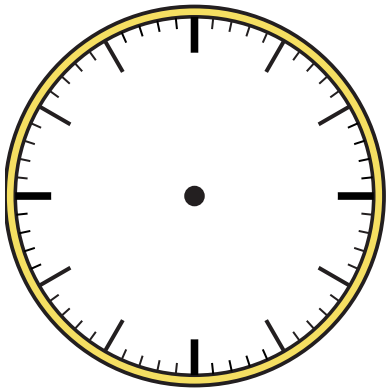

5) 7:45

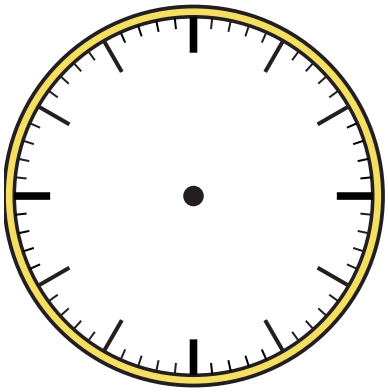

6)

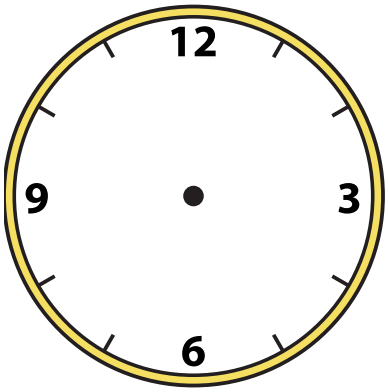

10:10

7)

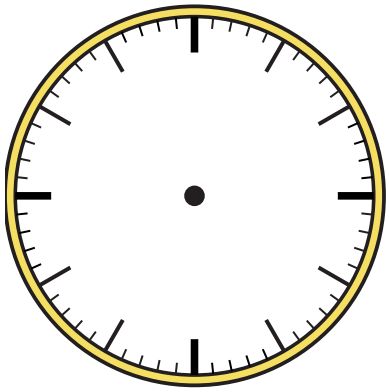

10:25

8)

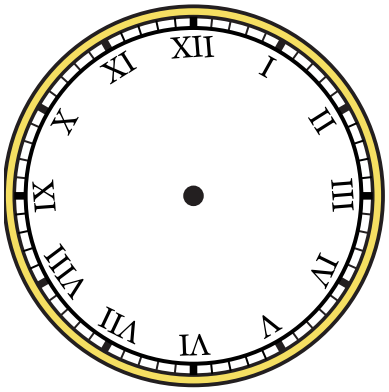

12:50

9) 9:10

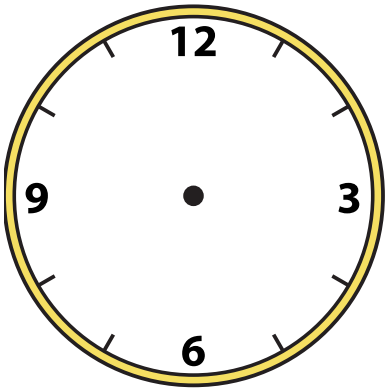

1-9	89	78	67	56	44	33	22	11	0

Dibuje la manecilla de las horas y los minutos en el reloj para que represente la hora mostrada.

1)

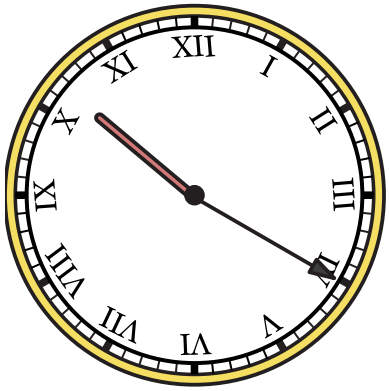

10:20

2) 1:45

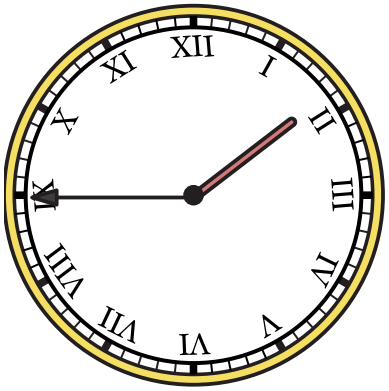

3) 6:35

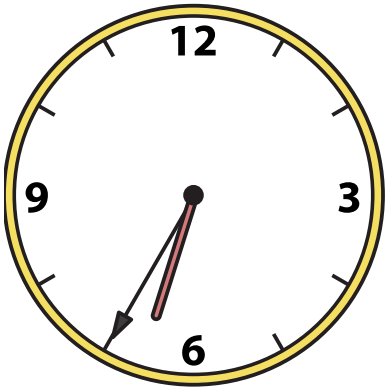

4) 5:25

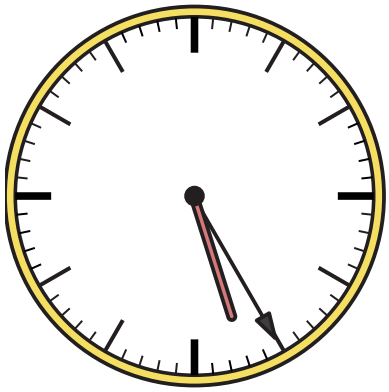

5) 7:45

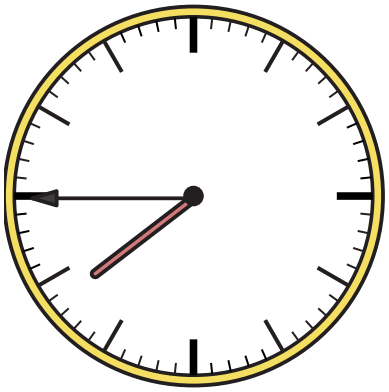

6)

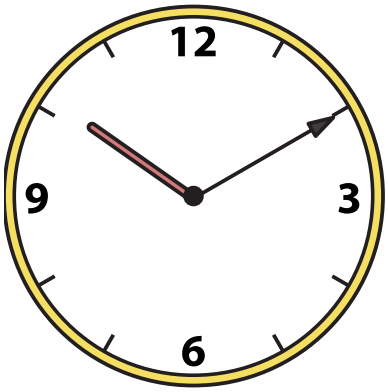

10:10

7)

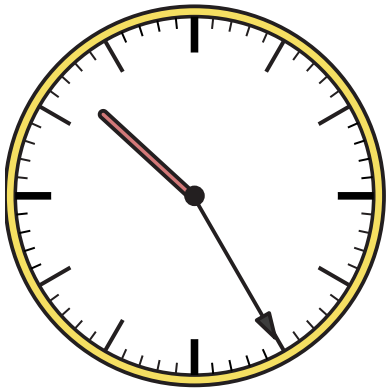

10:25

8)

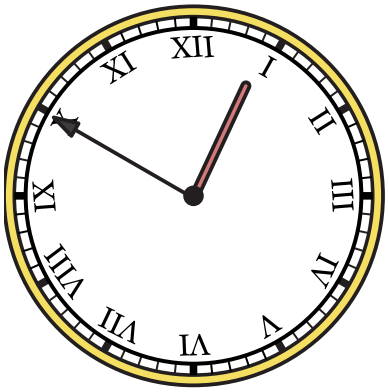

12:50

9) 9:10

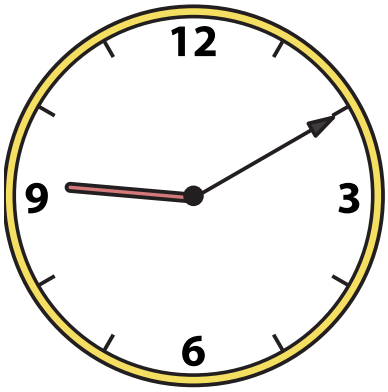

1-9	89	78	67	56	44	33	22	11	0

Dibuje la manecilla de las horas y los minutos en el reloj para que represente la hora mostrada.

1) 2:55

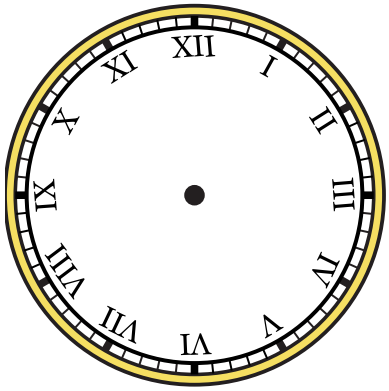

2) 2:20

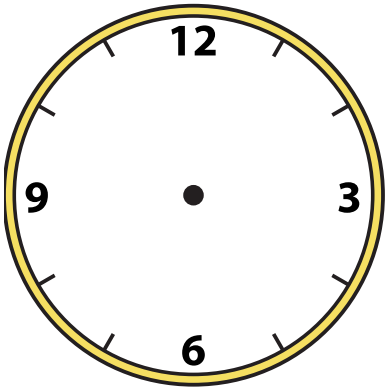

3) 8:00

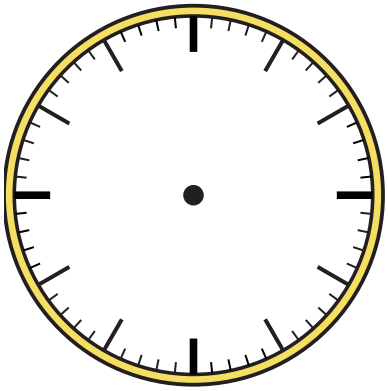

4) 4:25

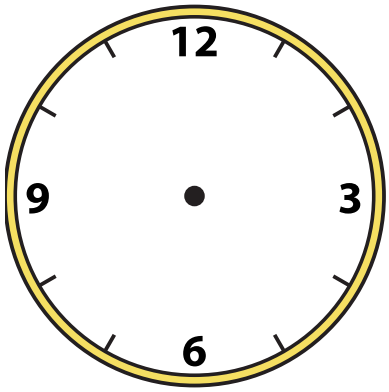

5)

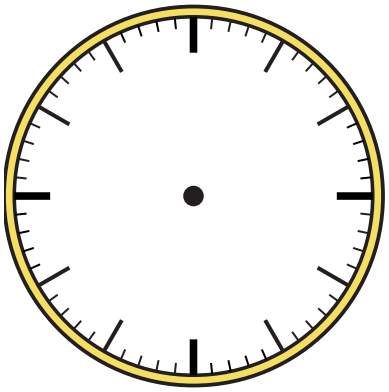

10:50

6)

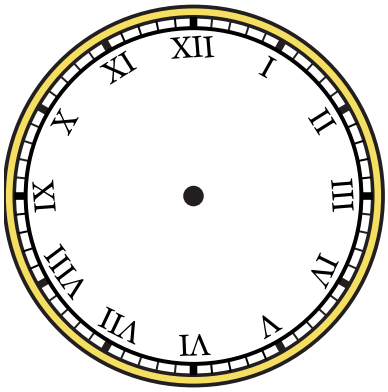

11:20

7) 4:20

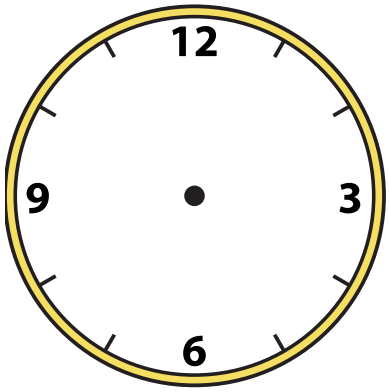

8) 5:40

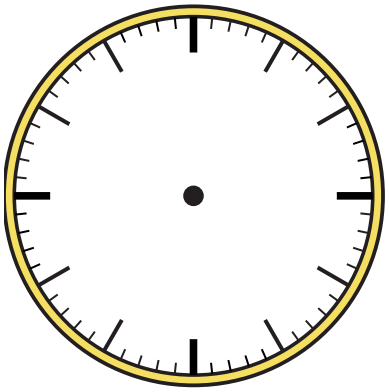

9)

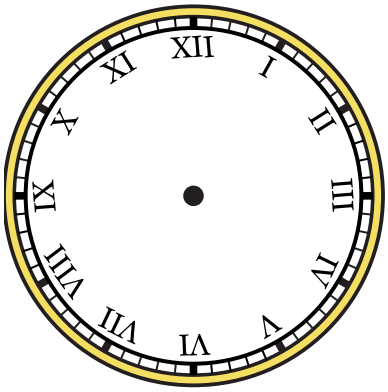

12:25

1-9	89	78	67	56	44	33	22	11	0

Dibuje la manecilla de las horas y los minutos en el reloj para que represente la hora mostrada.

1) 2:55

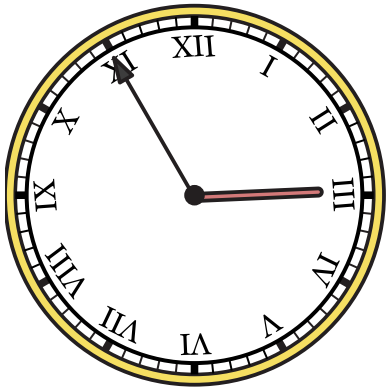

2) 2:20

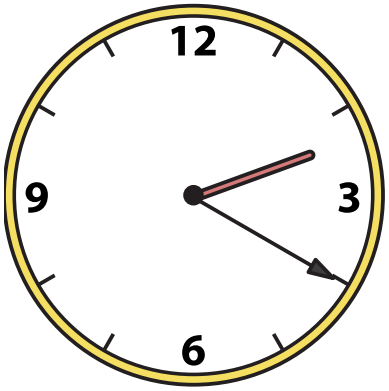

3) 8:00

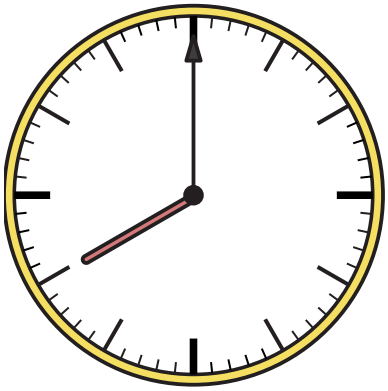

4) 4:25

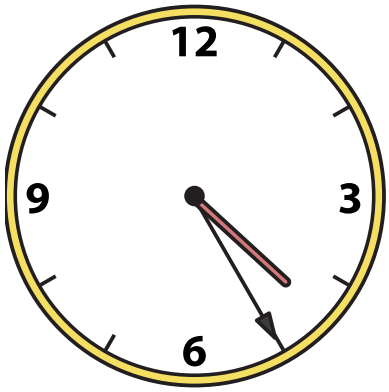

5)

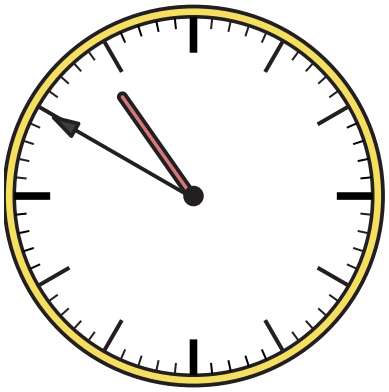

10:50

6)

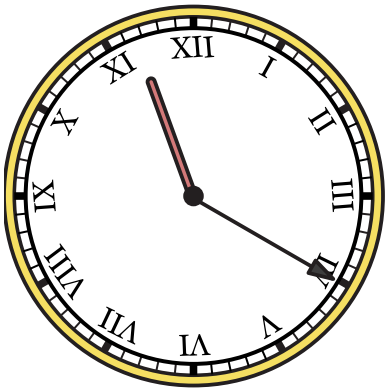

11:20

7) 4:20

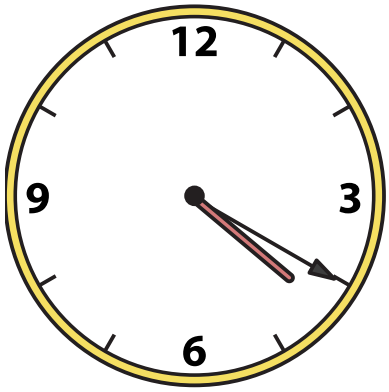

8) 5:40

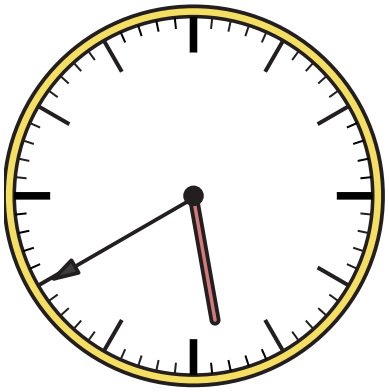

9)

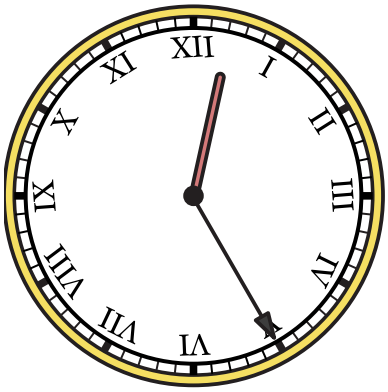

12:25

1-9	89	78	67	56	44	33	22	11	0

Creación de relojes Nombre:

Dibuje la manecilla de las horas y los minutos en el reloj para que represente la hora mostrada.

1) 1:35

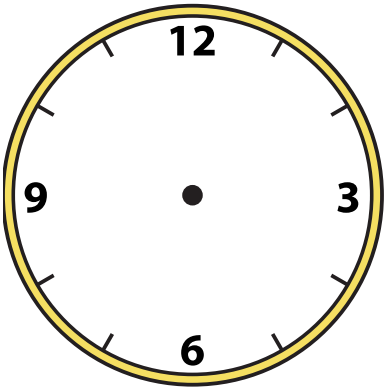

2) 8:20

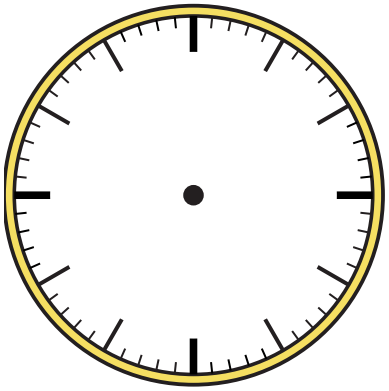

3) 1:10

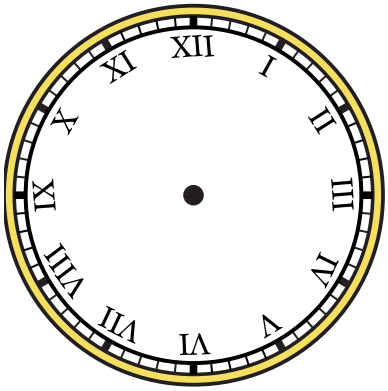

4)

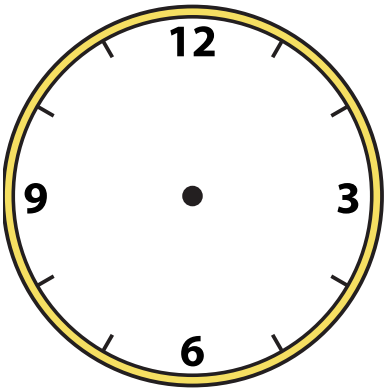

12:40

5) 4:15

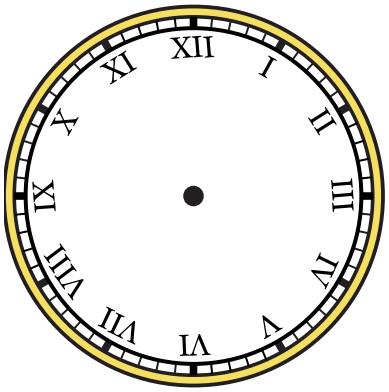

6)

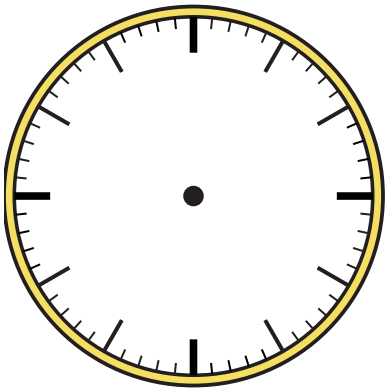

10:15

7) 6:55

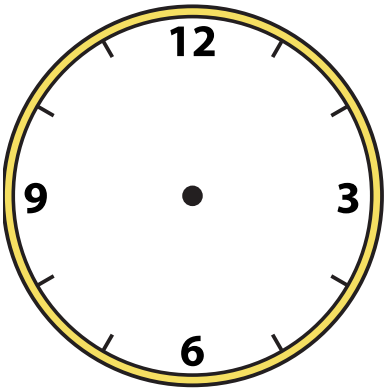

8) 2:55

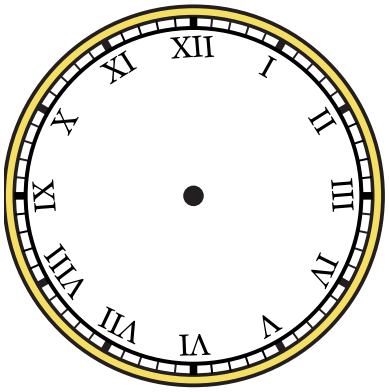

9) 4:25

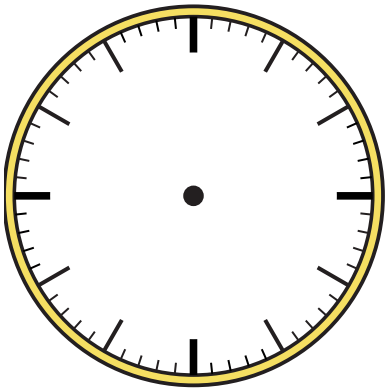

1-9	89	78	67	56	44	33	22	11	0

Dibuje la manecilla de las horas y los minutos en el reloj para que represente la hora mostrada.

1) 1:35

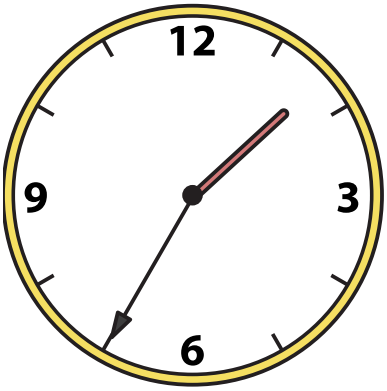

2) 8:20

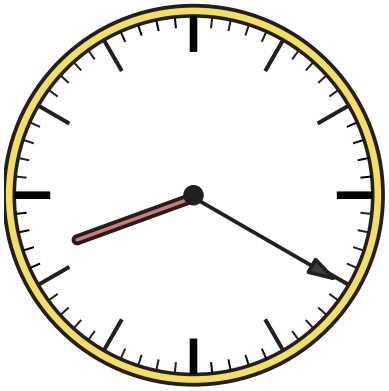

3) 1:10

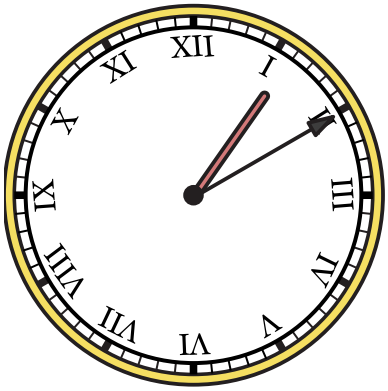

4)

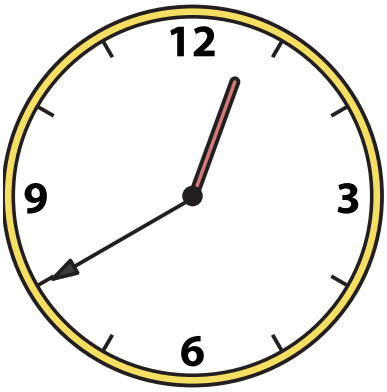

12:40

5) 4:15

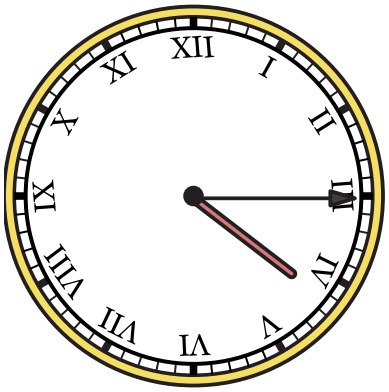

6)

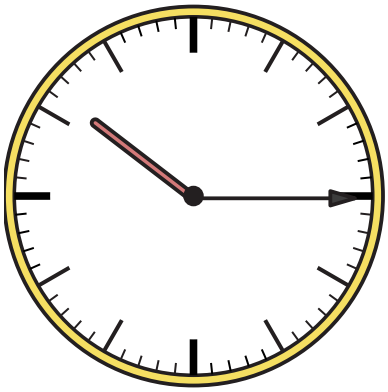

10:15

7) 6:55

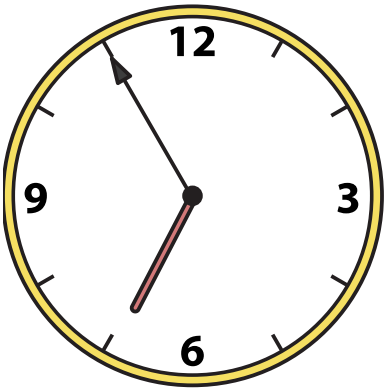

8) 2:55

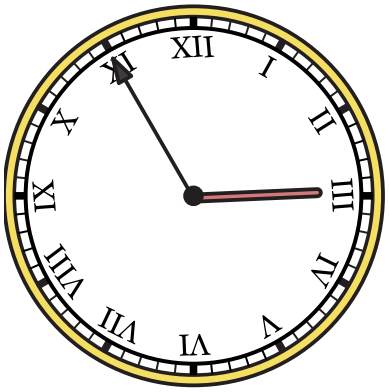

9) 4:25

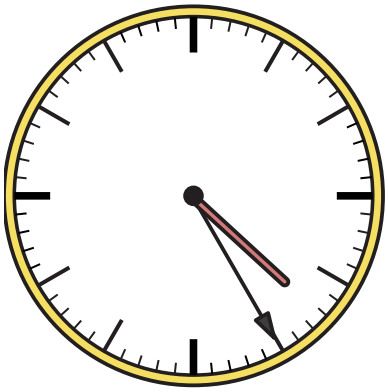

1-9	89	78	67	56	44	33	22	11	0

Dibuje la manecilla de las horas y los minutos en el reloj para que represente la hora mostrada.

1) 6:05

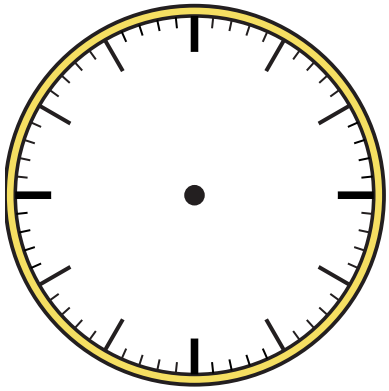

2)

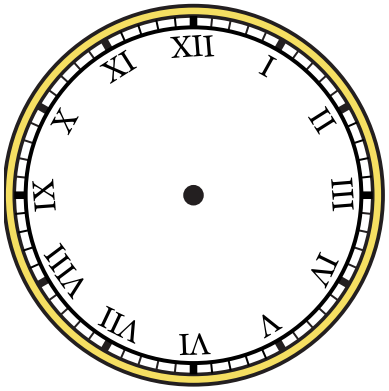

11:40

3)

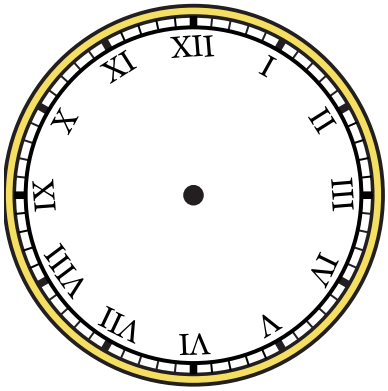

12:25

4) 9:15

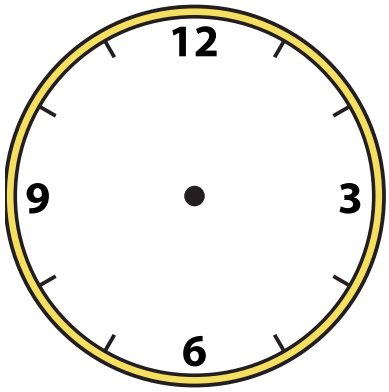

5)

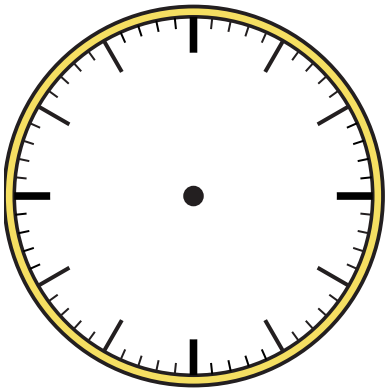

12:00

6) 6:50

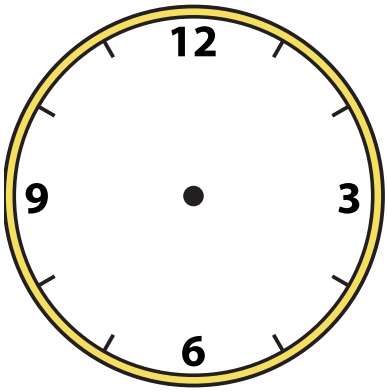

7)

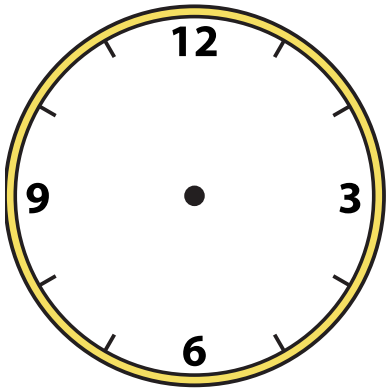

10:30

8) 3:05

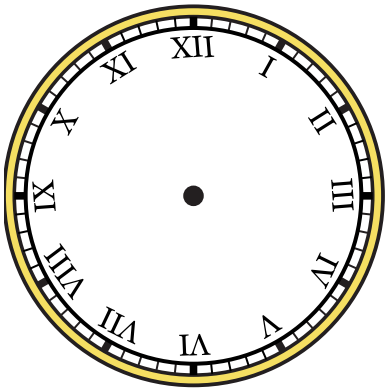

9)

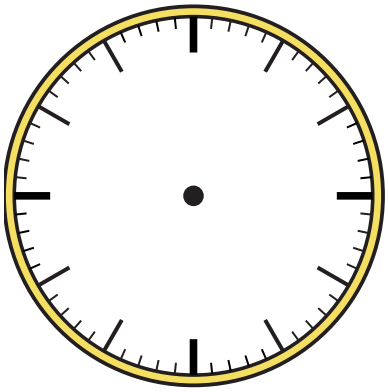

11:15

1-9	89	78	67	56	44	33	22	11	0

Dibuje la manecilla de las horas y los minutos en el reloj para que represente la hora mostrada.

1) 6:05

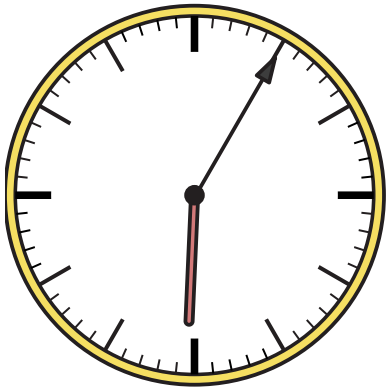

2)

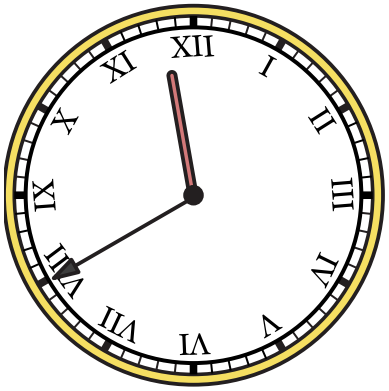

11:40

3)

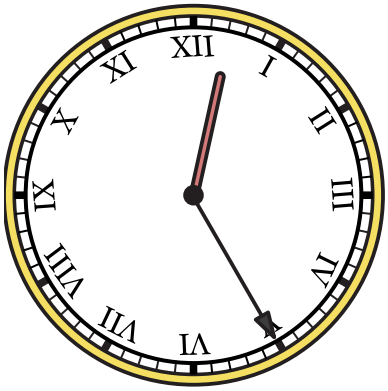

12:25

4) 9:15

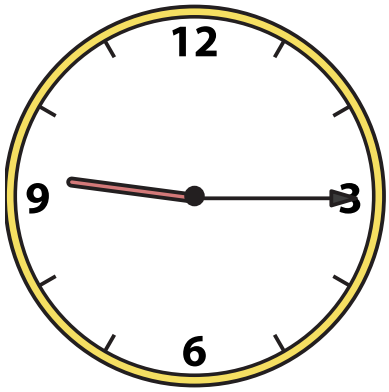

5)

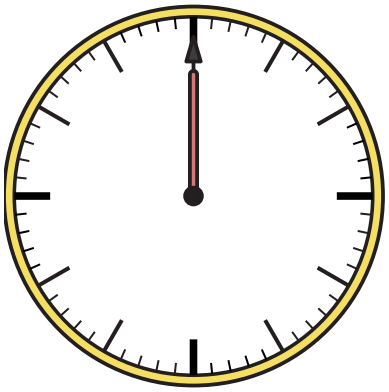

12:00

6) 6:50

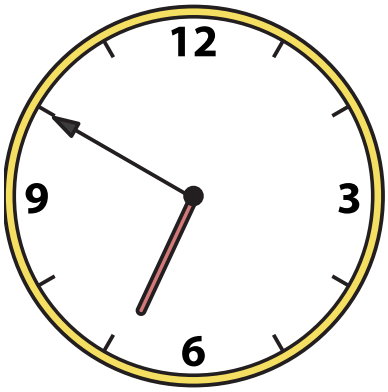

7)

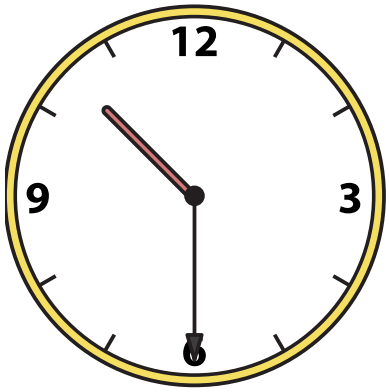

10:30

8) 3:05

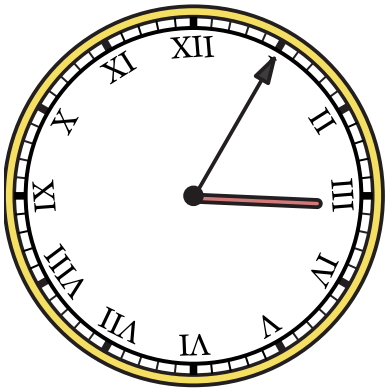

9)

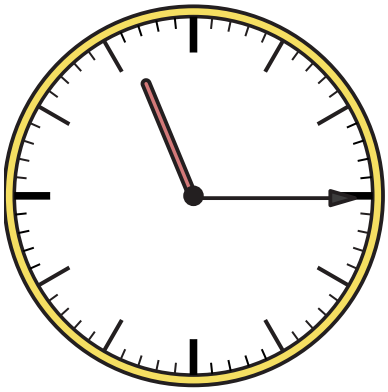

11:15

1-9	89	78	67	56	44	33	22	11	0

Dibuje la manecilla de las horas y los minutos en el reloj para que represente la hora mostrada.

1)

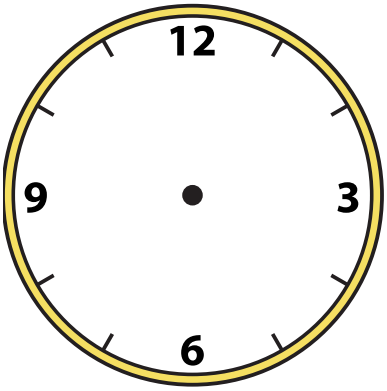

12:20

2) 6:40

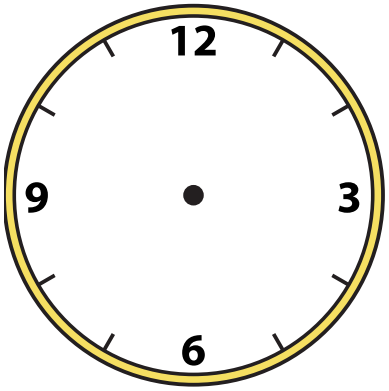

3) 7:15

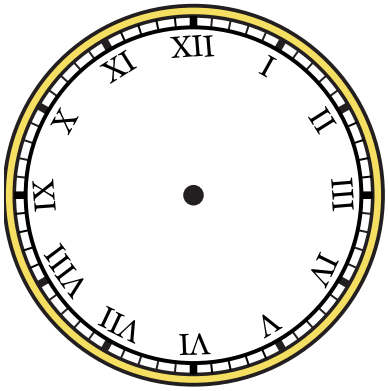

4) 8:50

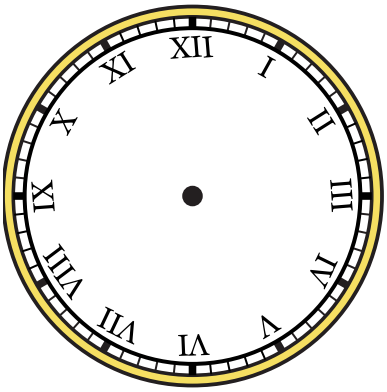

5) 2:05

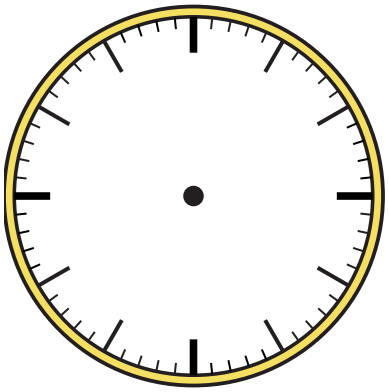

6) 2:00

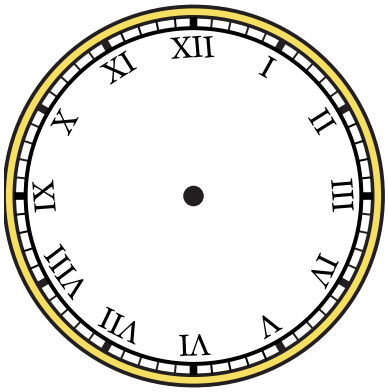

7)

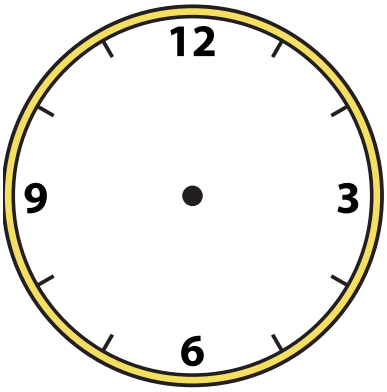

12:25

8) 2:35

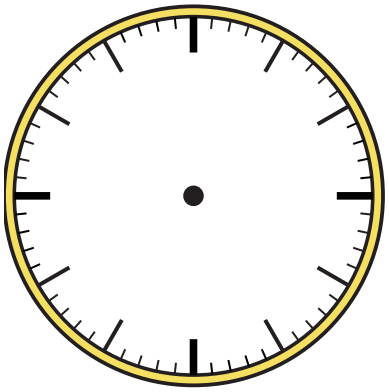

9) 9:30

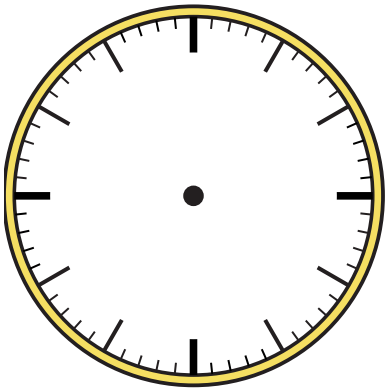

1-9	89	78	67	56	44	33	22	11	0

Dibuje la manecilla de las horas y los minutos en el reloj para que represente la hora mostrada.

1)

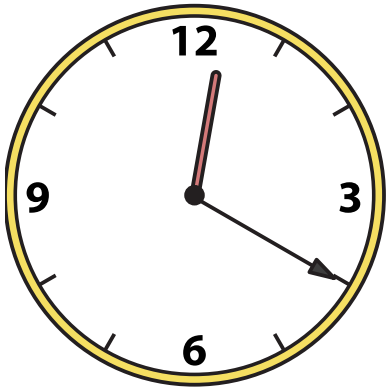

12:20

2) 6:40

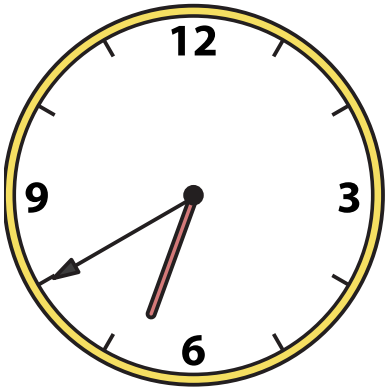

3) 7:15

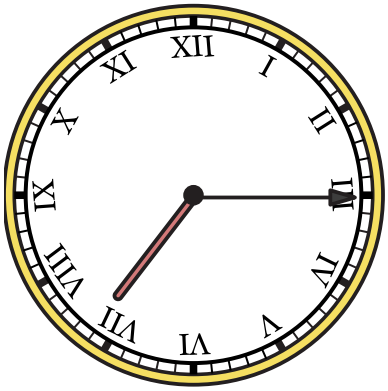

4) 8:50

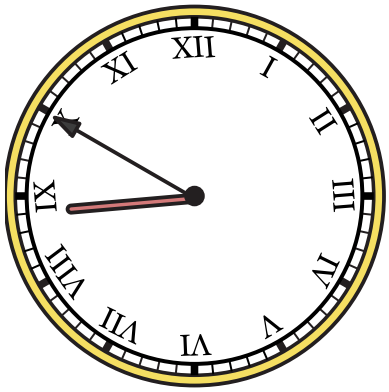

5) 2:05

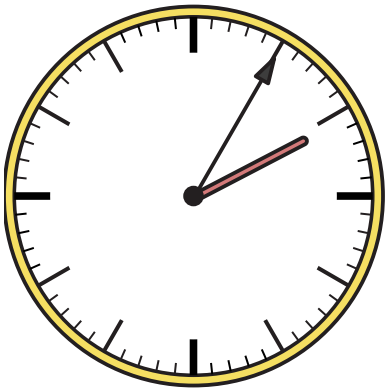

6) 2:00

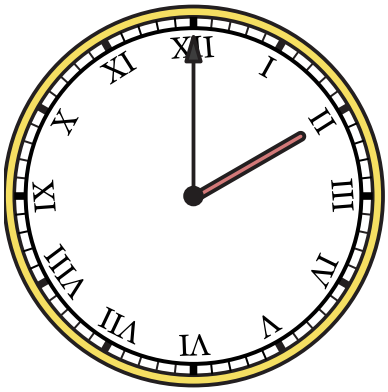

7)

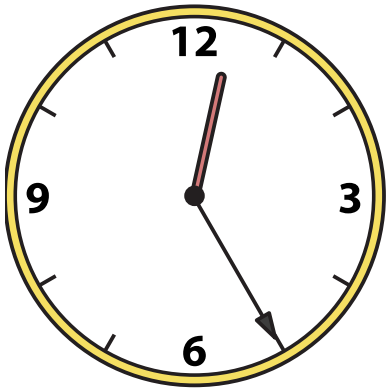

12:25

8) 2:35

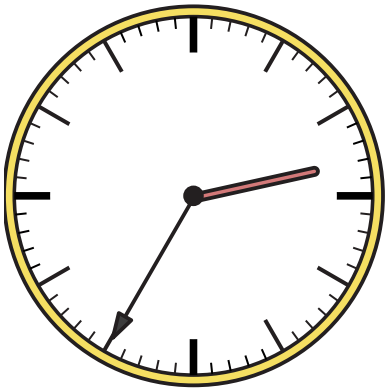

9) 9:30

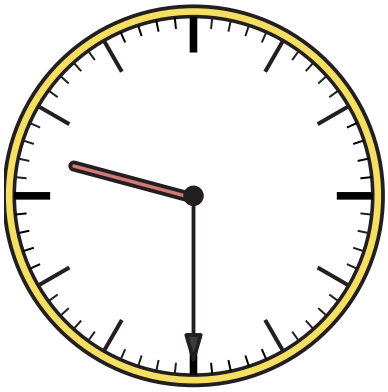

1-9	89	78	67	56	44	33	22	11	0

Dibuje la manecilla de las horas y los minutos en el reloj para que represente la hora mostrada.

1) 3:00

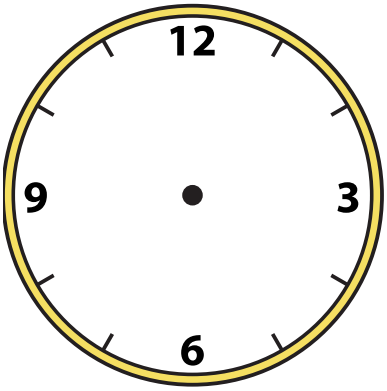

2)

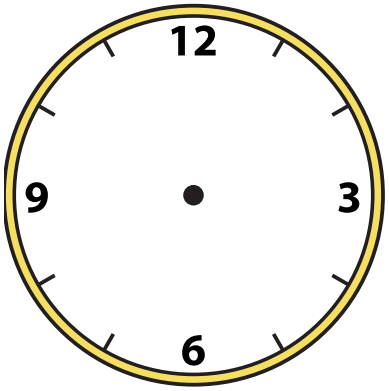

10:20

3) 5:55

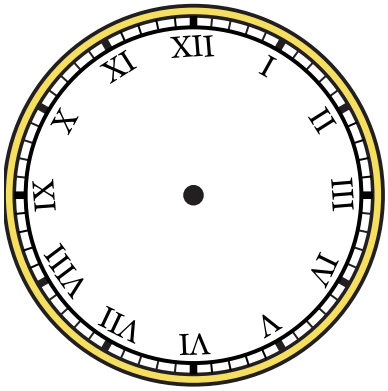

4) 7:50

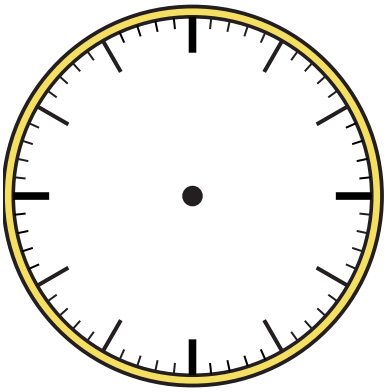

5)

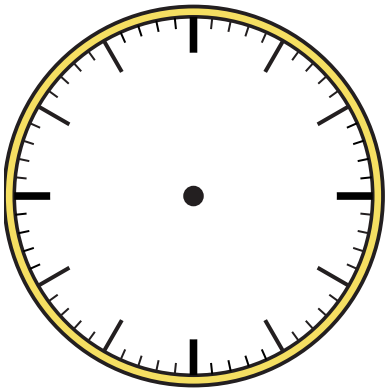

10:10

6) 2:25

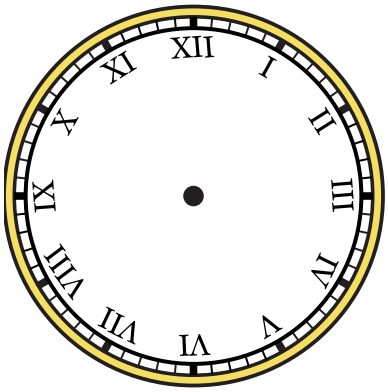

7) 7:00

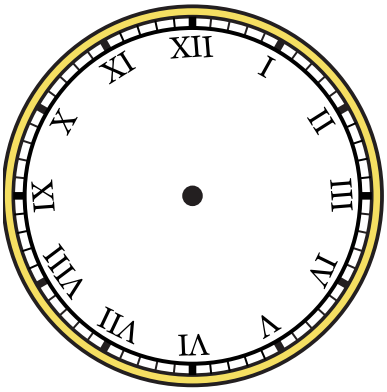

8) 9:25

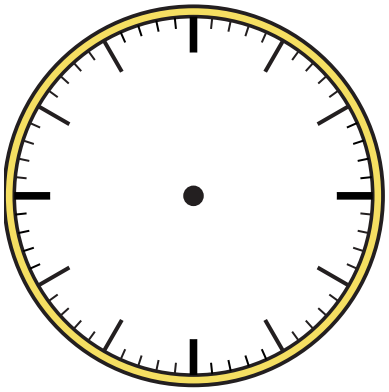

9) 1:10

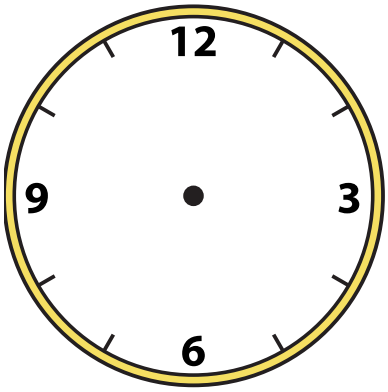

1-9	89	78	67	56	44	33	22	11	0

Dibuje la manecilla de las horas y los minutos en el reloj para que represente la hora mostrada.

1) 3:00

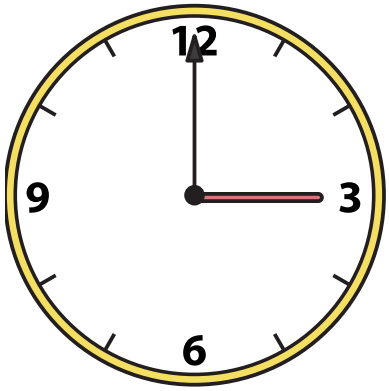

2)

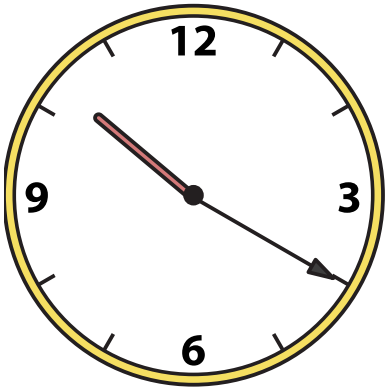

10:20

3) 5:55

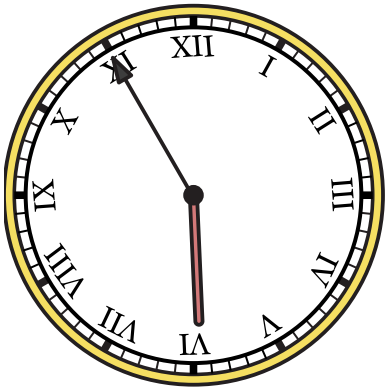

4) 7:50

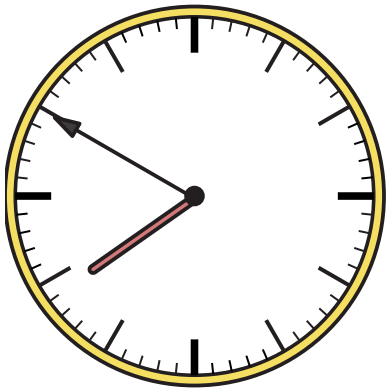

5)

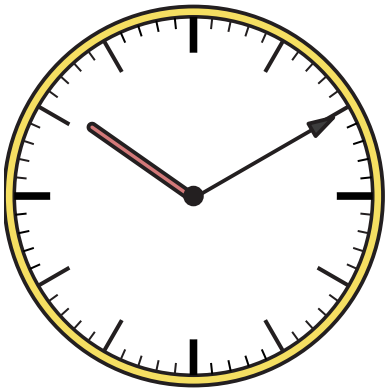

10:10

6) 2:25

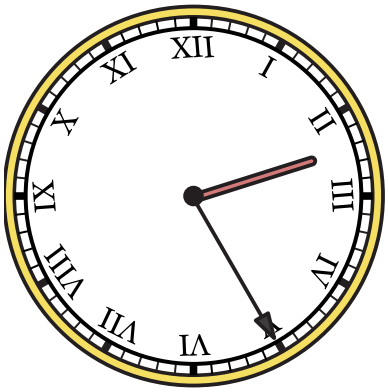

7) 7:00

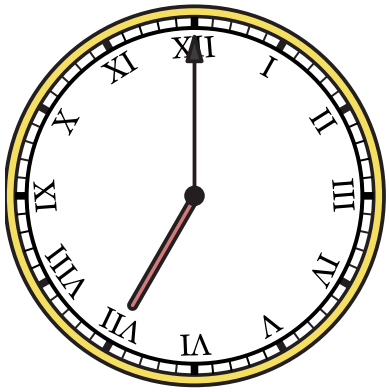

8) 9:25

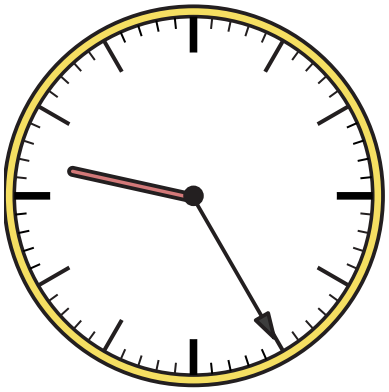

9) 1:10

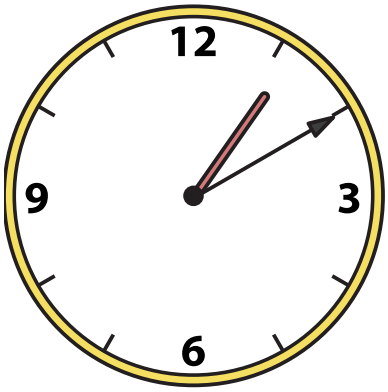

1-9	89	78	67	56	44	33	22	11	0

Dibuje la manecilla de las horas y los minutos en el reloj para que represente la hora mostrada.

1)

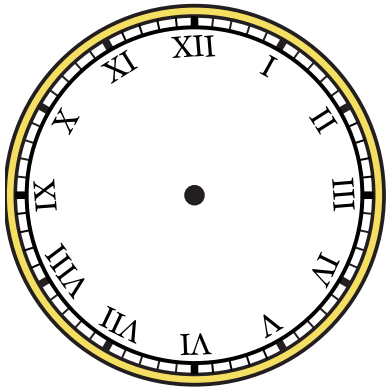

12:10

2) 9:35

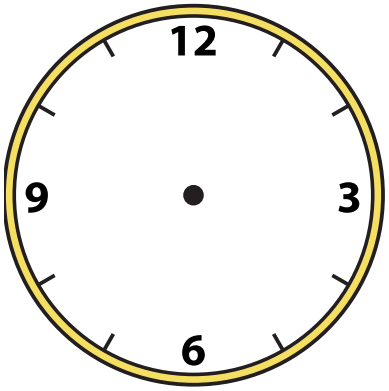

3) 8:50

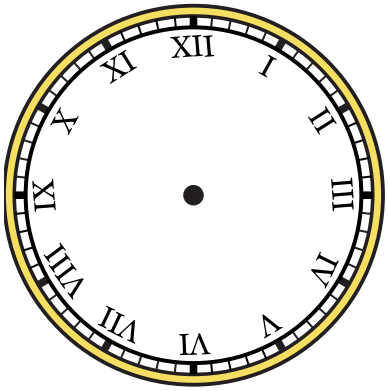

4) 2:50

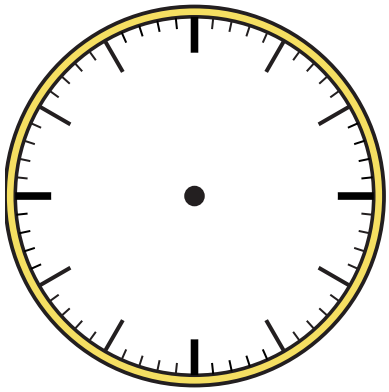

5)

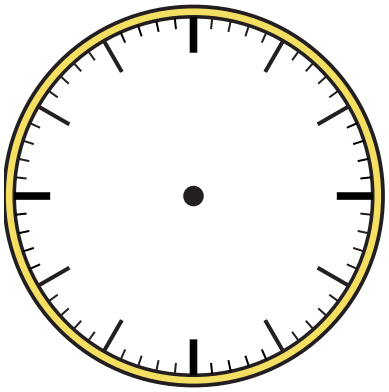

10:55

6) 4:40

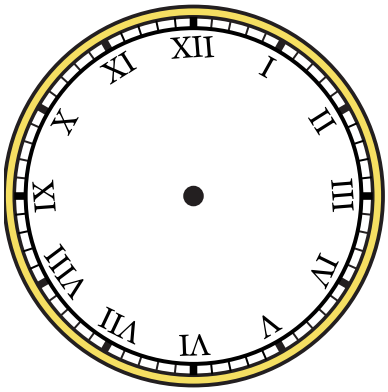

7) 5:50

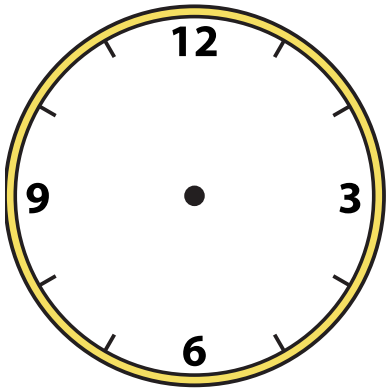

8)

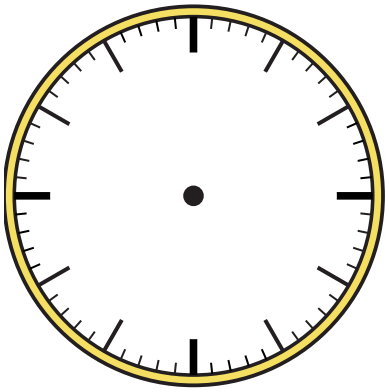

11:35

9) 9:45

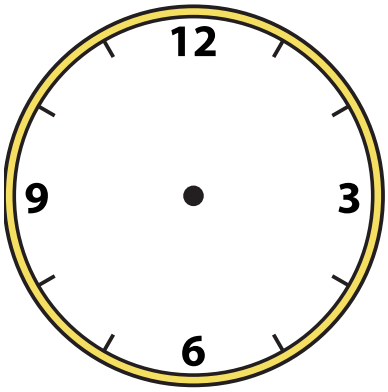

1-9	89	78	67	56	44	33	22	11	0

Dibuje la manecilla de las horas y los minutos en el reloj para que represente la hora mostrada.

1)

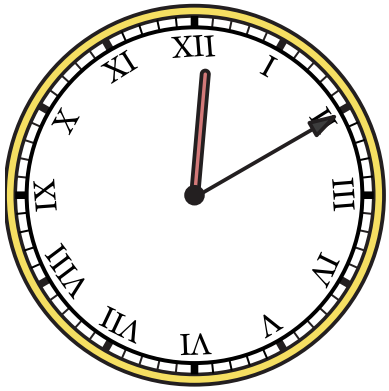

12:10

2) 9:35

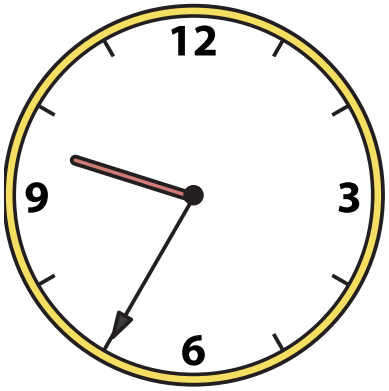

3) 8:50

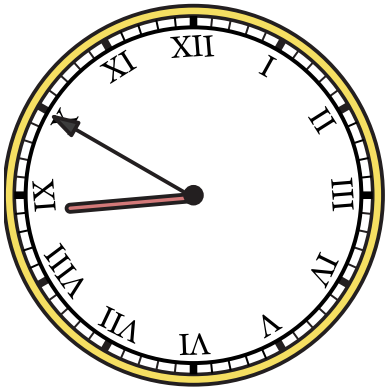

4) 2:50

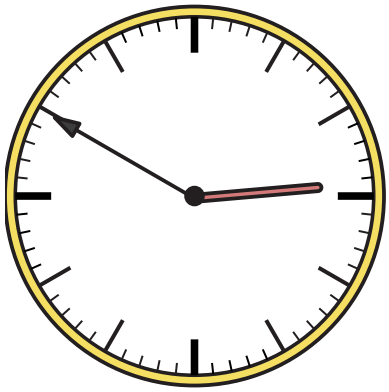

5)

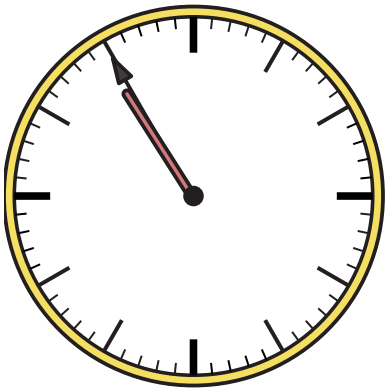

10:55

6) 4:40

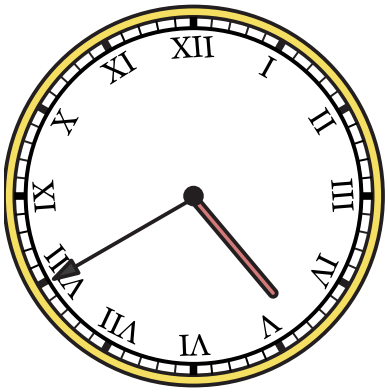

7) 5:50

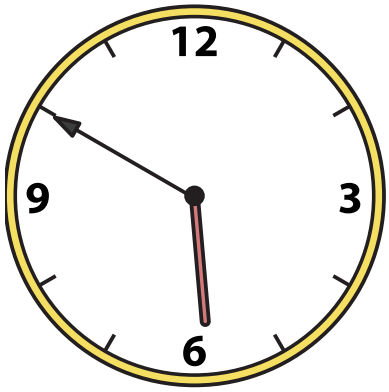

8)

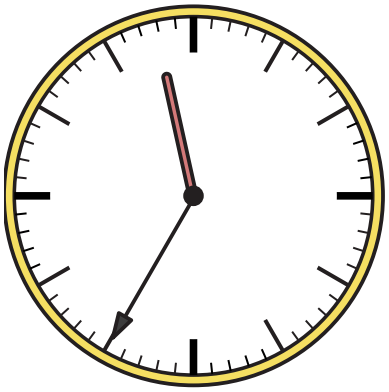

11:35

9) 9:45

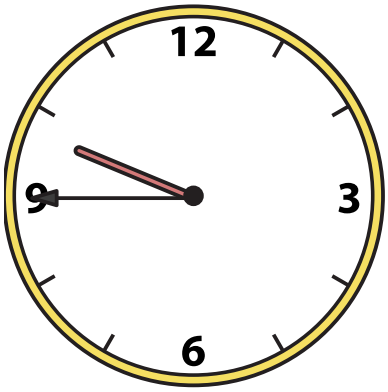

1-9	89	78	67	56	44	33	22	11	0

Dibuje la manecilla de las horas y los minutos en el reloj para que represente la hora mostrada.

1) 3:45

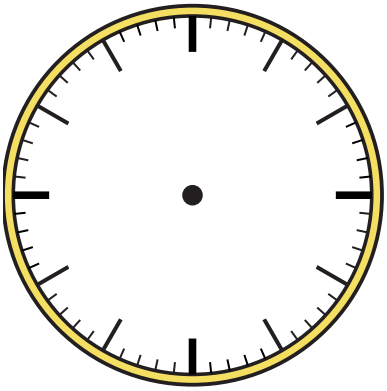

2) 3:10

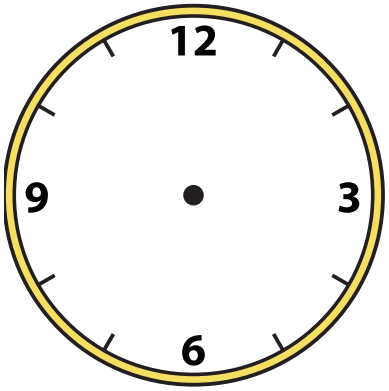

3) 4:40

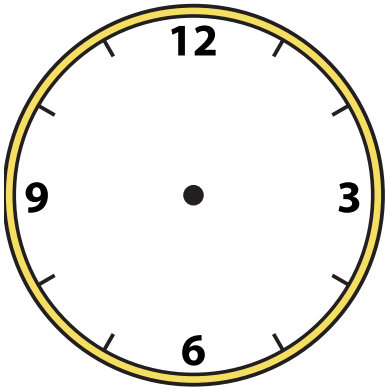

4) 8:30

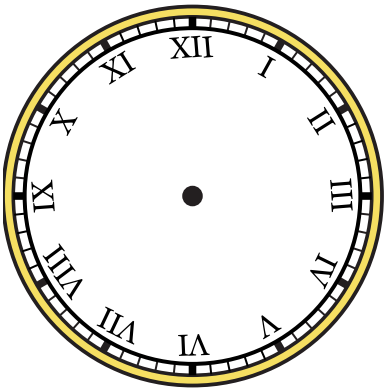

5) 1:45

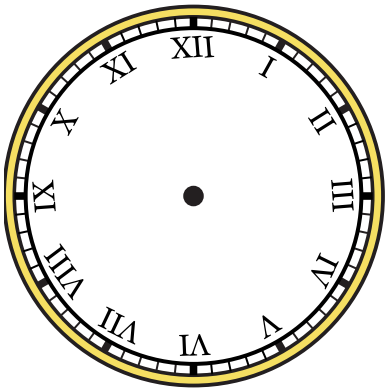

6) 9:20

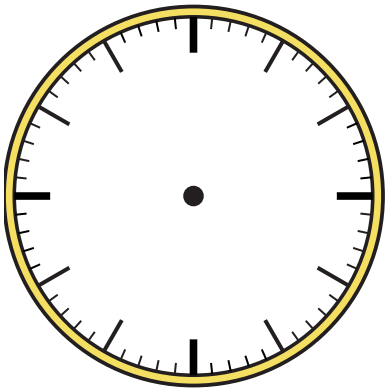

7) 7:20

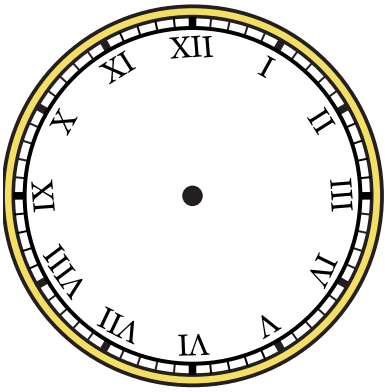

8) 4:55

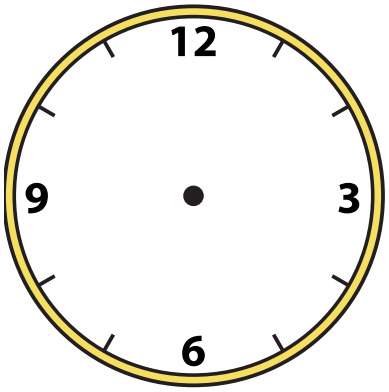

9) 5:10

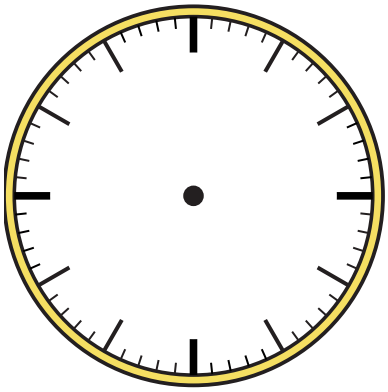

1-9	89	78	67	56	44	33	22	11	0

Dibuje la manecilla de las horas y los minutos en el reloj para que represente la hora mostrada.

1) 3:45

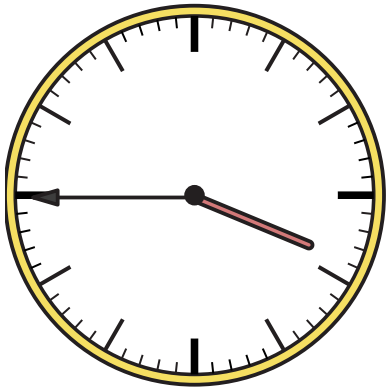

2) 3:10

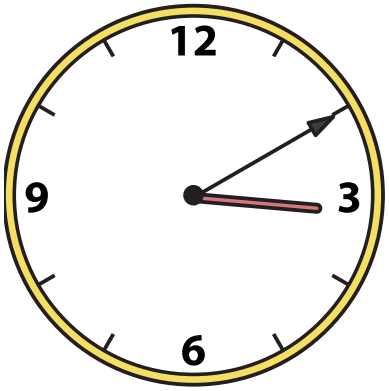

3) 4:40

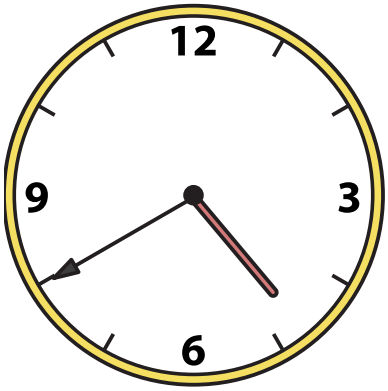

4) 8:30

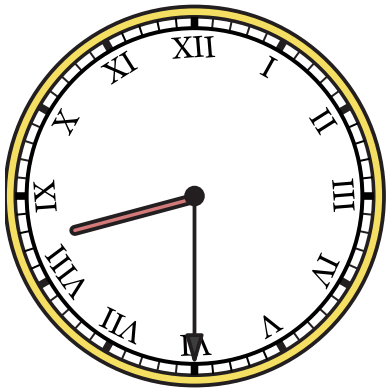

5) 1:45

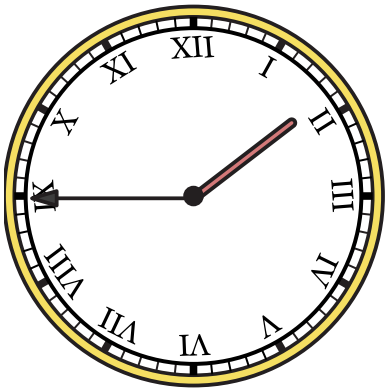

6) 9:20

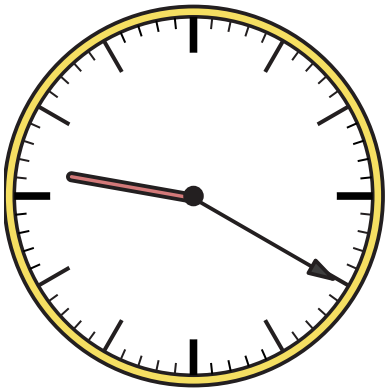

7) 7:20

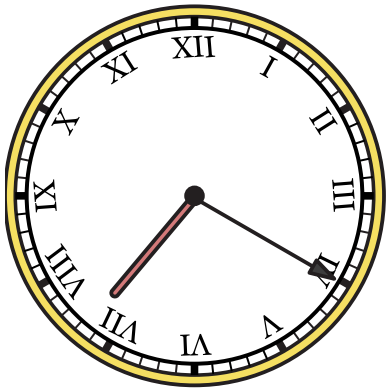

8) 4:55

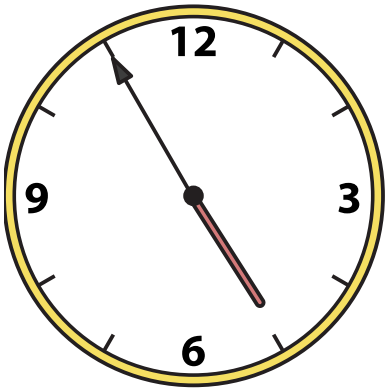

9) 5:10

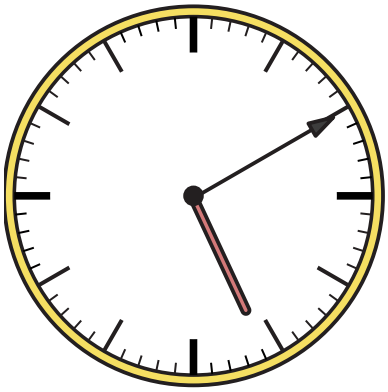

1-9	89	78	67	56	44	33	22	11	0

Dibuje la manecilla de las horas y los minutos en el reloj para que represente la hora mostrada.

1)

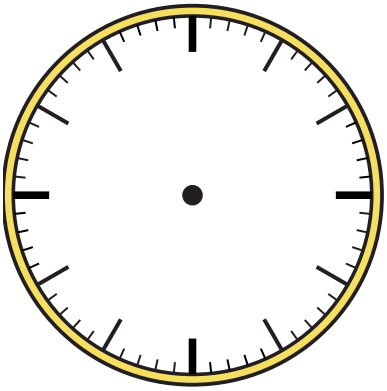

11:55

2) 7:15

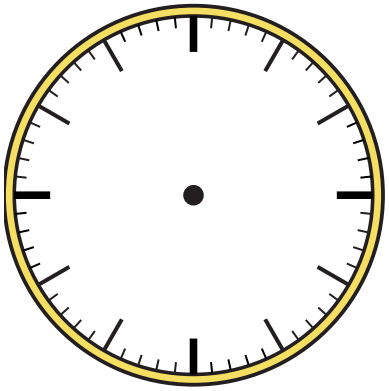

3) 8:15

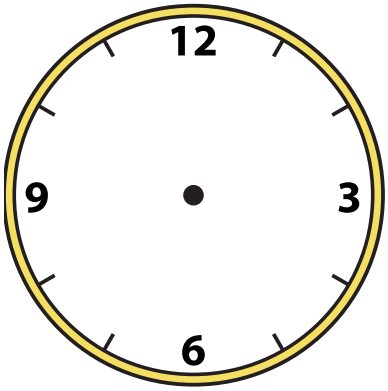

4)

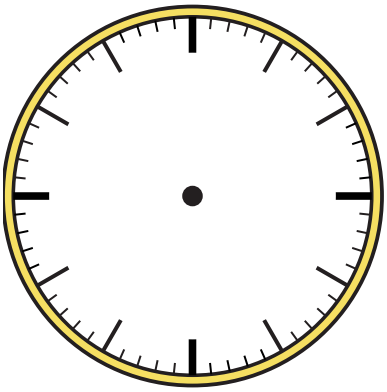

10:15

5) 8:25

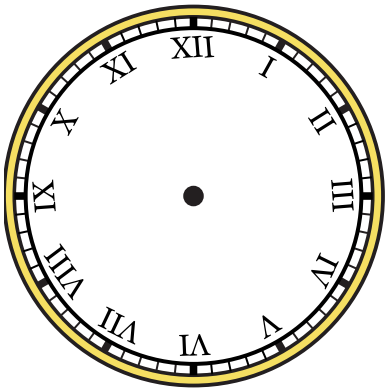

6) 2:05

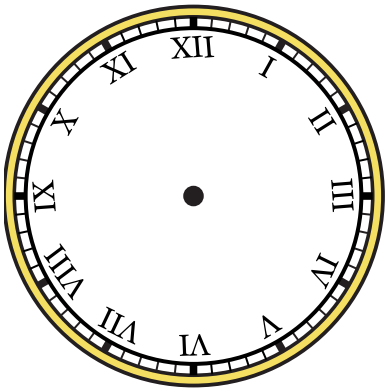

7)

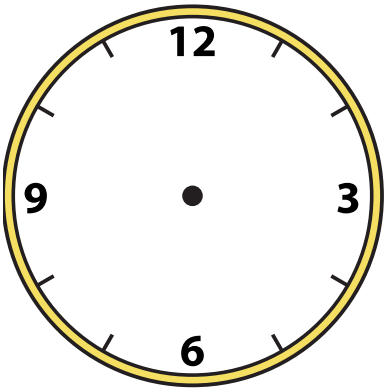

12:40

8) 4:15

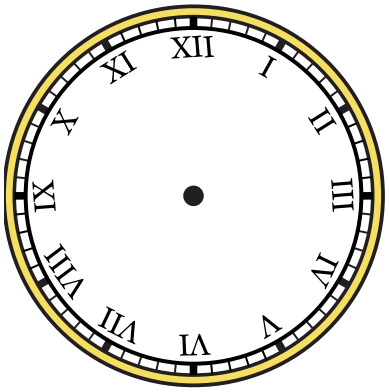

9)

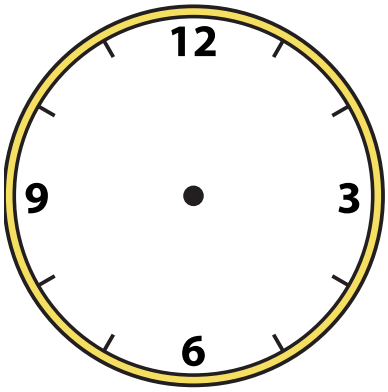

12:50

1-9	89	78	67	56	44	33	22	11	0

Dibuje la manecilla de las horas y los minutos en el reloj para que represente la hora mostrada.

1)

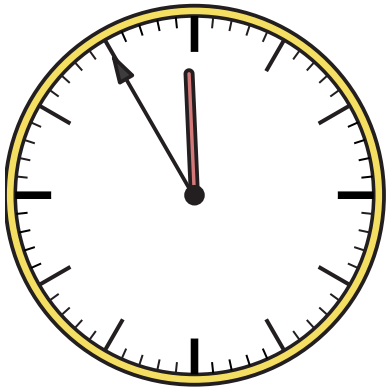

11:55

2) 7:15

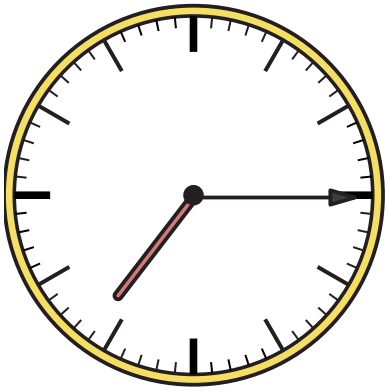

3) 8:15

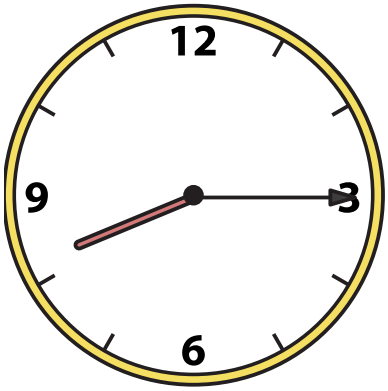

4)

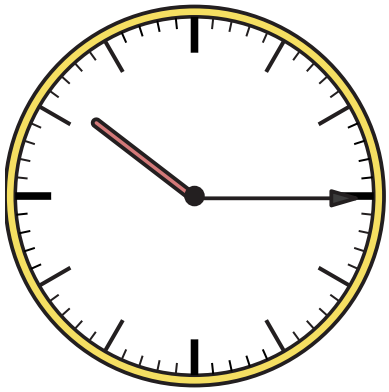

10:15

5) 8:25

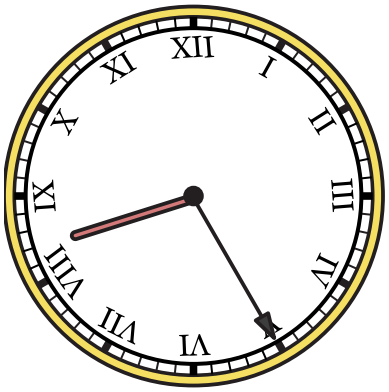

6) 2:05

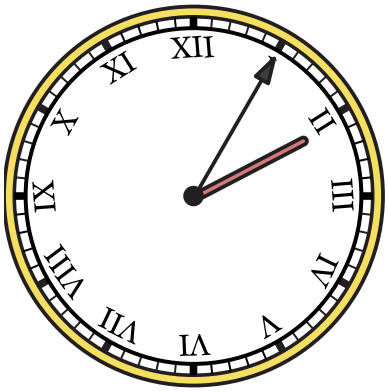

7)

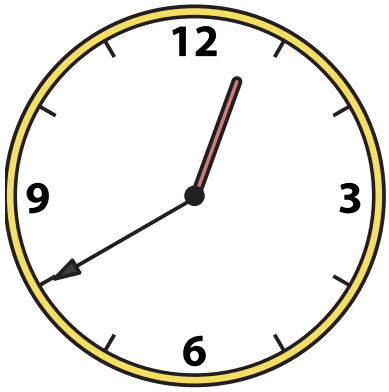

12:40

8) 4:15

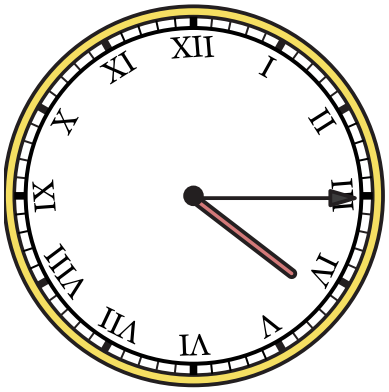

9)

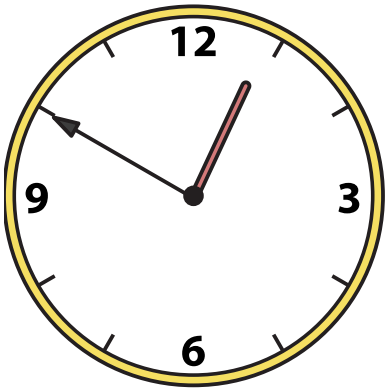

12:50

1-9	89	78	67	56	44	33	22	11	0