Creación de relojes Nombre:

Dibuje la manecilla de las horas y los minutos en el reloj para que represente la hora mostrada.

1) 1:20

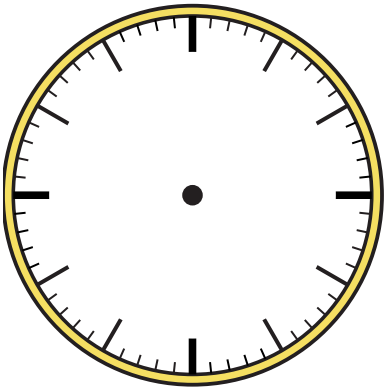

2) 9:25

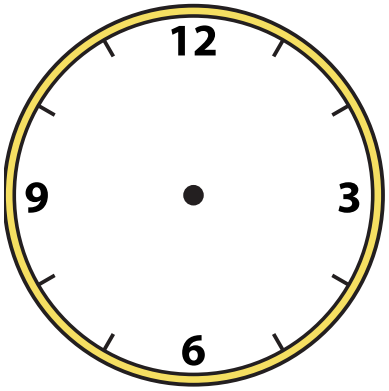

3) 7:40

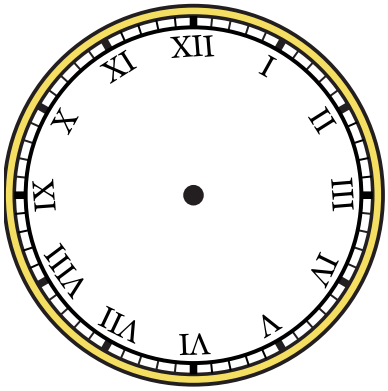

4) 1:15

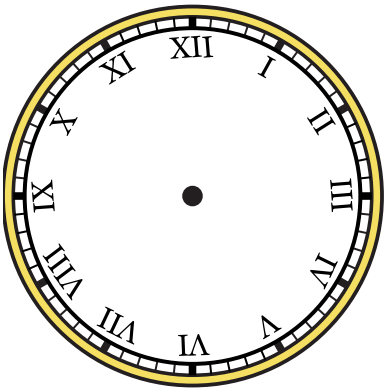

5)

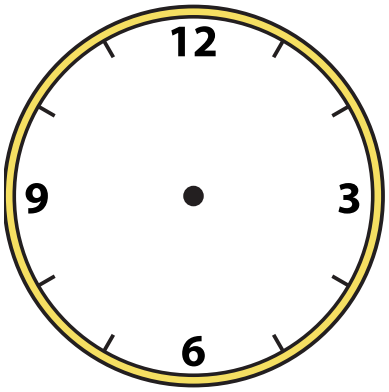

12:00

6) 6:45

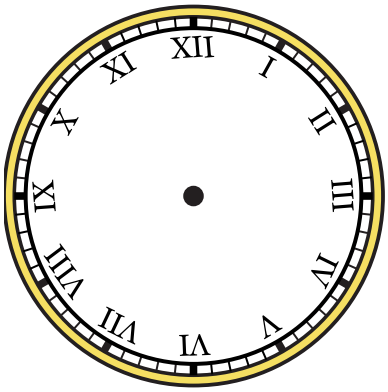

7) 2:55

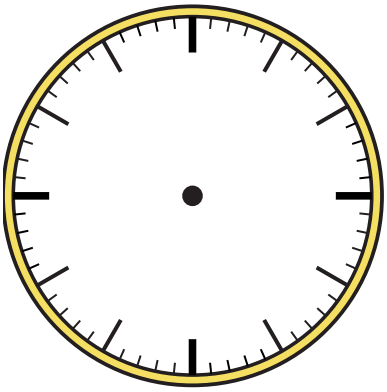

8) 8:40

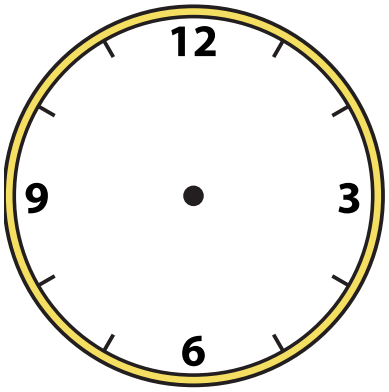

9) 9:35

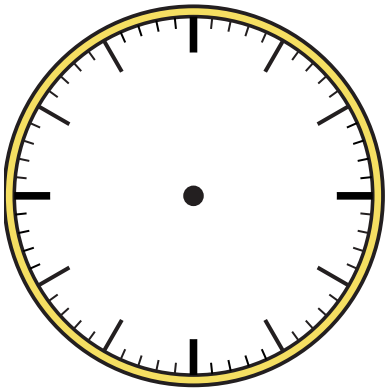

Creación de relojes

Nombre: **Clave De Respuestas**

Dibuje la manecilla de las horas y los minutos en el reloj para que represente la hora mostrada.

1) 1:20

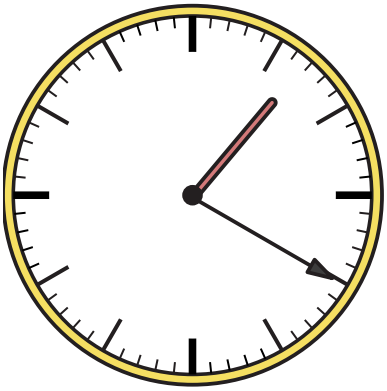

2) 9:25

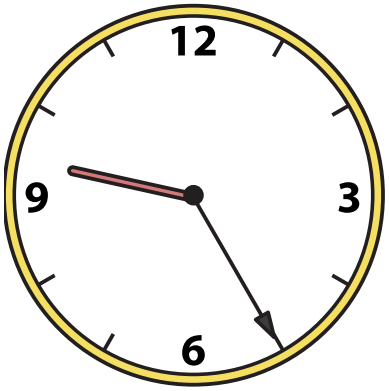

3) 7:40

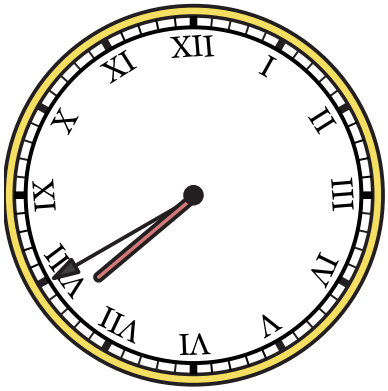

4) 1:15

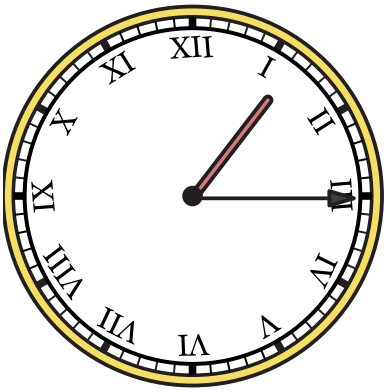

5)

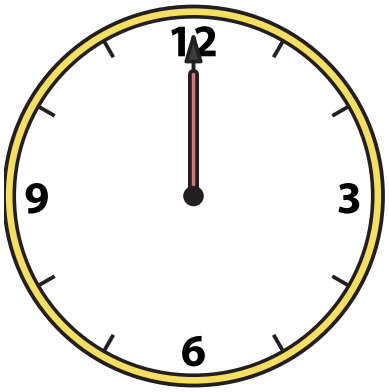

12:00

6) 6:45

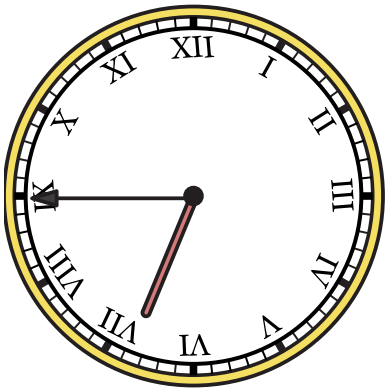

7) 2:55

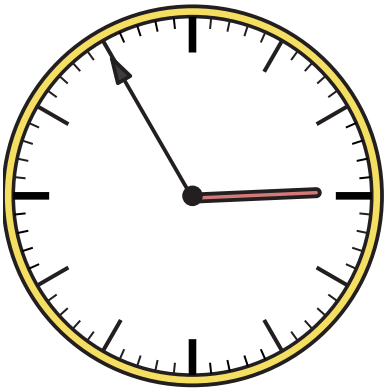

8) 8:40

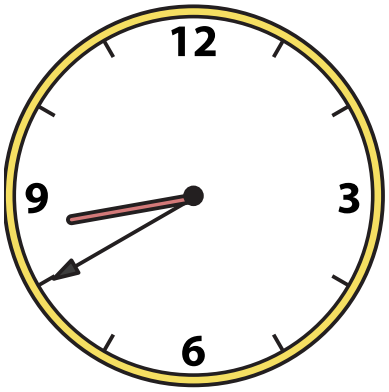

9) 9:35

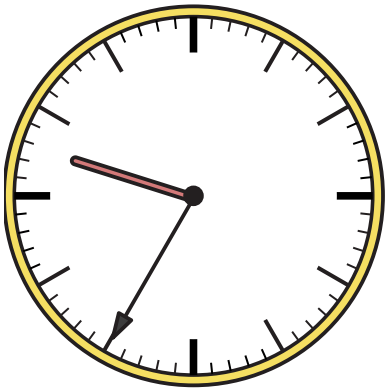