Llenando Rectas Numéricas

Nombre:

Llenar los espacios vaciós en la recta numérica. Cada recta numérica se incrementa de a 1.

1)

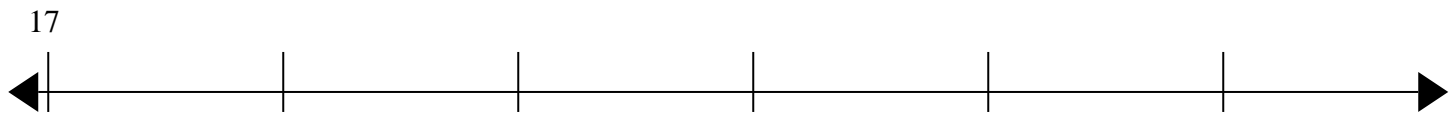

2)

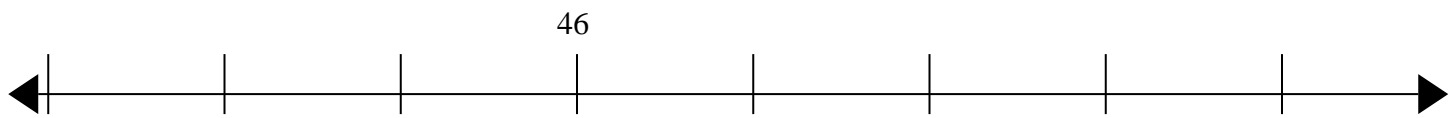

3)

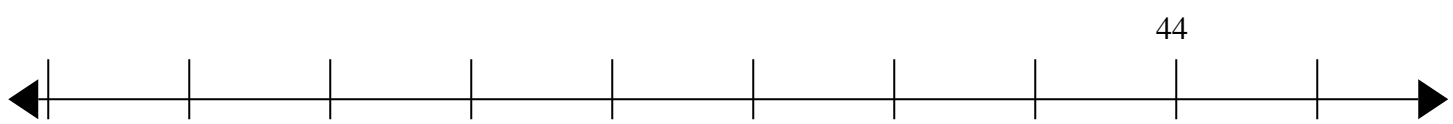

4)

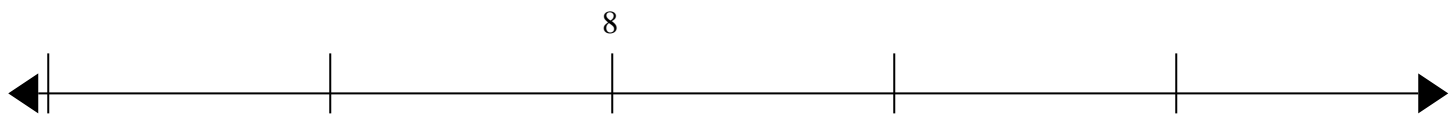

5)

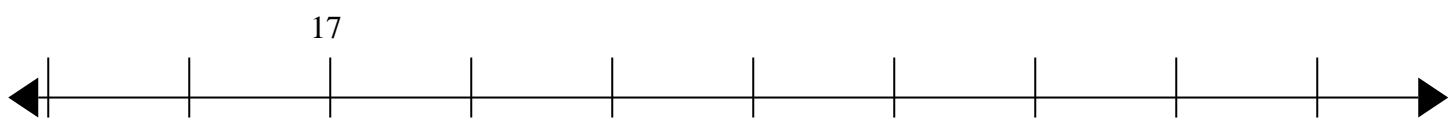

6)

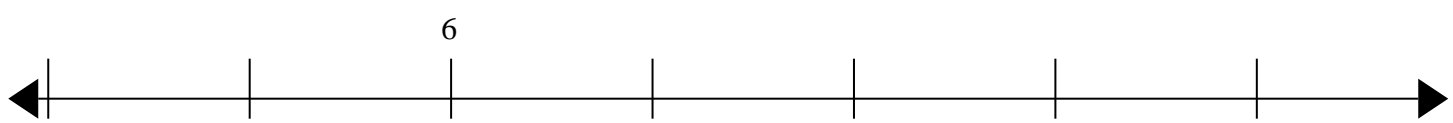

7)

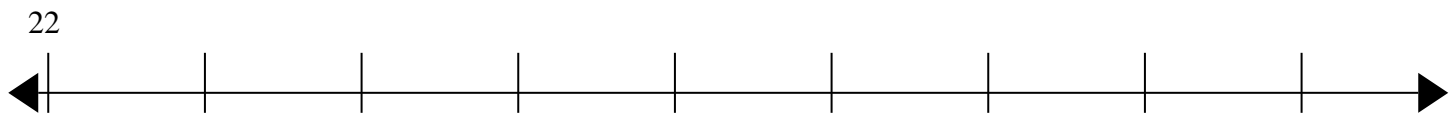

8)

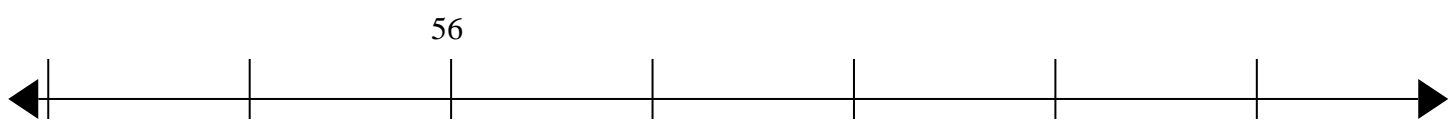

9)

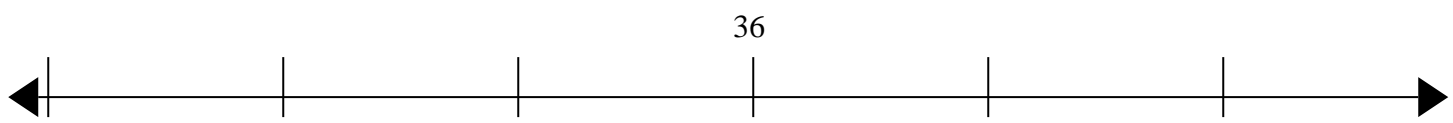

10)

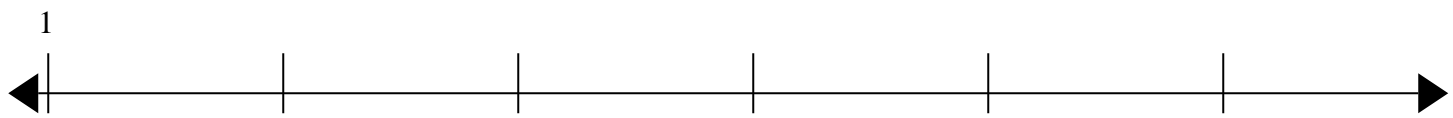

1-10	90	80	70	60	50	40	30	20	10	0

Llenando Rectas Numéricas

Nombre: **Clave De Respuestas**

Llenar los espacios vaciós en la recta numérica. Cada recta numérica se incrementa de a 1.

1) 17 18 19 20 21 22

2) 43 44 45 46 47 48 49 50

3) 36 37 38 39 40 41 42 43 44 45

4) 6 7 8 9 10

5) 15 16 17 18 19 20 21 22 23 24

6) 4 5 6 7 8 9 10

7) 22 23 24 25 26 27 28 29 30

8) 54 55 56 57 58 59 60

9) 33 34 35 36 37 38

10) 1 2 3 4 5 6

1-10	90	80	70	60	50	40	30	20	10	0