Llenando Rectas Numéricas Nombre:

Llenar los espacios vaciós en la recta numérica. Cada recta numérica se incrementa de a 1.

1)

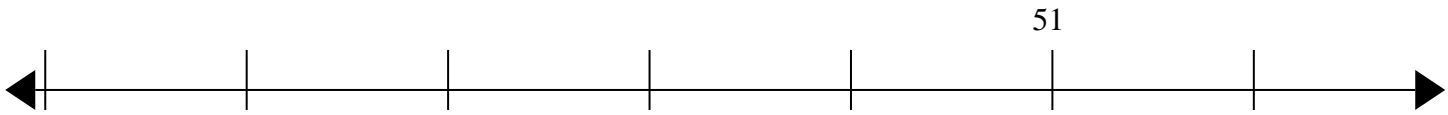

2)

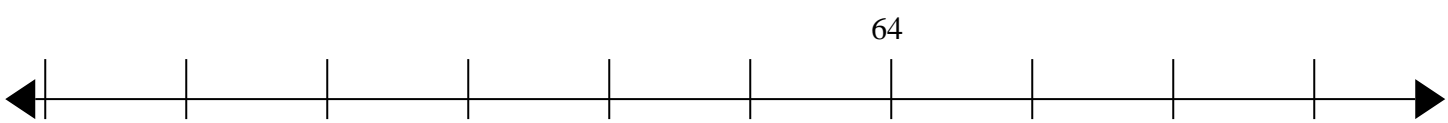

3)

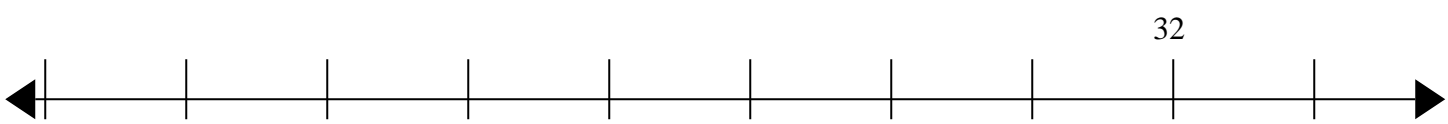

4)

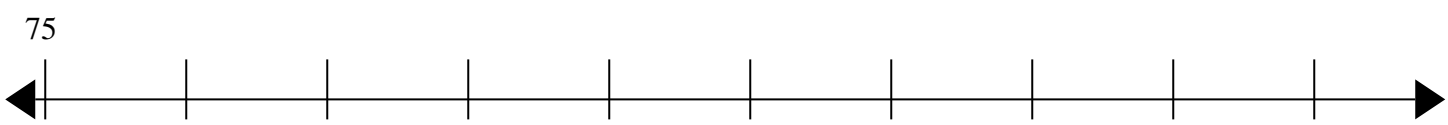

5)

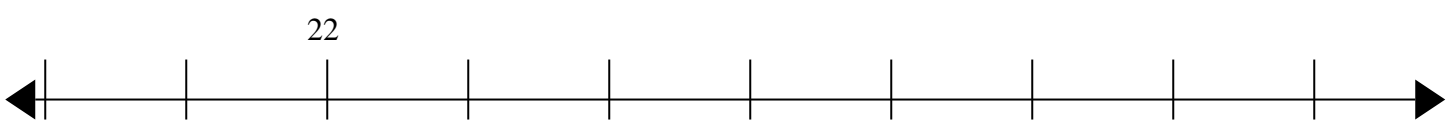

6)

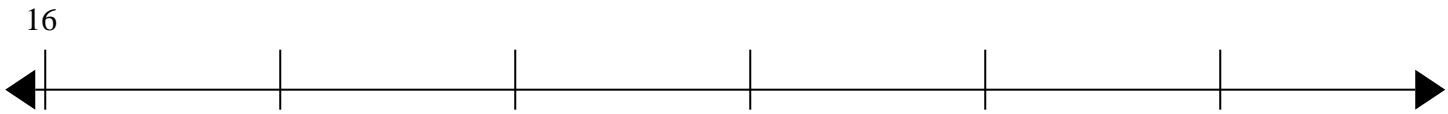

7)

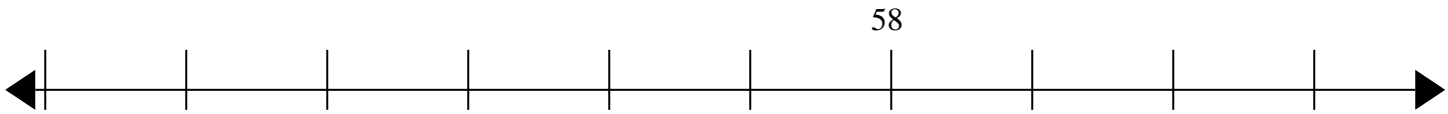

8)

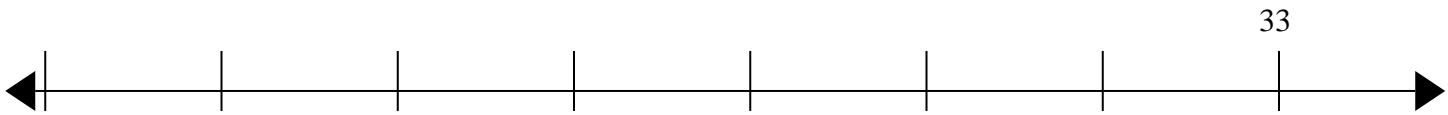

9)

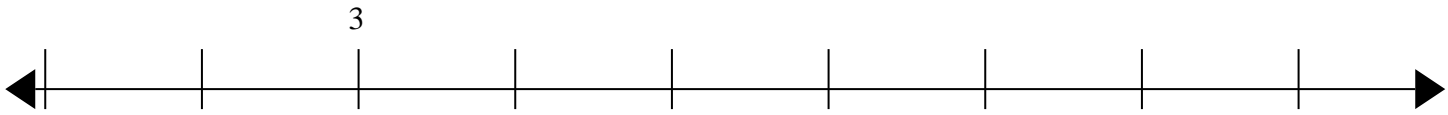

10)

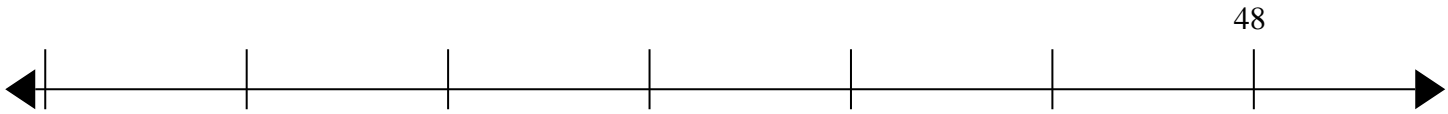

1-10	90	80	70	60	50	40	30	20	10	0

Llenar los espacios vaciós en la recta numérica. Cada recta numérica se incrementa de a 1.

1) 46 47 48 49 50 51 52

2) 58 59 60 61 62 63 64 65 66 67

3) 24 25 26 27 28 29 30 31 32 33

4) 75 76 77 78 79 80 81 82 83 84

5) 20 21 22 23 24 25 26 27 28 29

6) 16 17 18 19 20 21

7) 52 53 54 55 56 57 58 59 60 61

8) 26 27 28 29 30 31 32 33

9) 1 2 3 4 5 6 7 8 9

10) 42 43 44 45 46 47 48

1-10	90	80	70	60	50	40	30	20	10	0